Name: _____

# Measuring Using a Ruler

**Directions:** Measure each object using the given ruler.

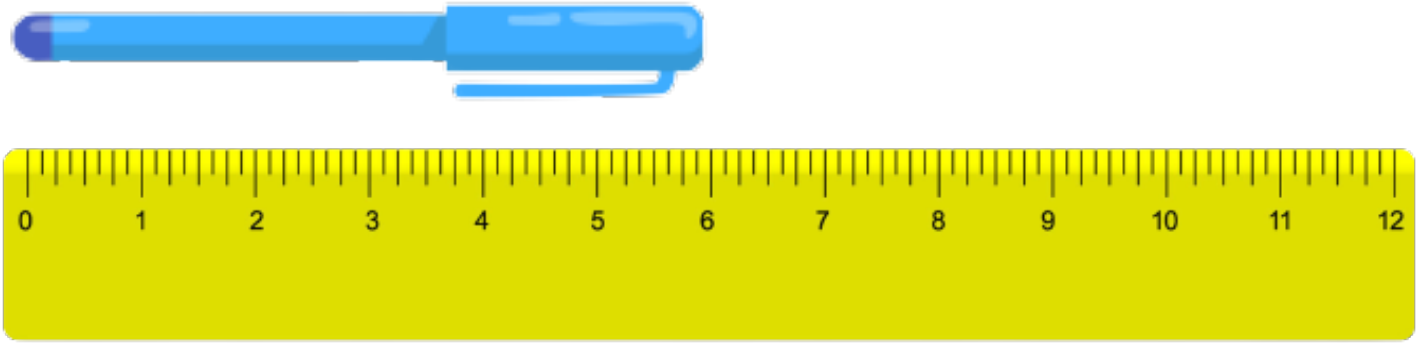


**The object is _____ inches long.**

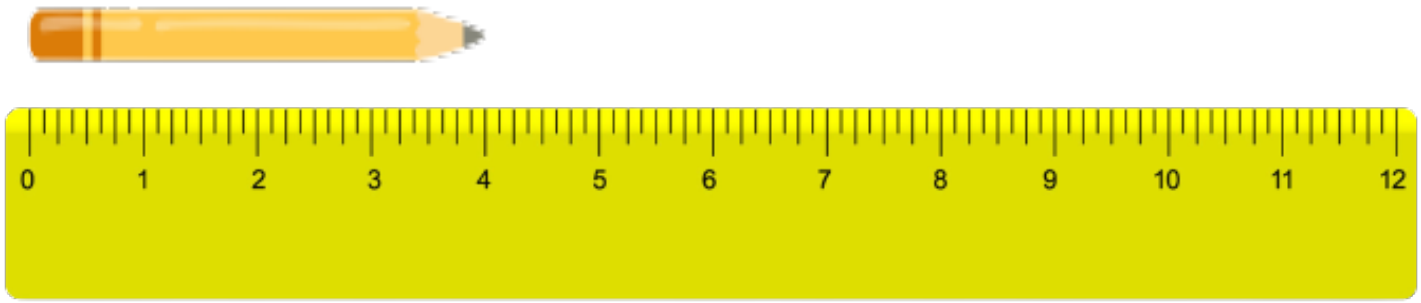


**The object is _____ inches long.**

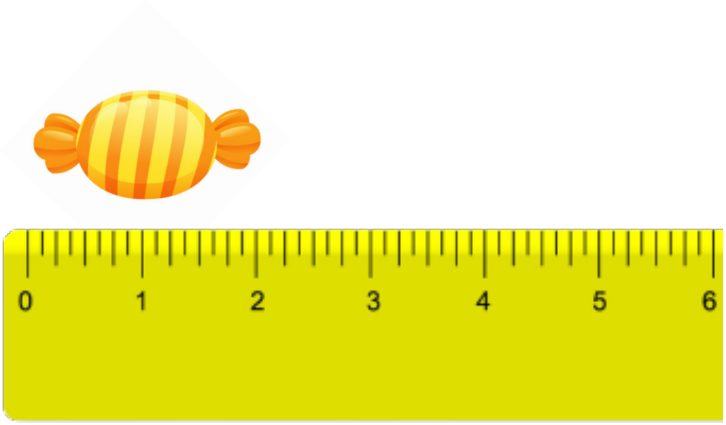


**The object is _____ inches long.**

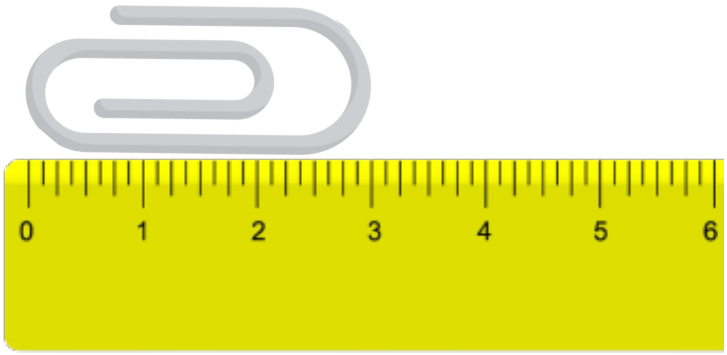


**The object is _____ inches long.**

Mashup Math LLC | All Rights Reserved | Get More K-12 Math Worksheets at www.mashupmath.com

## ANSWER KEY

**Marker: 6 inches**
**Pencil: 4 inches**
**Candy: 2 inches**
**Paper Clip: 3 inches**

Mashup Math LLC | All Rights Reserved | Get More K-12 Math Worksheets at www.mashupmath.com