Name: _____

Measuring Using a Ruler

Directions: Measure each object using the given ruler.

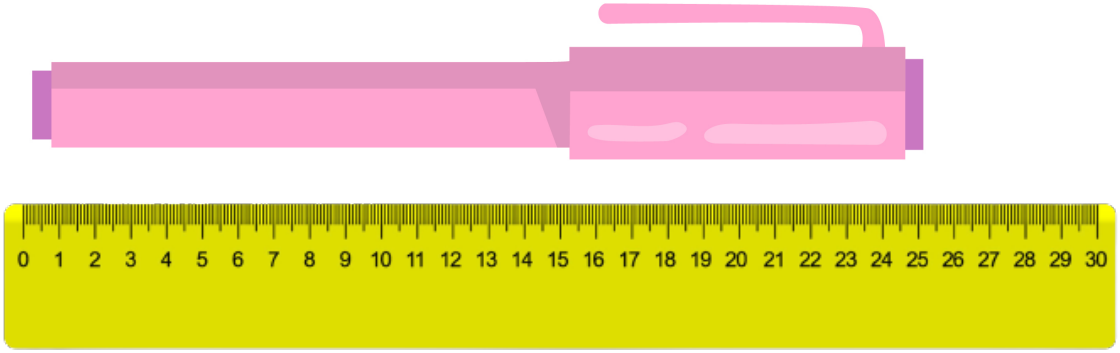

The object is _____ centimeters long.

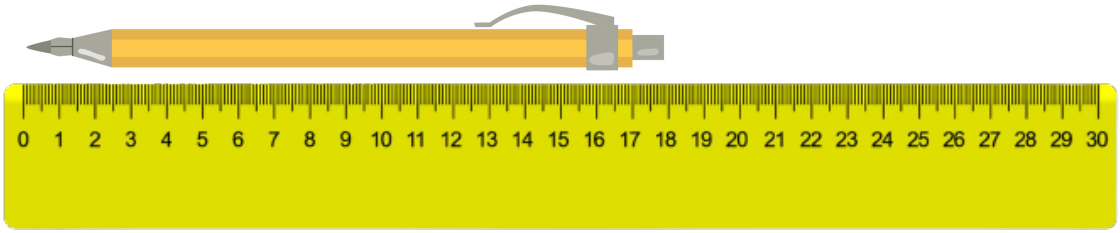

The object is _____ centimeters long.

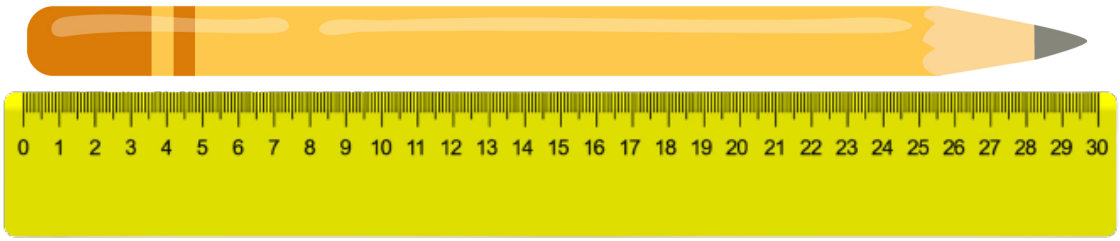

The object is _____ centimeters long.

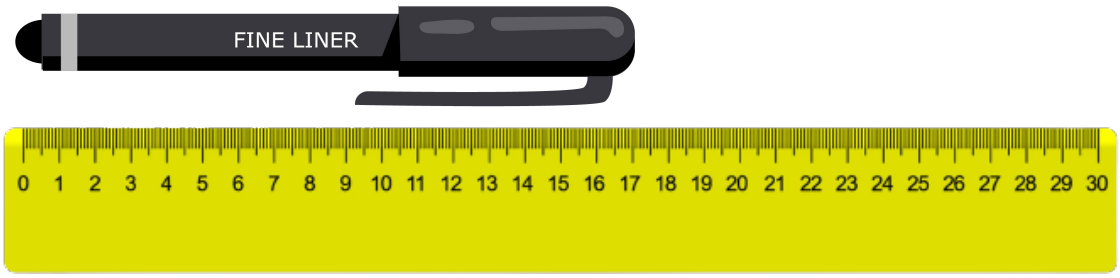

The object is _____ centimeters long.

Mashup Math LLC | All Rights Reserved | Get More K-12 Math Worksheets at www.mashupmath.com

ANSWER KEY

25 cm
18 cm
30 cm
17 cm

Mashup Math LLC | All Rights Reserved | Get More K-12 Math Worksheets at www.mashupmath.com