Name: _____

Measuring Using a Ruler (in centimeters)

Directions: Measure each object using the given ruler.

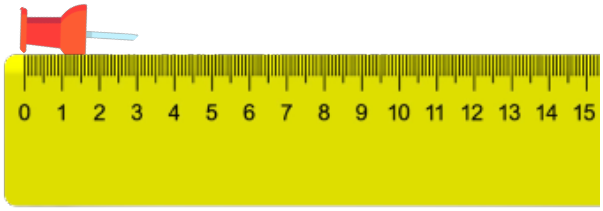

The object is _____ centimeters long.

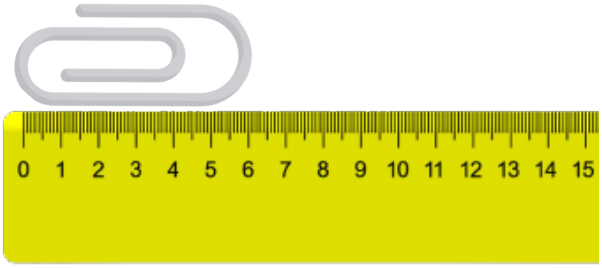

The object is _____ centimeters long.

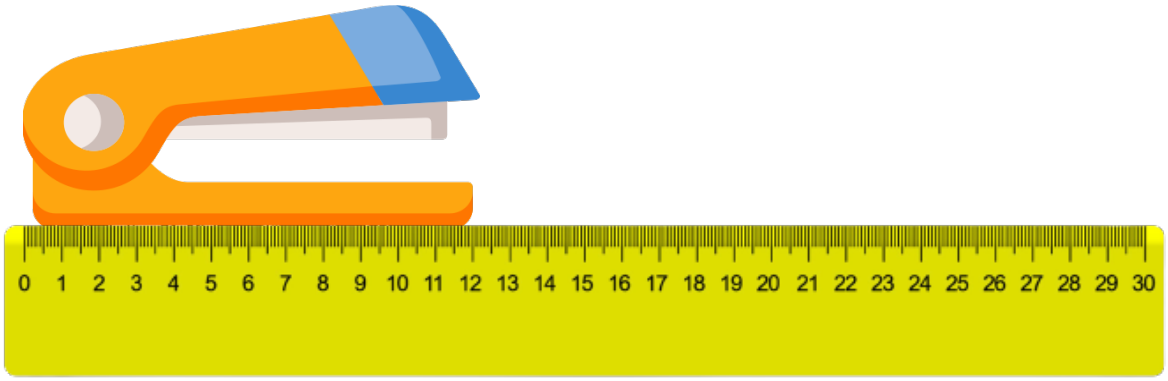

The object is _____ centimeters long.

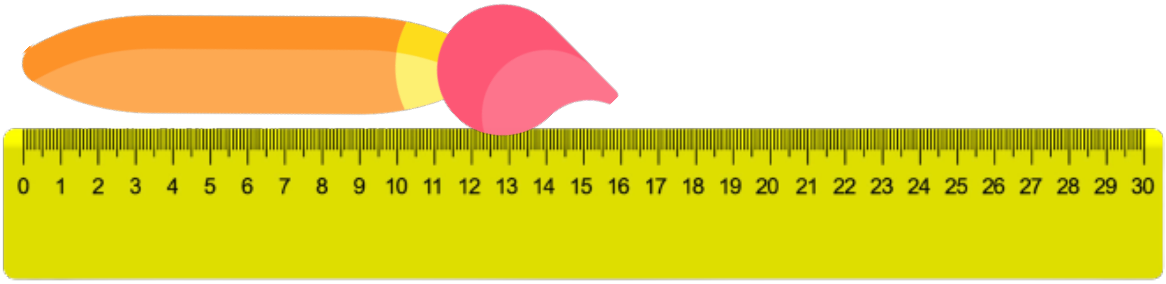

The object is _____ centimeters long.

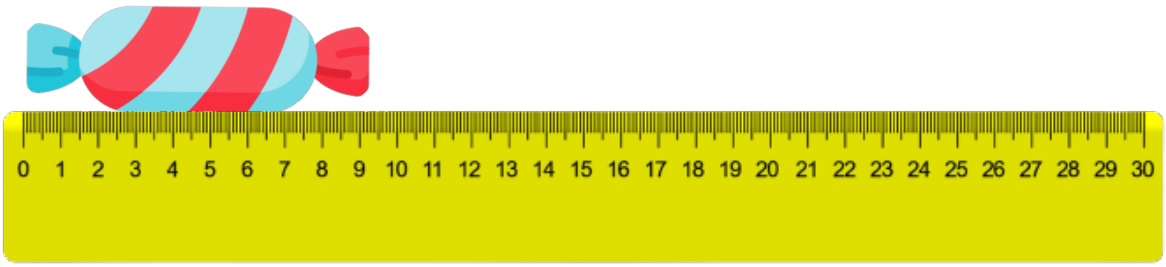

The object is _____ centimeters long.

Mashup Math LLC | All Rights Reserved | Get More K-12 Math Worksheets at www.mashupmath.com

ANSWER KEY

Pin Tack: 3 cm
Paper Clip: 6 cm
Stapler: 12 cm
Paint Brush: 16 cm
Candy: 9 cm

Mashup Math LLC | All Rights Reserved | Get More K-12 Math Worksheets at www.mashupmath.com