Name: _____

Counting Using Base Ten Blocks (A)

Directions: Complete the table below. The first example has been completed for you.

Blocks	Tens		Ones		Total
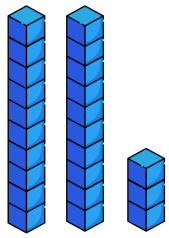	2 tens	+	3 ones	=	23
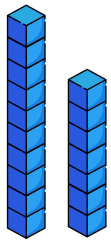	_____ tens	+	_____ ones	=	
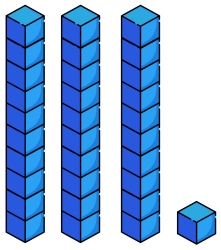	_____ tens	+	_____ ones	=	
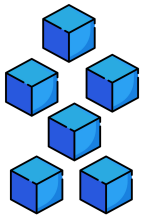	_____ tens	+	_____ ones	=	
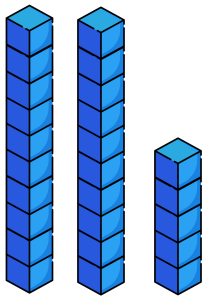	_____ tens	+	_____ ones	=	

Mashup Math LLC | All Rights Reserved | Get More K-12 Math Worksheets at www.mashupmath.com

ANSWER KEY

Blocks	Tens		Ones		Total
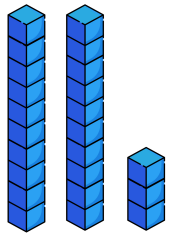	2 tens	+	3 ones	=	23
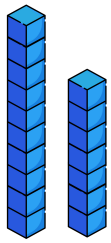	1 tens	+	7 ones	=	17
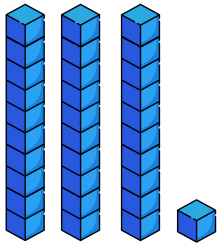	3 tens	+	1 ones	=	31
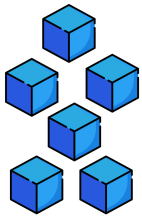	0 tens	+	5 ones	=	5
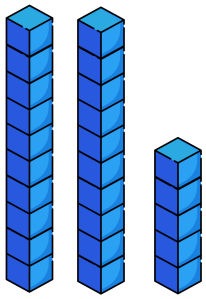	2 tens	+	5 ones	=	25

Mashup Math LLC | All Rights Reserved | Get More K-12 Math Worksheets at www.mashupmath.com