Name: _____

Classifying Acute, Obtuse, and Right Angles (B)

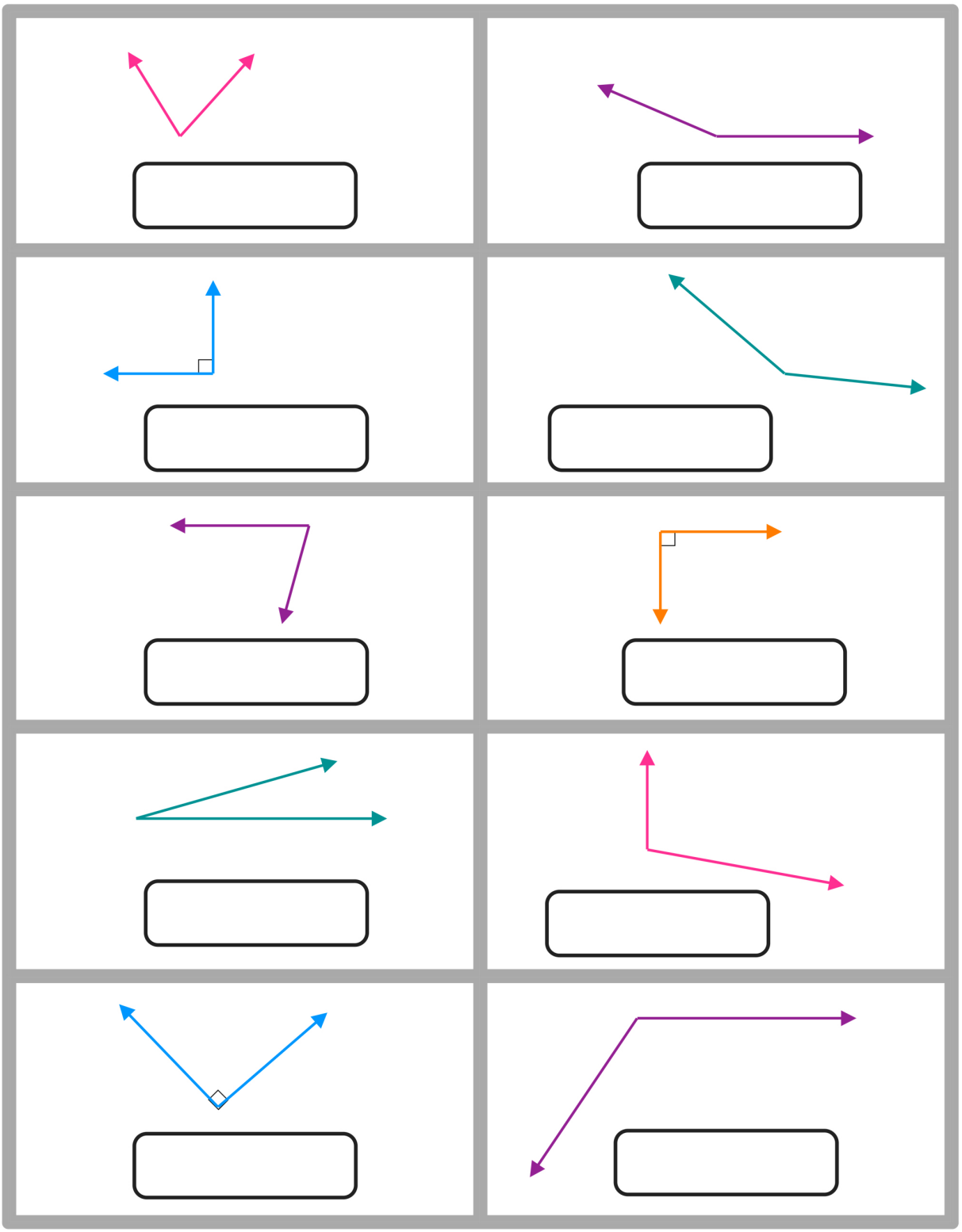

Directions: Identify each of the following angles as acute, obtuse, or right.

Mashup Math LLC | All Rights Reserved | Get More K-12 Math Worksheets at www.mashupmath.com

ANSWER KEY

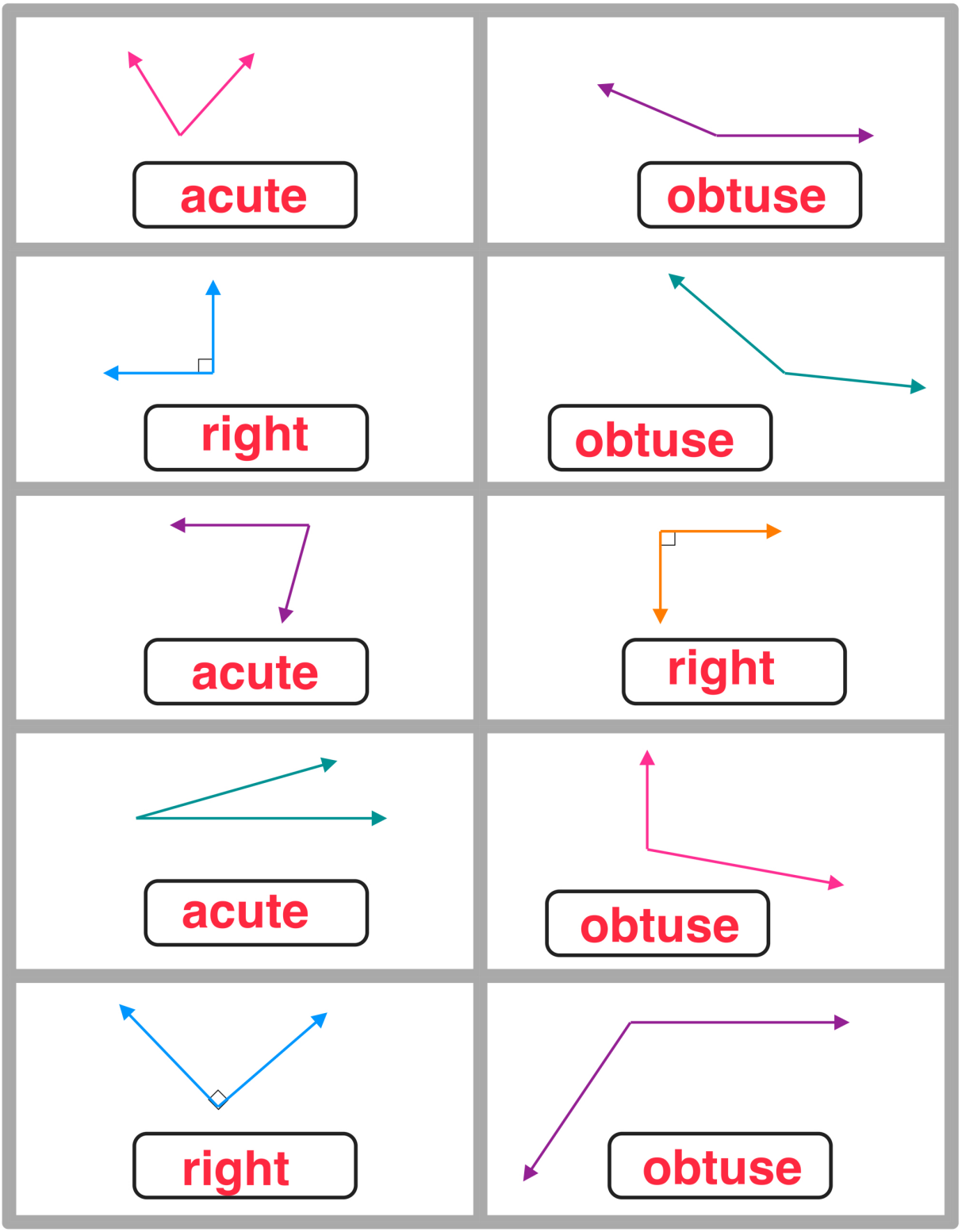

Mashup Math LLC | All Rights Reserved | Get More K-12 Math Worksheets at www.mashupmath.com