Name: _____

Write the Total Value (Canada)

Directions: Count the coins and match them with their total value.

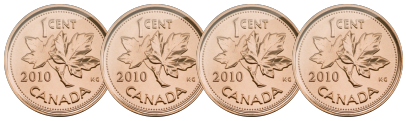	=	_____¢
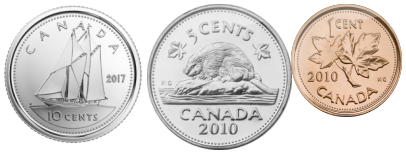	=	_____¢
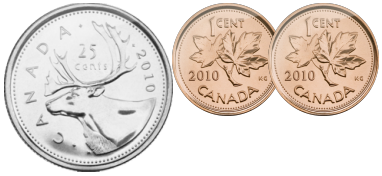	=	_____¢
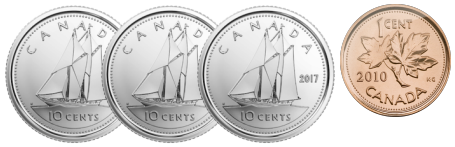	=	_____¢
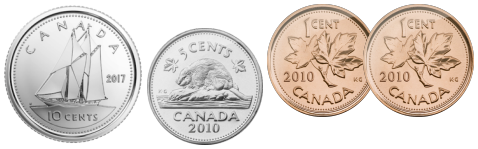	=	_____¢
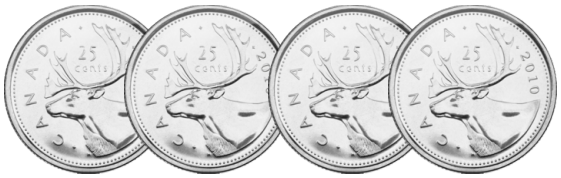	=	$_____
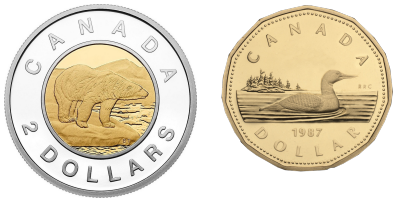	=	$_____

Mashup Math LLC | All Rights Reserved | Get More K-12 Math Worksheets at www.mashupmath.com

ANSWER KEY

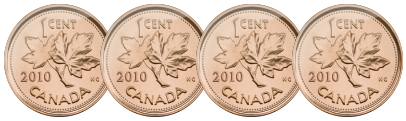	=	4¢
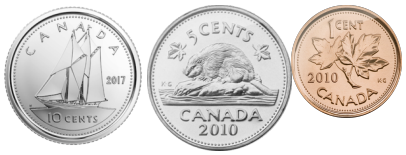	=	16¢
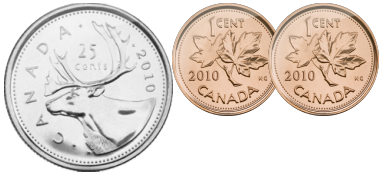	=	27¢
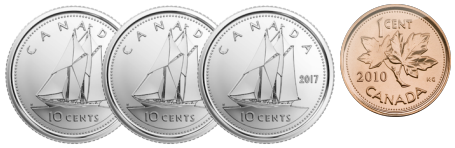	=	31¢
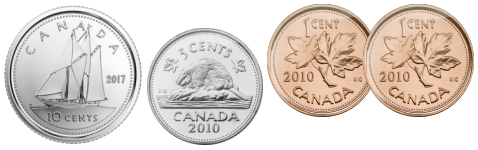	=	17¢
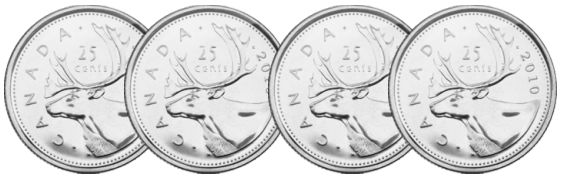	=	$1
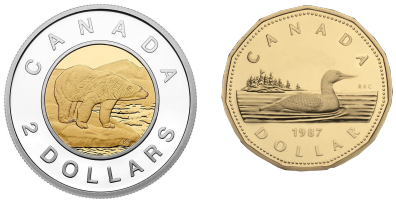	=	$3

Mashup Math LLC | All Rights Reserved | Get More K-12 Math Worksheets at www.mashupmath.com

Mashup Math LLC | All Rights Reserved | Get More K-12 Math Worksheets at www.mashupmath.com