Name: _____

Which number is larger?

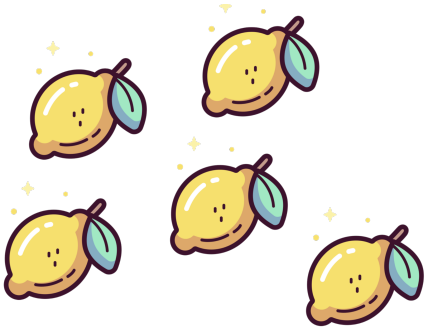

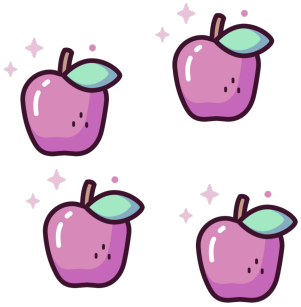

Which group has more? (circle one): 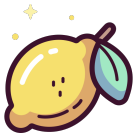 or 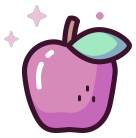

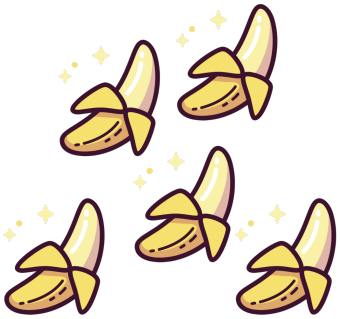

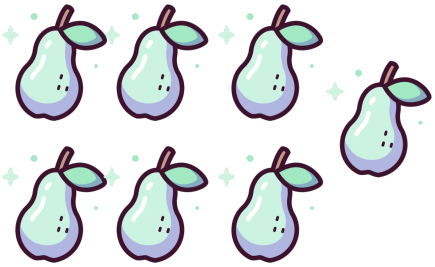

Which group has more? (circle one): 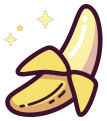 or 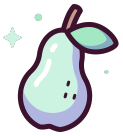

Mashup Math LLC | All Rights Reserved | Visit www.mashupmath.com for more fun math resources.