Name: _____

Happy Valentine's Day!

Directions: Use your math skills to find the value of each symbol in the multiplication table below:

	2		6
	2		6
4			24
6		18	

Mashup Math LLC | All Rights Reserved | Get more fun K-8 holiday-themed math activities at www.mashupmath.com

Answer Key:

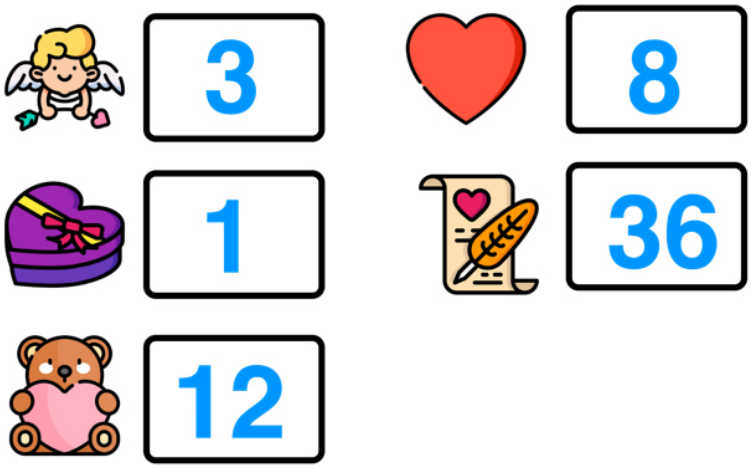

Multiplication tables work like a Bingo Board where each box represents the product of its corresponding column and row.

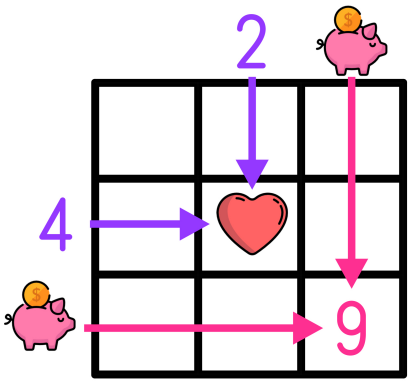

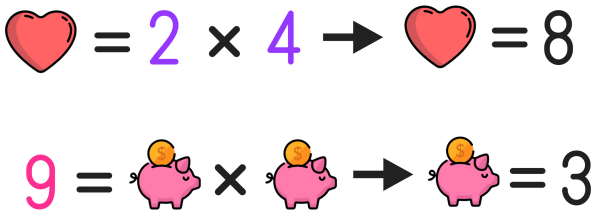

Mashup Math LLC | All Rights Reserved | Get more fun K-8 holiday-themed math activities at www.mashupmath.com