Name: _____

Telling Time in Whole Hours (B)

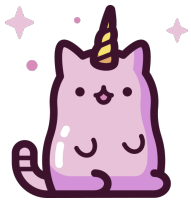

Directions: In the box below each clock, write the time.

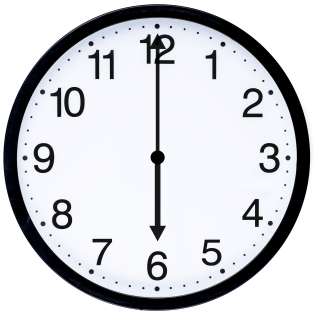

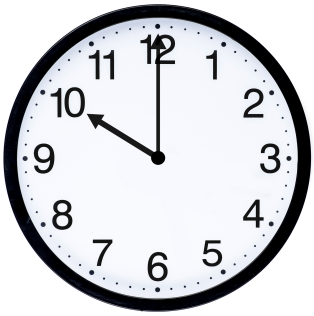

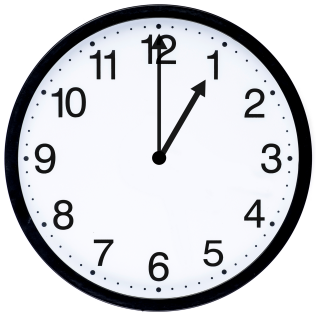

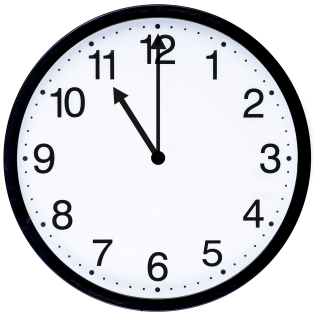

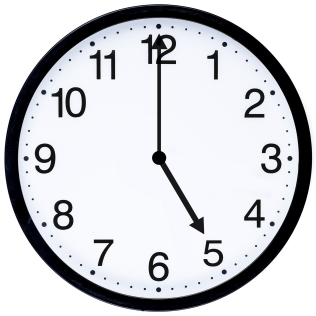

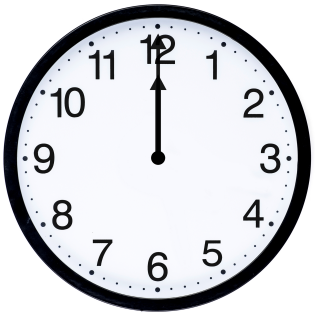

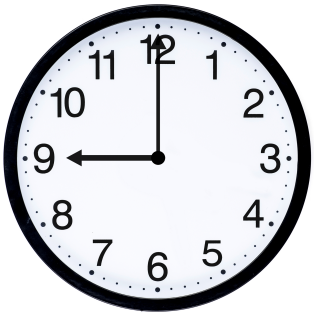

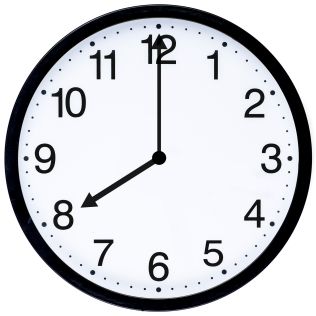

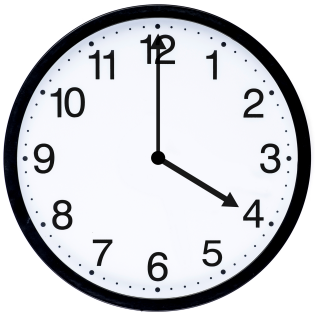

Mashup Math LLC | All Rights Reserved | Get More K-12 Math Worksheets at www.mashupmath.com

ANSWER KEY

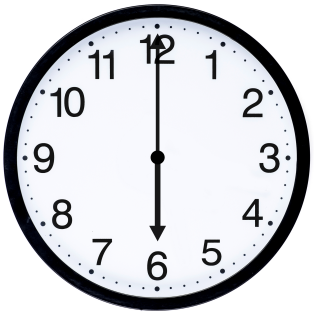

6:00

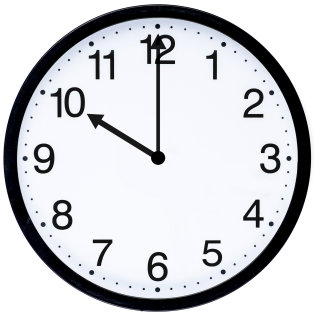

10:00

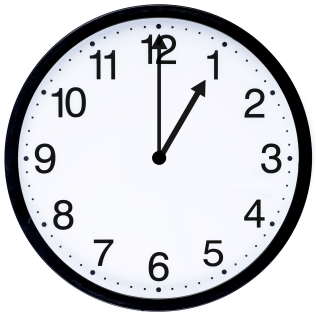

1:00

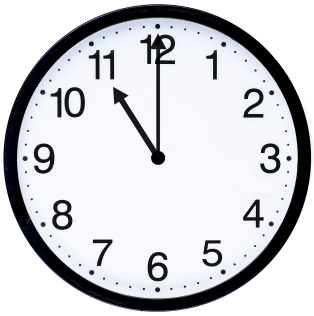

11:00

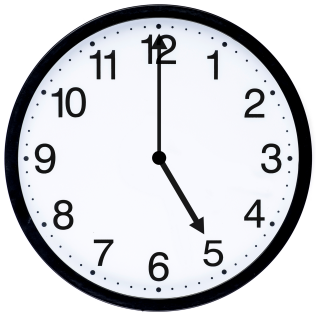

5:00

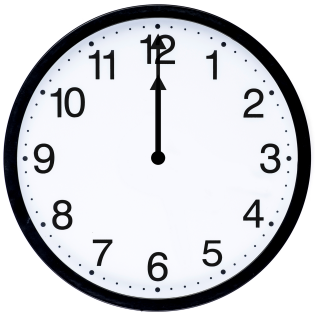

12:00

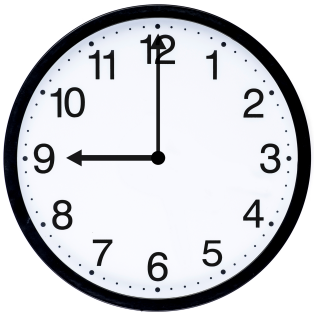

9:00

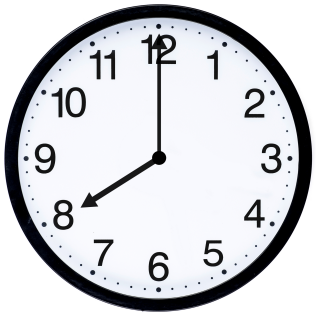

8:00

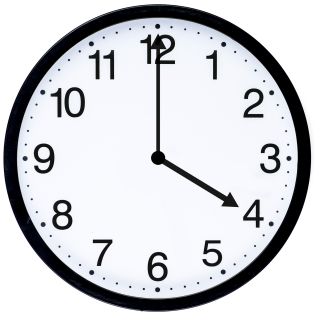

4:00

Mashup Math LLC | All Rights Reserved | Get More K-12 Math Worksheets at www.mashupmath.com