Name: _____

Telling Time in Quarter Hours (B)

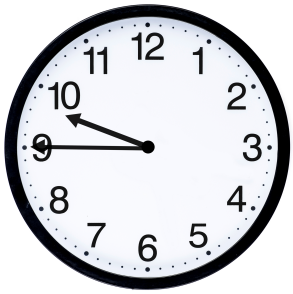

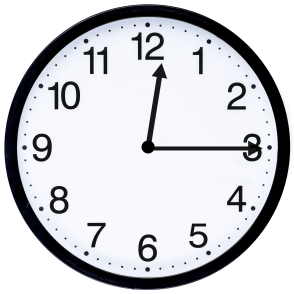

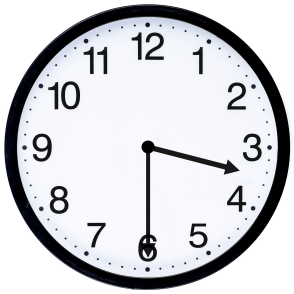

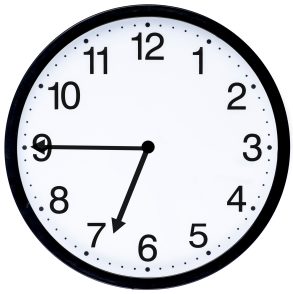

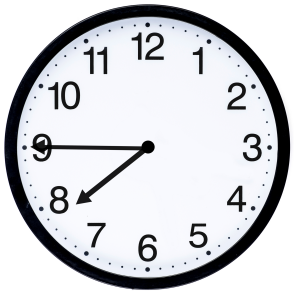

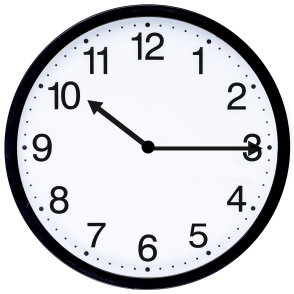

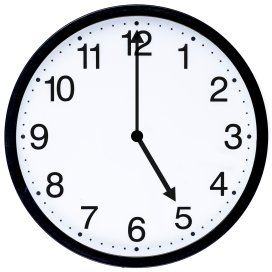

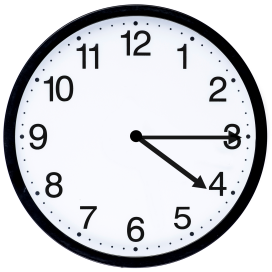

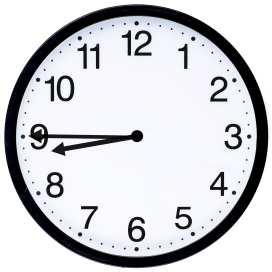

Directions: In the box below each clock, write the time.

Mashup Math LLC | All Rights Reserved | Get More K-12 Math Worksheets at www.mashupmath.com

ANSWER KEY

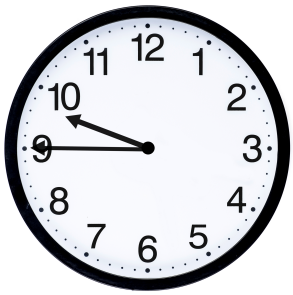

9:45

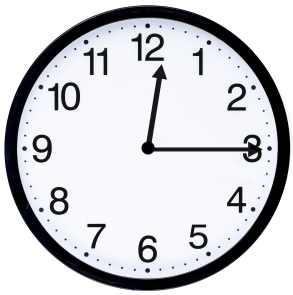

12:15

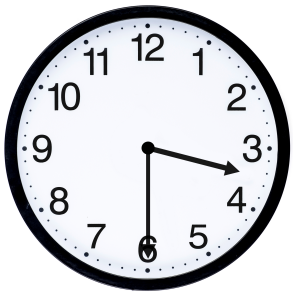

3:30

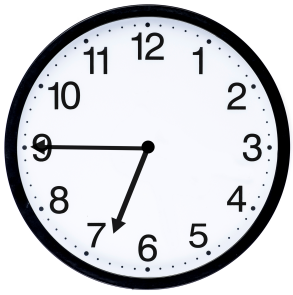

6:45

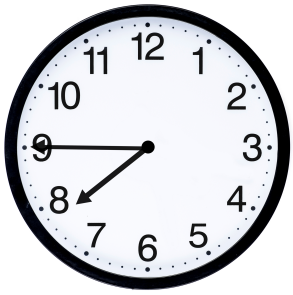

7:45

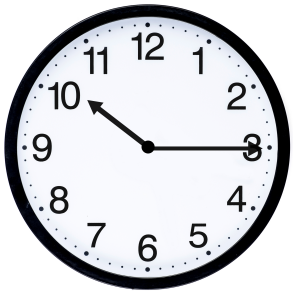

10:15

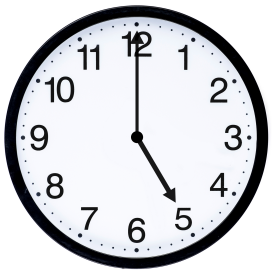

5:00

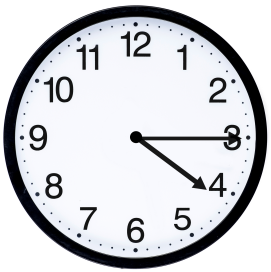

4:15

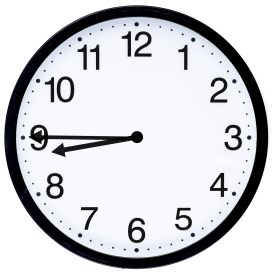

8:45

Mashup Math LLC | All Rights Reserved | Get More K-12 Math Worksheets at www.mashupmath.com