Name: _____

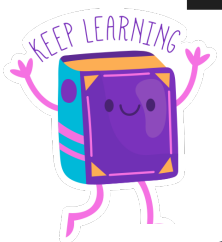

Telling Time in Quarter Hours (A)

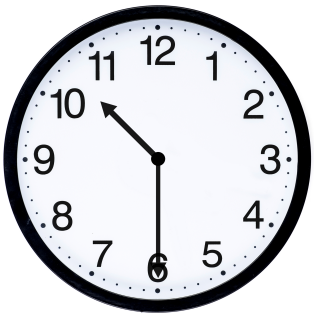

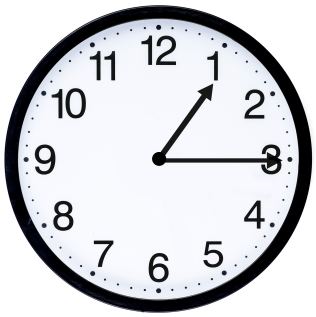

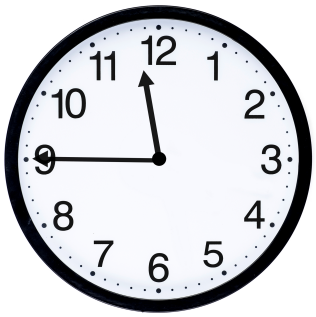

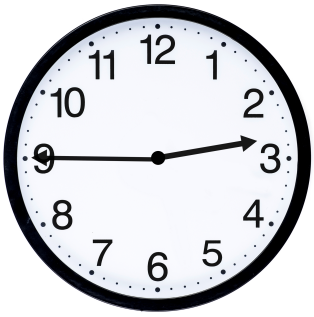

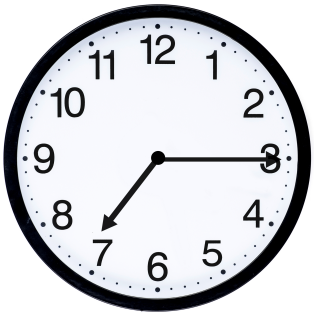

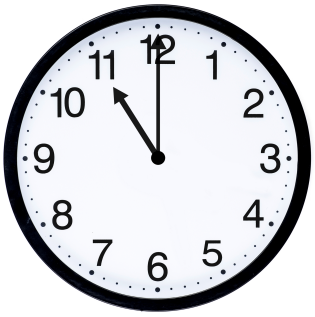

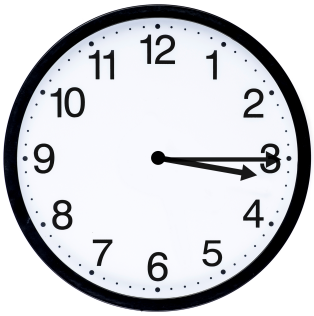

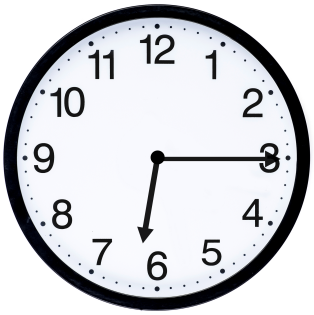

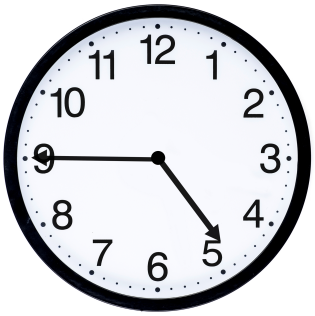

Directions: In the box below each clock, write the time.

Mashup Math LLC | All Rights Reserved | Get More K-12 Math Worksheets at www.mashupmath.com

ANSWER KEY

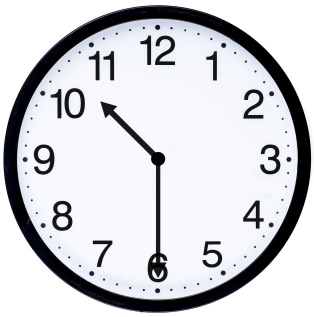

10:30

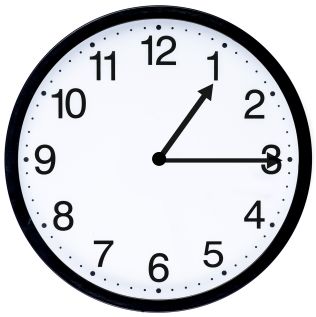

1:15

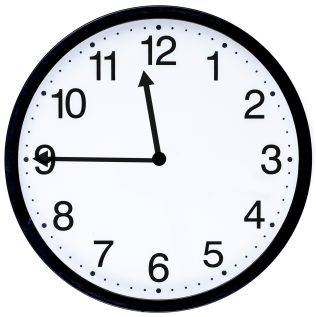

11:45

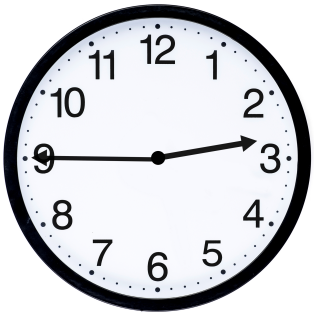

2:45

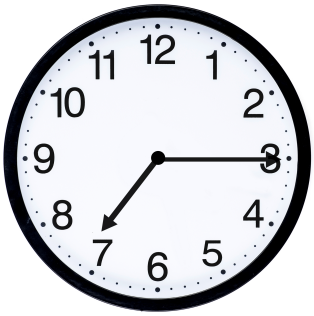

7:15

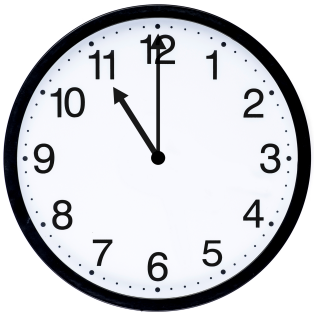

11:00

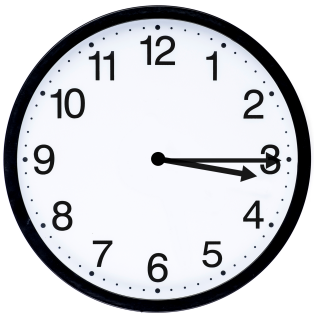

3:15

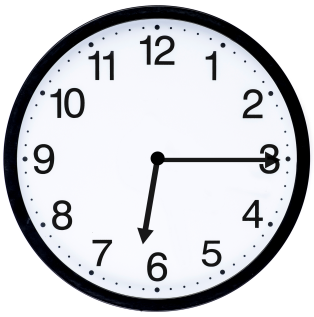

6:15

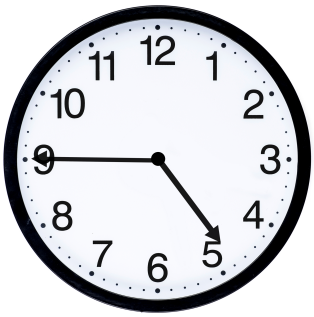

4:45

Mashup Math LLC | All Rights Reserved | Get More K-12 Math Worksheets at www.mashupmath.com