Name: _____

Telling Time in Half Hours (B)

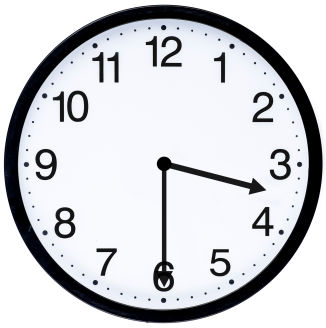

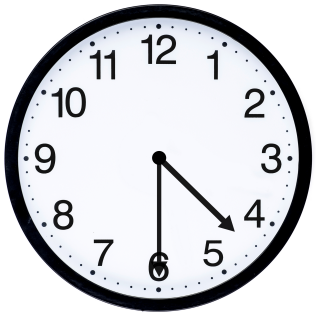

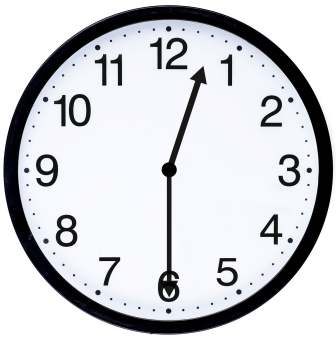

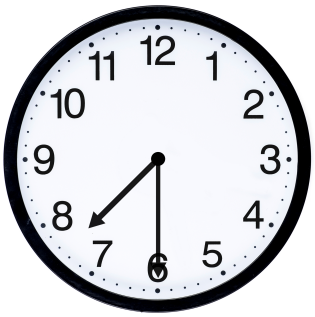

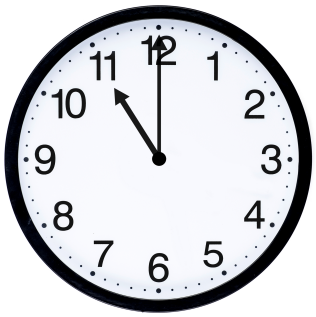

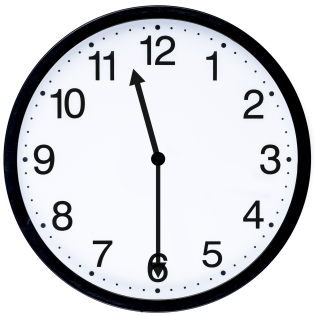

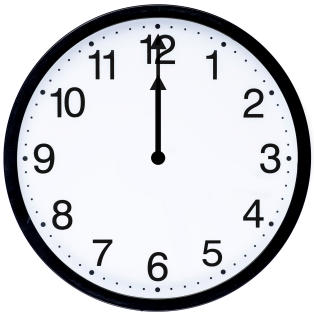

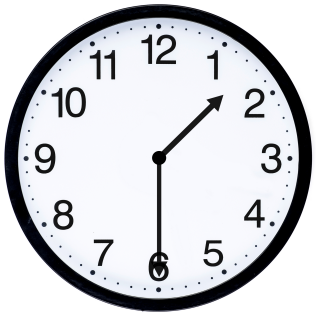

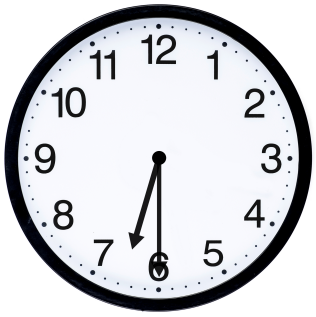

Directions: In the box below each clock, write the time.

Mashup Math LLC | All Rights Reserved | Get More K-12 Math Worksheets at www.mashupmath.com

ANSWER KEY

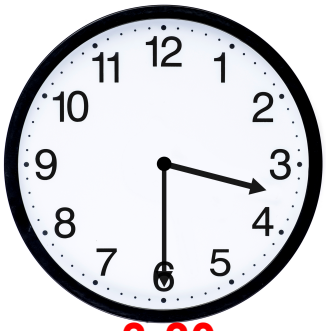

3:30

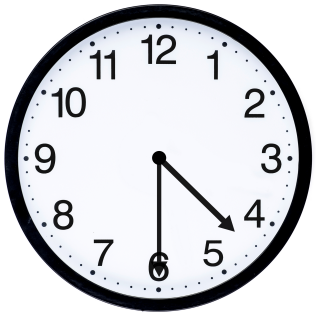

4:30

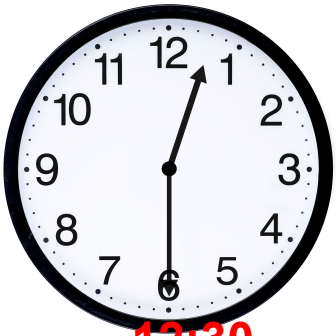

12:30

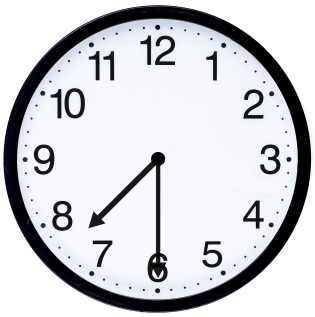

7:30

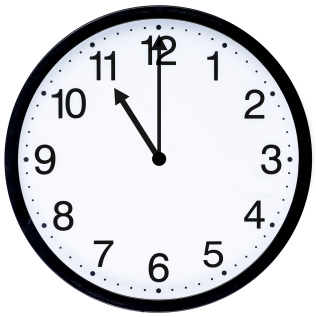

11:00

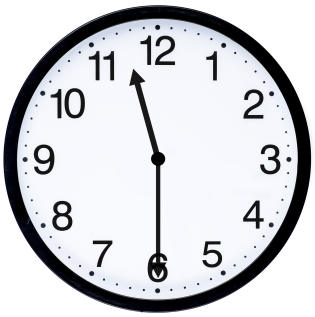

11:30

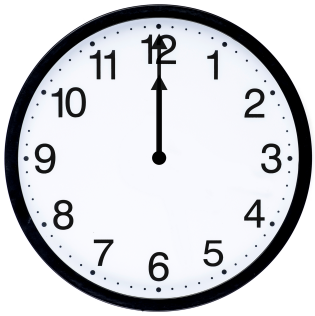

12:00

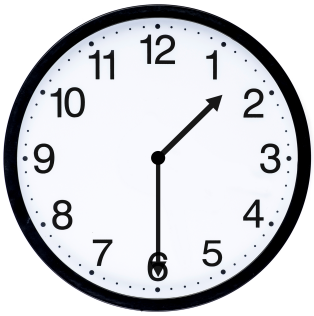

1:30

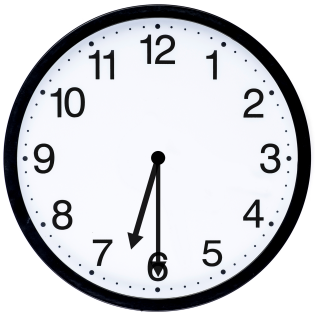

6:30

Mashup Math LLC | All Rights Reserved | Get More K-12 Math Worksheets at www.mashupmath.com