Name: _____

Telling Time in Half Hours (A)

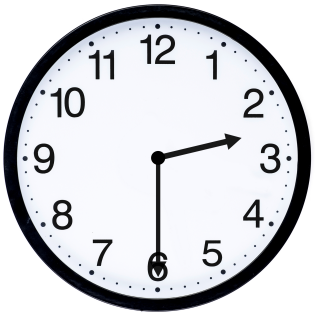

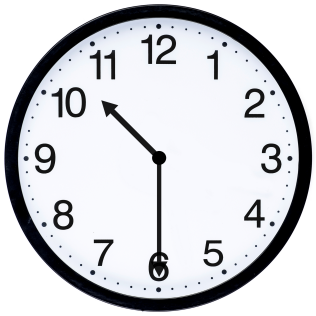

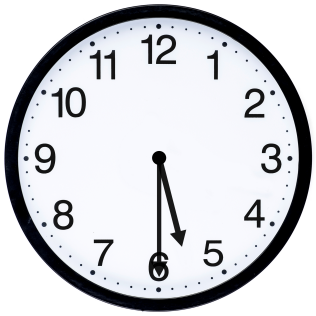

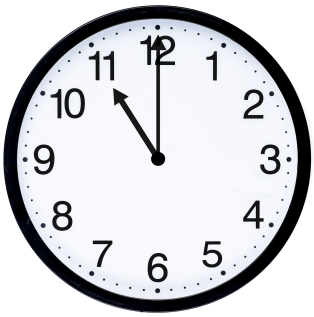

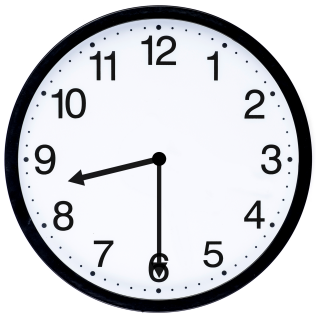

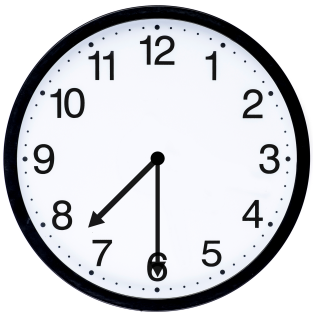

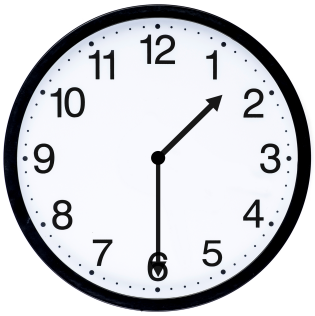

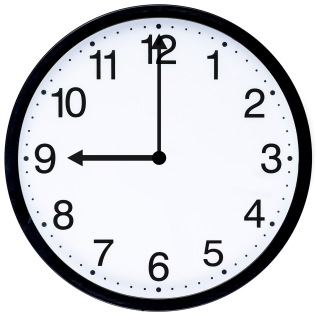

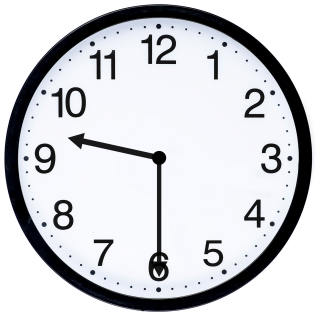

Directions: In the box below each clock, write the time.

Mashup Math LLC | All Rights Reserved | Get More K-12 Math Worksheets at www.mashupmath.com

ANSWER KEY

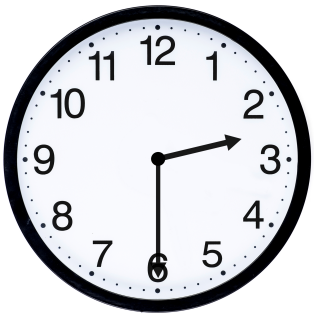

2:30

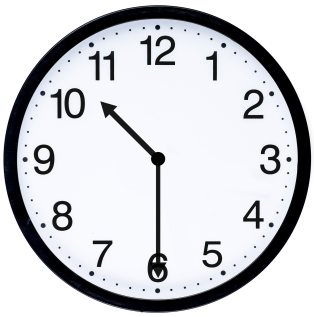

10:30

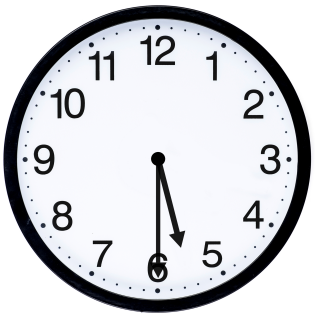

5:30

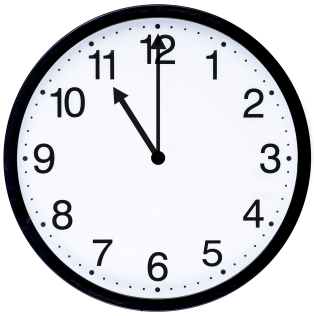

11:00

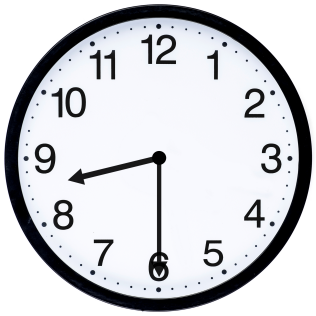

8:30

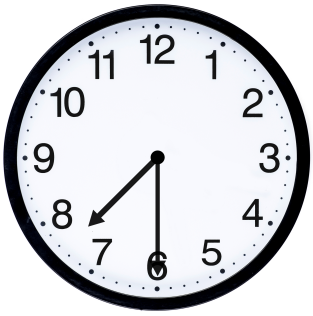

7:30

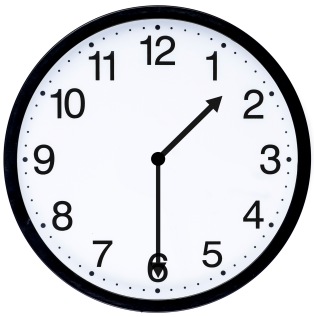

1:30

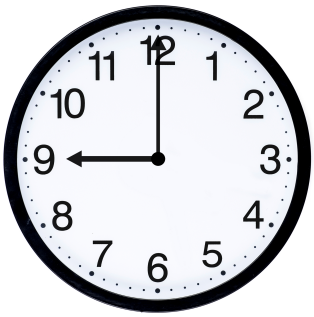

9:00

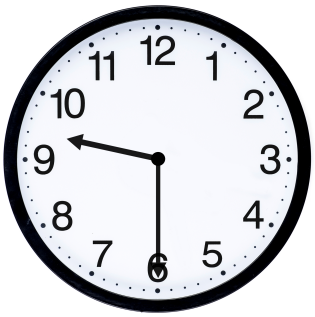

9:30

Mashup Math LLC | All Rights Reserved | Get More K-12 Math Worksheets at www.mashupmath.com