Name: _____

# Subtract Two

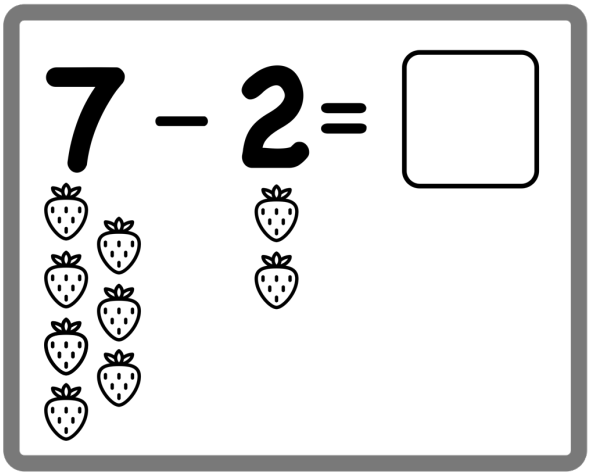

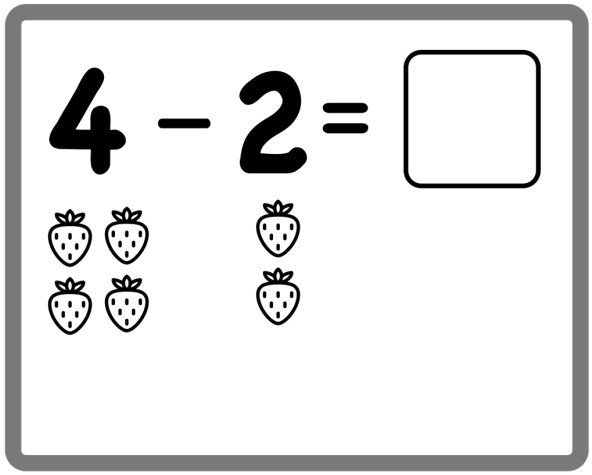

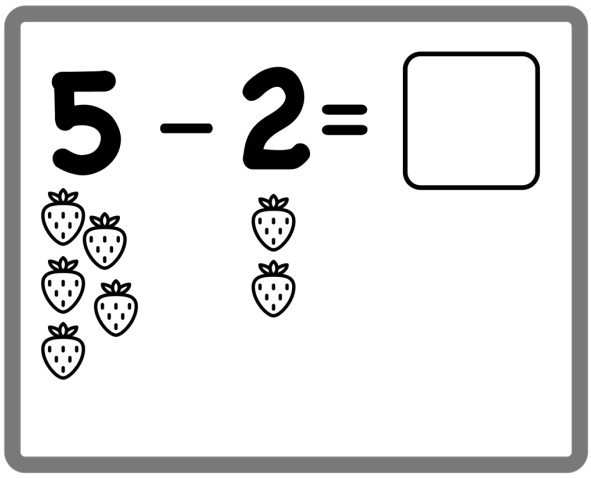

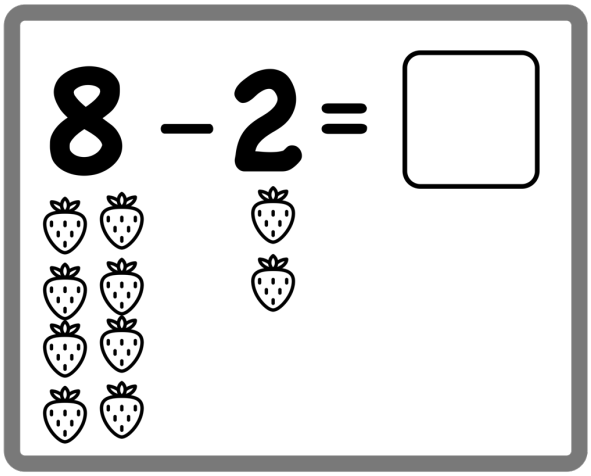

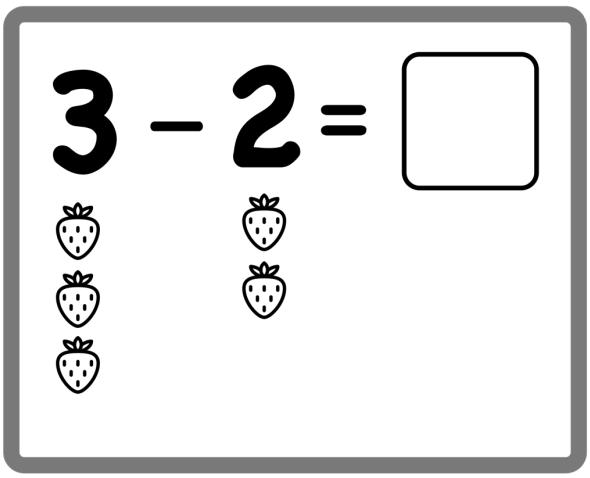

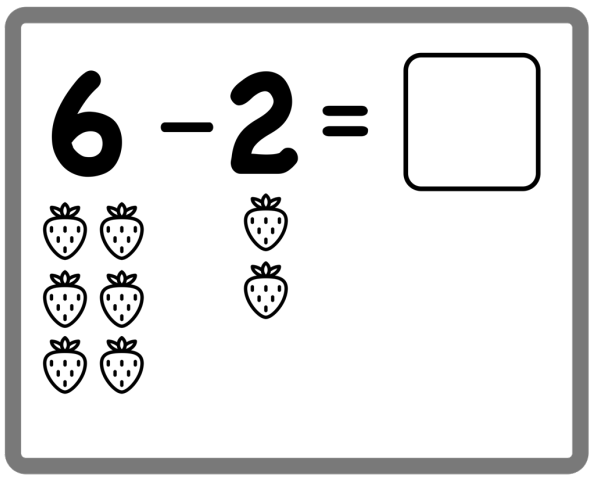

**Directions:** Find each difference.

Mashup Math LLC | All Rights Reserved | Visit www.mashupmath.com for more fun math resources.