Name: _____

Subtract One

Directions: Find each difference.

5 – 1 = ☐

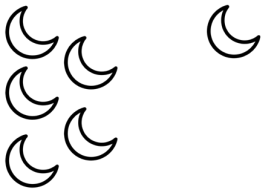

3 – 1 = ☐

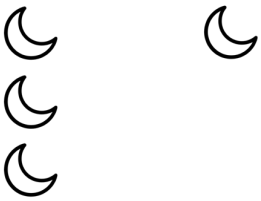

7 – 1 = ☐

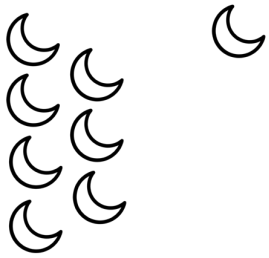

4 – 1 = ☐

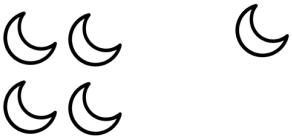

2 – 1 = ☐

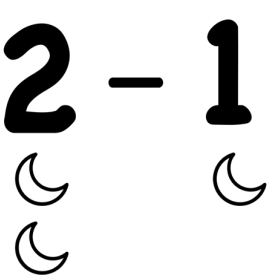

8 – 1 = ☐

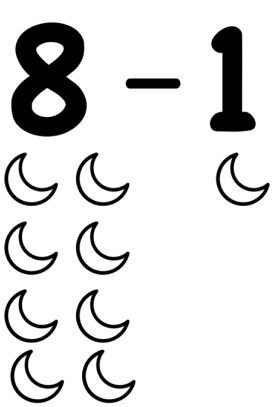

Mashup Math LLC | All Rights Reserved | Visit www.mashupmath.com for more fun math resources.