Name: _____

Subtraction Practice

Directions: Write the missing number and then color in the total number of circles.

9 − 6 = ☐

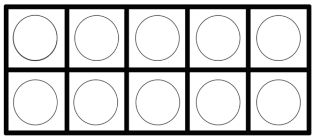

7 − 1 = ☐

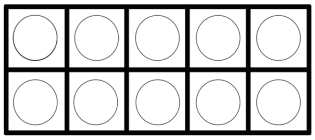

8 − 4 = ☐

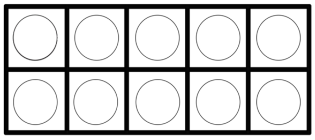

6 − 5 = ☐

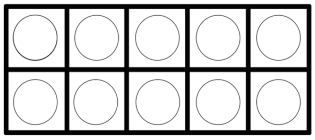

Mashup Math LLC | All Rights Reserved | Visit www.mashupmath.com for more fun math resources.