Name: _____

# Subtraction Practice

**Directions:** Write the missing number and then color in the total number of circles.

4 − 1 = ☐

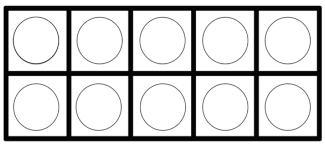

5 − 2 = ☐

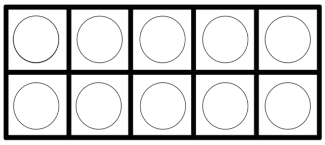

8 − 3 = ☐

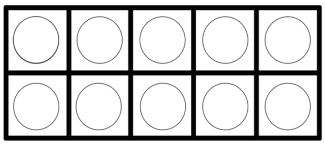

7 − 5 = ☐

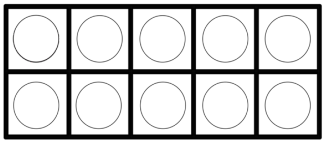

Mashup Math LLC | All Rights Reserved | Visit www.mashupmath.com for more fun math resources.