Name: _____

Addition Practice

Directions: Find each sum and color in the total number of circles.

6 + 1 = ☐

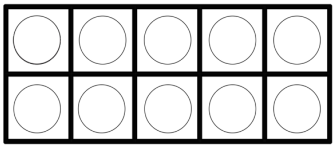

2 + 2 = ☐

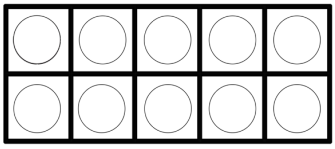

7 + 3 = ☐

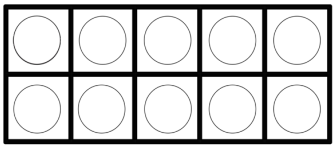

4 + 5 = ☐

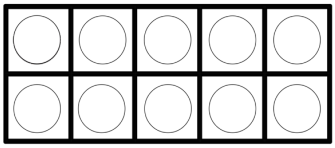

Mashup Math LLC | All Rights Reserved | Visit www.mashupmath.com for more fun math resources.

Mashup Math LLC | All Rights Reserved | Visit www.mashupmath.com for more fun math resources.