Name: _____

Telling Time

Reading the Clock

Directions: Write the time shown on each clock.

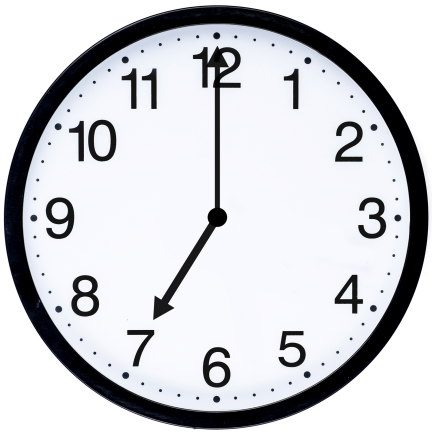

The time is _____ o'clock.

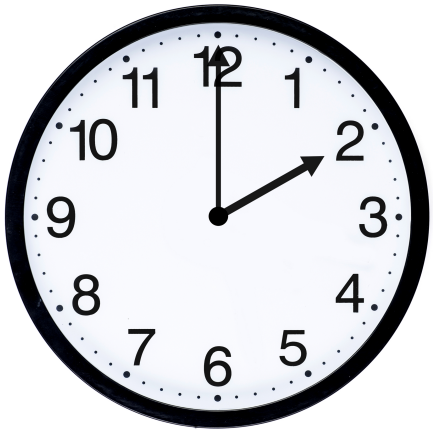

The time is _____ o'clock.

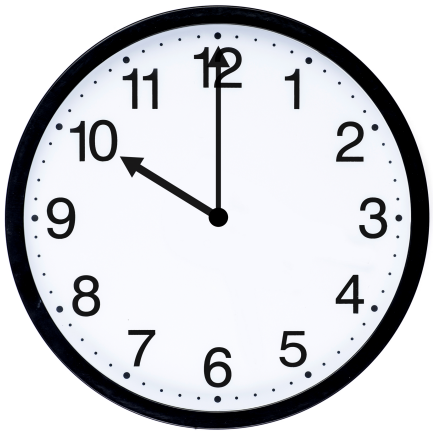

The time is _____ o'clock.

Mashup Math LLC | All Rights Reserved | Visit www.mashupmath.com for more fun math resources.