Name: _____

Reading a Thermometer (Fahrenheit)

Directions: Identify the temperature shown on each thermometer in degrees Fahrenheit.

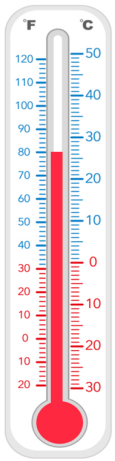

_____ °F

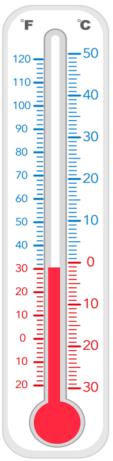

_____ °F

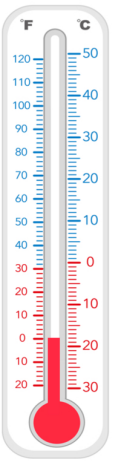

_____ °F

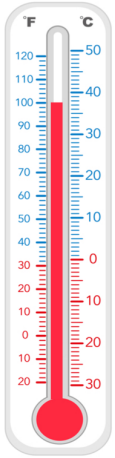

_____ °F

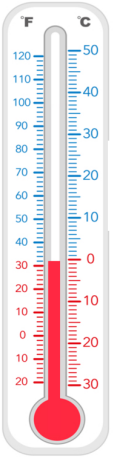

_____ °F

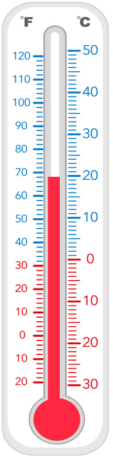

_____ °F

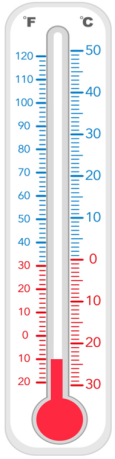

_____ °F

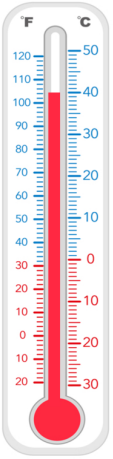

_____ °F

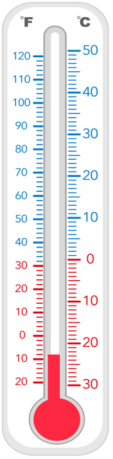

_____ °F

Mashup Math LLC | All Rights Reserved | Get More K-12 Math Worksheets at www.mashupmath.com

ANSWER KEY

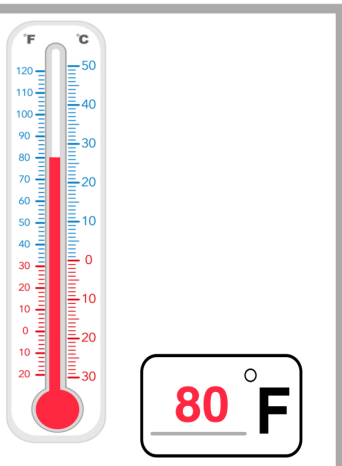

80 °F

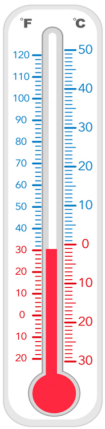

30 °F

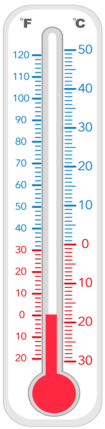

0 °F

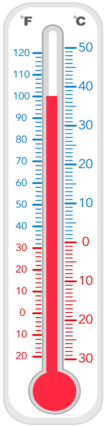

100 °F

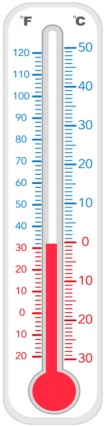

32 °F

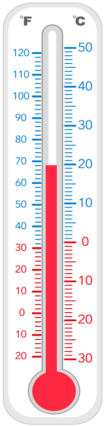

68 °F

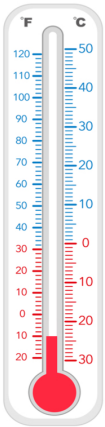

-10 °F

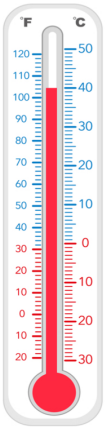

104 °F

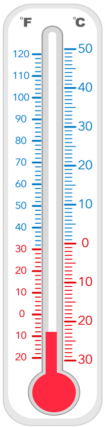

-8 °F

Mashup Math LLC | All Rights Reserved | Get More K-12 Math Worksheets at www.mashupmath.com