Name: _____

Happy Pickle Day!

Pickle Day, celebrated on November 14th each year, is a special day when people celebrate and enjoy the tasty and tangy snack made from cucumbers soaked in brine!

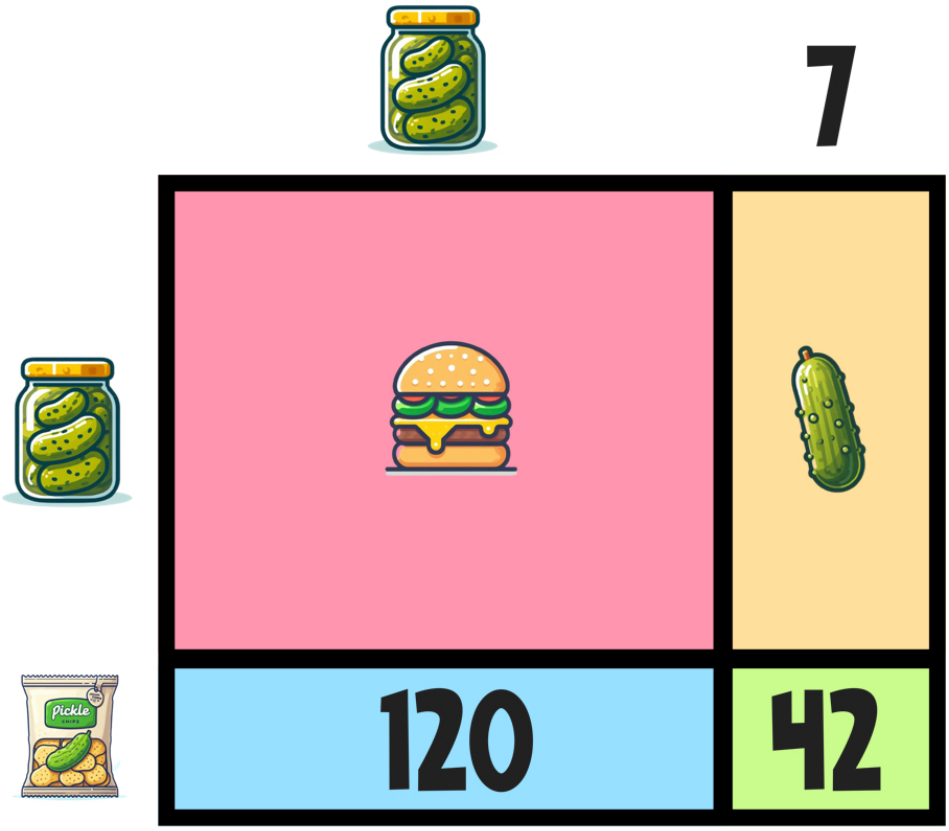

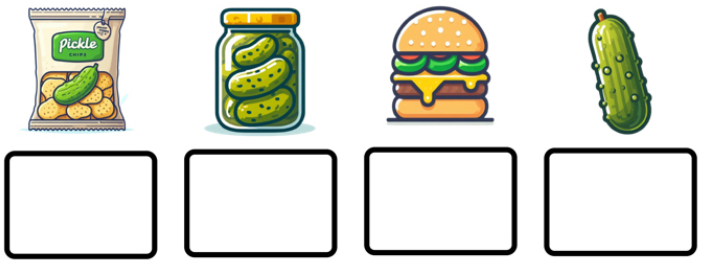

Directions: Find the value of each symbol in the area model below so that the entire box represents the value:

702

Mashup Math LLC | All Rights Reserved | Get more fun K-8 holiday-themed math activities at www.mashupmath.com

Answer Key:

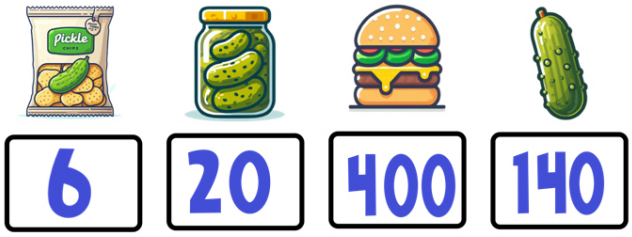

Area Models work like a Bingo Board where each box represents the product of its corresponding column and row and the sum of all four inner boxes represents the total.

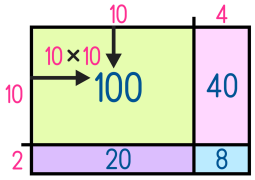

$14 \times 12 = 168$

$$\begin{array}{r} 100 \\ 40 \\ 20 \\ +\ \ 8 \\ \hline 168 \end{array}$$

This activity is a free sample from the K-8 Math Worksheet Libraries available on our membership site.

Visit www.mashupmath.com/membership-plans to learn more and sign-up for a free trial today!

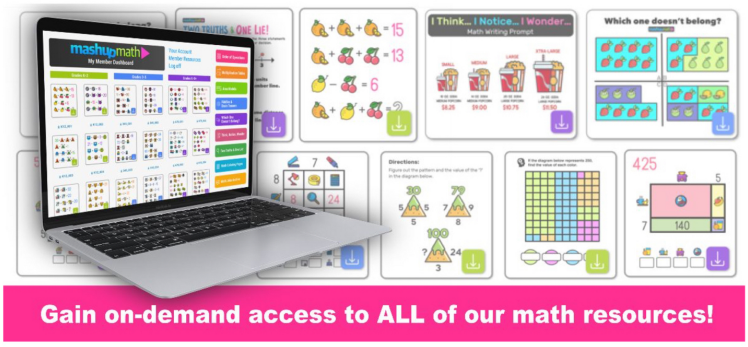

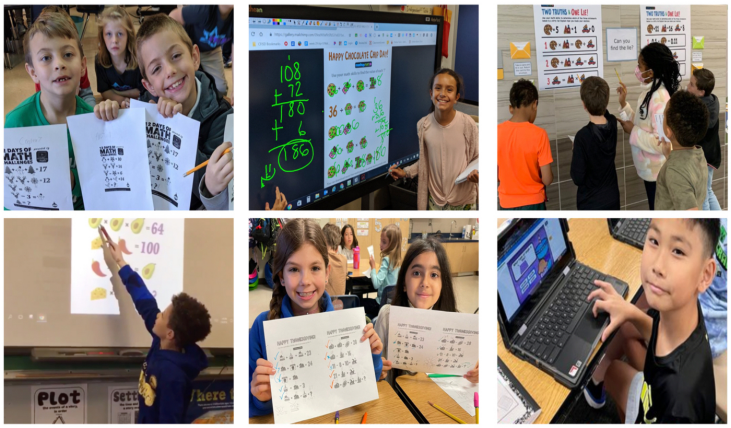

Mashup Math LLC | All Rights Reserved | Get more fun K-8 holiday-themed math activities at www.mashupmath.com