Name: _____

Naming Shapes

Directions: Use the word bank below to complete the table.

WORD BANK

Circle	**Triangle**	**Square**
Oval	**Diamond**	**Rectangle**

SHAPE	NAME
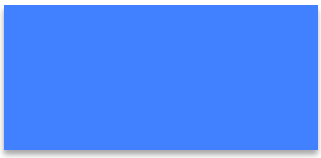	
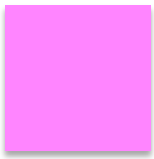	
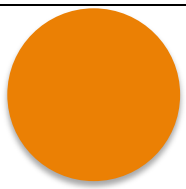	
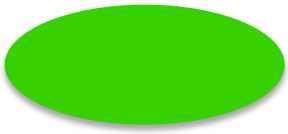	
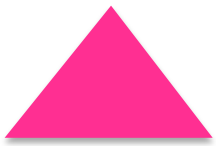	
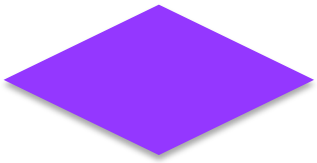	

Mashup Math LLC | All Rights Reserved | Get More K-12 Math Worksheets at www.mashupmath.com

ANSWER KEY

SHAPE	NAME
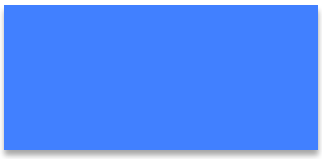	RECTANGLE
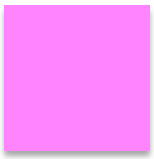	SQUARE
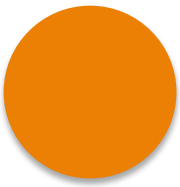	CIRCLE
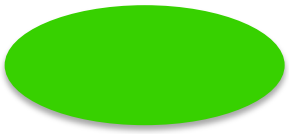	OVAL
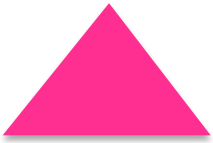	TRIANGLE
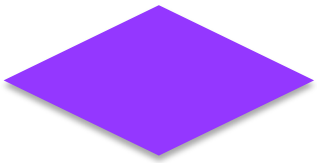	DIAMOND

Mashup Math LLC | All Rights Reserved | Get More K-12 Math Worksheets at www.mashupmath.com