Name: _____

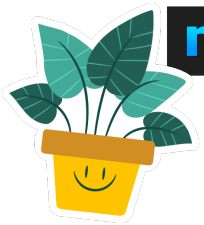

# Multiplying Using Arrays

**Directions:** Color in the grid to solve each multiplication problem.

8 x 5 = ____

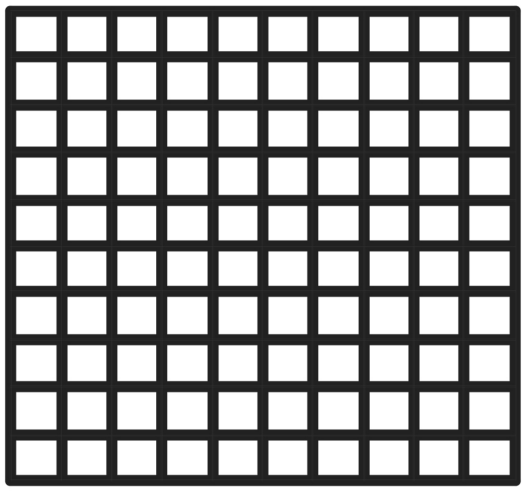

9 x 7 = ____

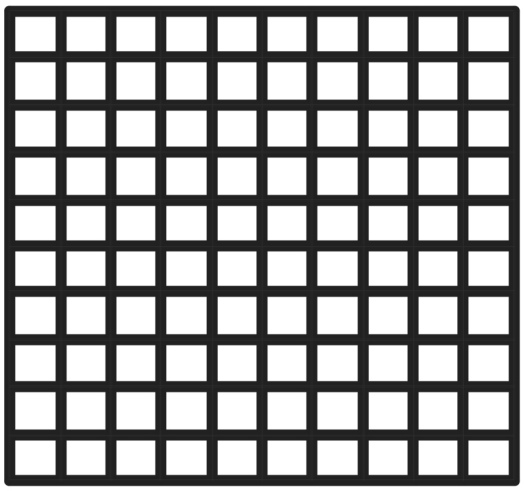

8 x 6 = ____

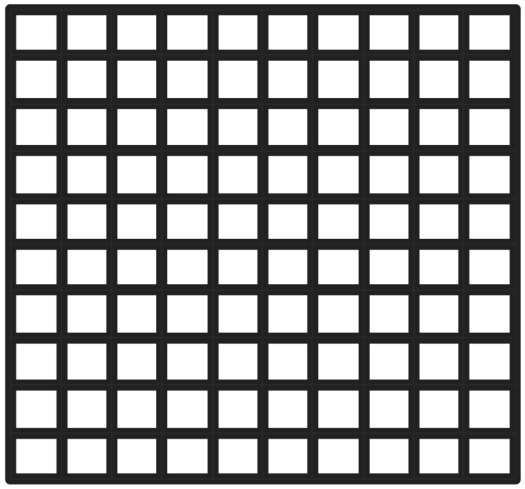

5 x 7 = ____

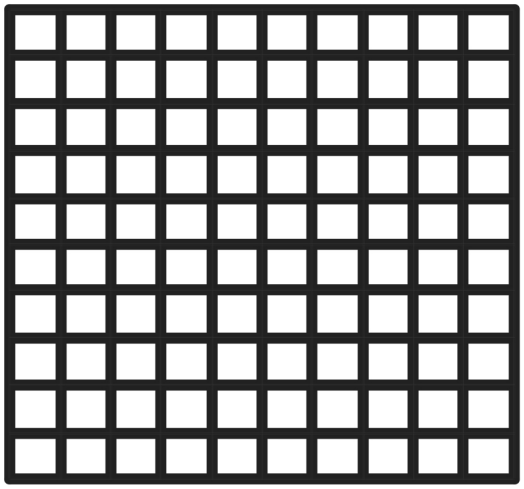

Mashup Math LLC | All Rights Reserved | Get More K-12 Math Worksheets at www.mashupmath.com

***ANSWER KEY***

8 x 5 = 40

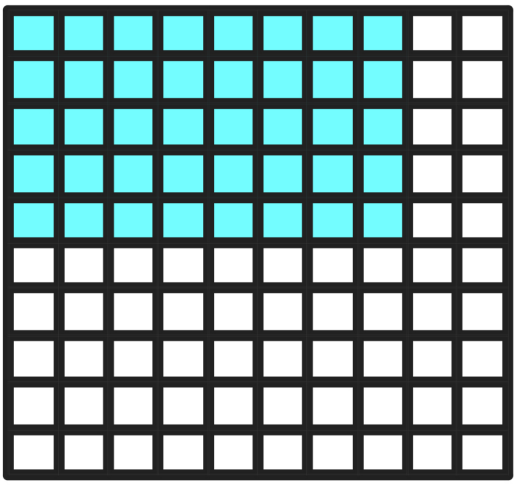

9 x 7 = 63

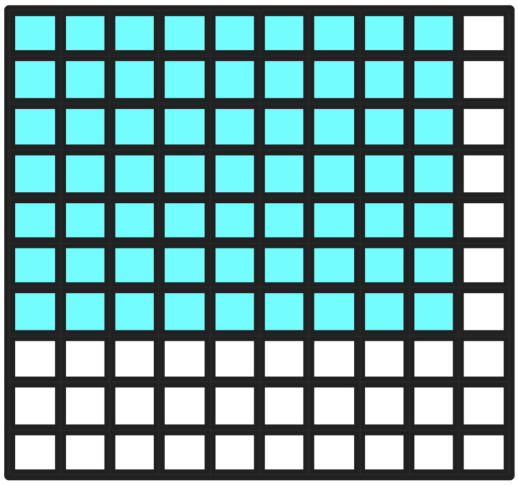

8 x 6 = 48

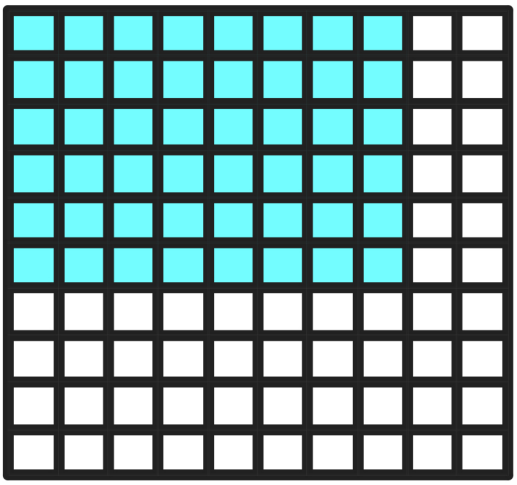

5 x 7 = 35

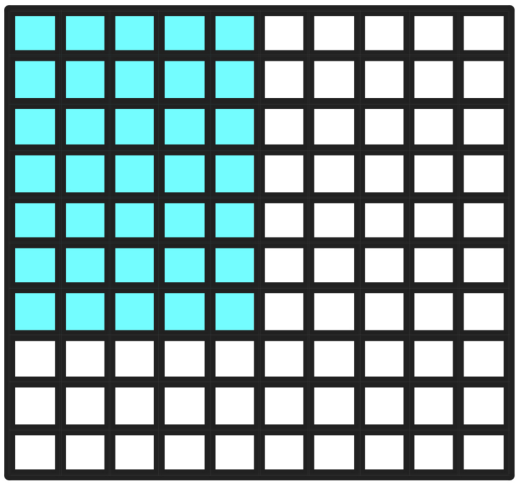

Mashup Math LLC | All Rights Reserved | Get More K-12 Math Worksheets at www.mashupmath.com