Name: _____

Multiplying Using Arrays

Directions: Color in the grid to solve each multiplication problem.

8 x 8 = ___

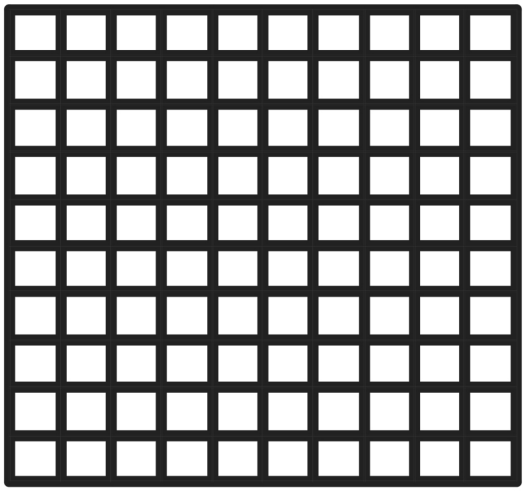

5 x 6 = ___

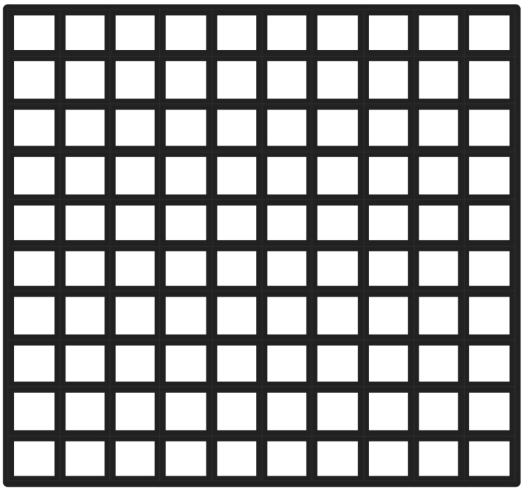

7 x 8 = ___

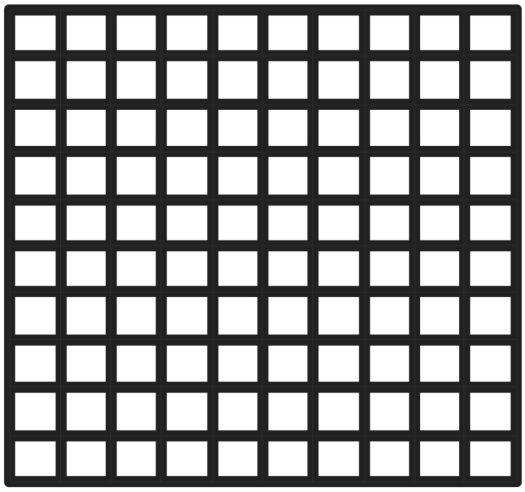

4 x 9 = ___

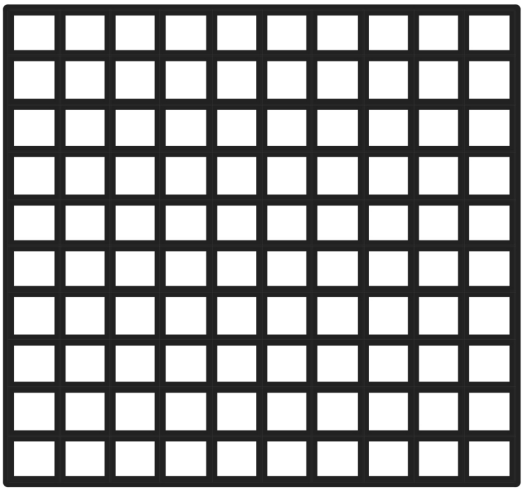

Mashup Math LLC | All Rights Reserved | Get More K-12 Math Worksheets at www.mashupmath.com

ANSWER KEY

8 x 8 = 64

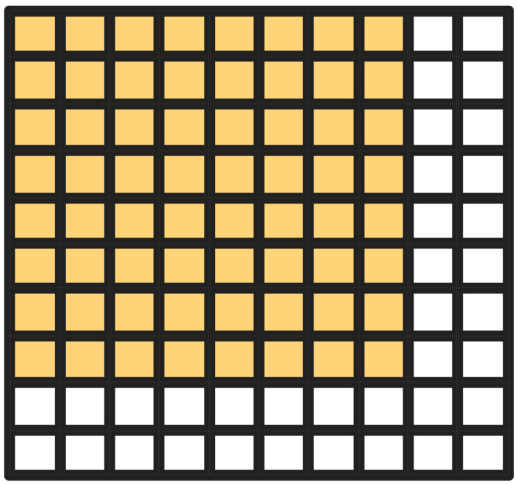

5 x 6 = 30

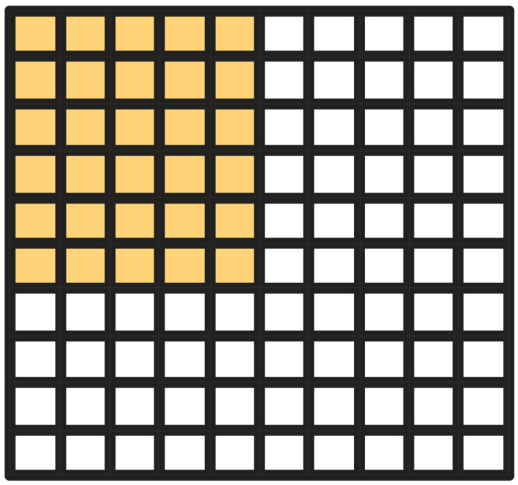

7 x 8 = 56

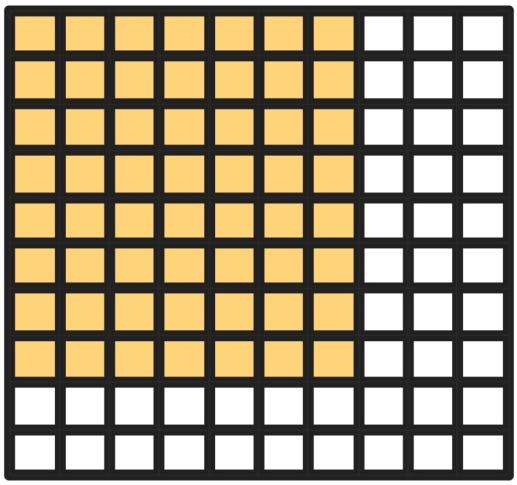

4 x 9 = 36

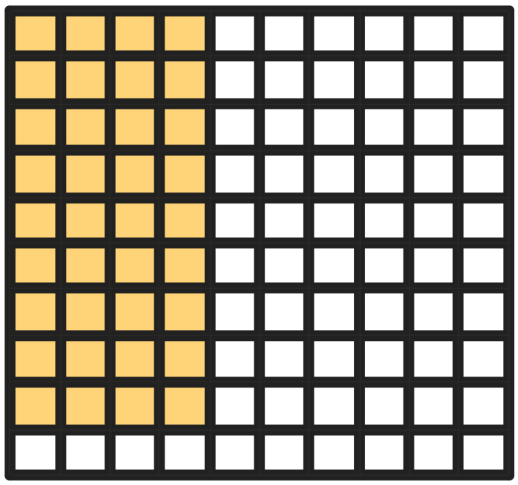

Mashup Math LLC | All Rights Reserved | Get More K-12 Math Worksheets at www.mashupmath.com