Name: _____

Multiplying Using Arrays

Directions: Color in the grid to solve each multiplication problem.

4 x 4 = ___

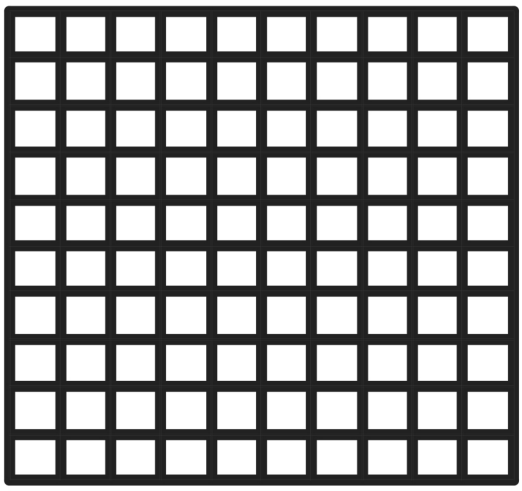

3 x 8 = ___

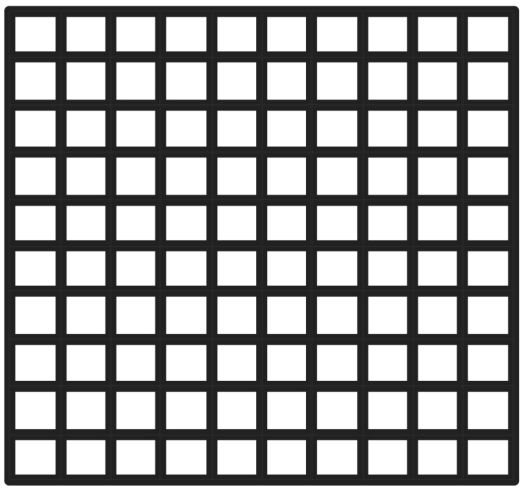

7 x 4 = ___

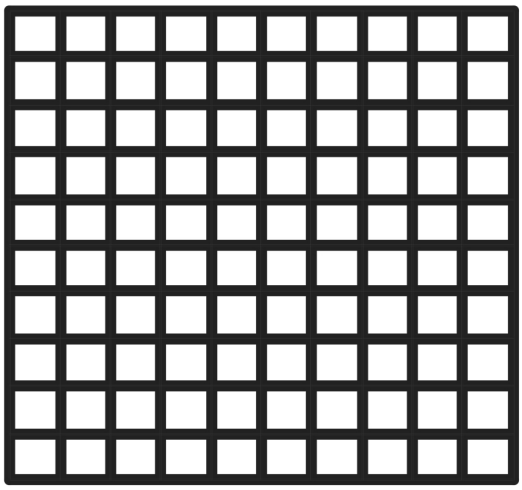

10 x 2 = ___

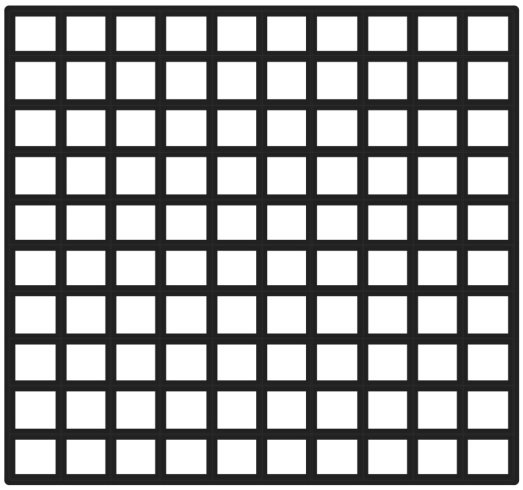

Mashup Math LLC | All Rights Reserved | Get More K-12 Math Worksheets at www.mashupmath.com

ANSWER KEY

4 x 4 = 16

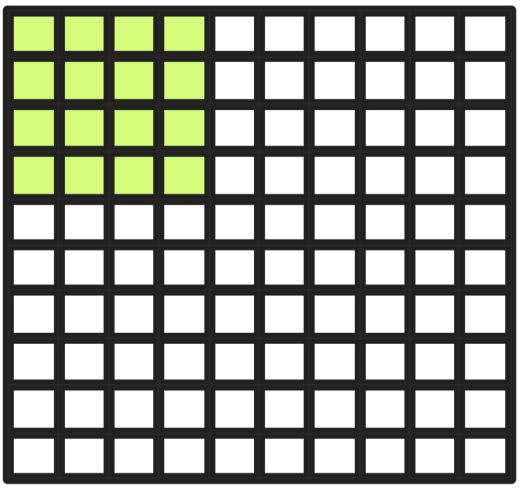

3 x 8 = 24

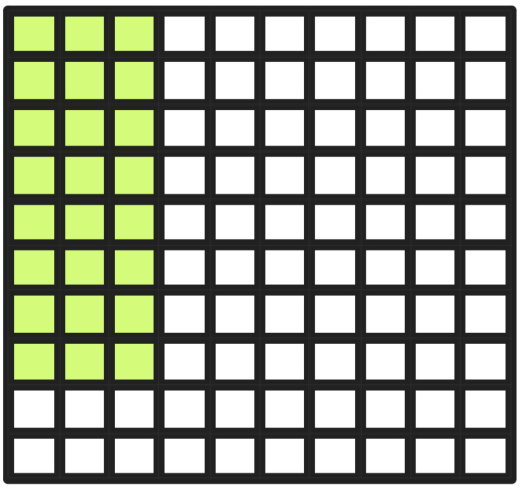

7 x 4 = 28

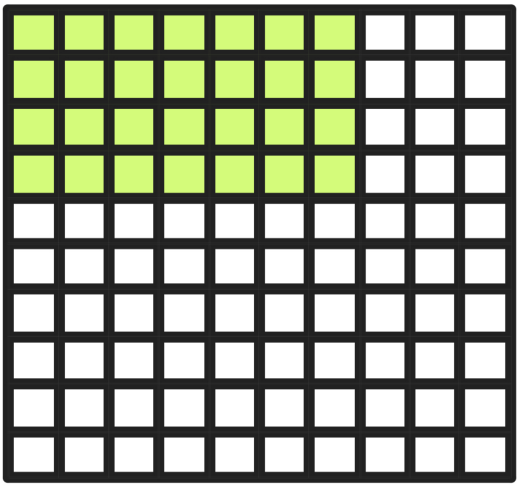

10 x 2 = 20

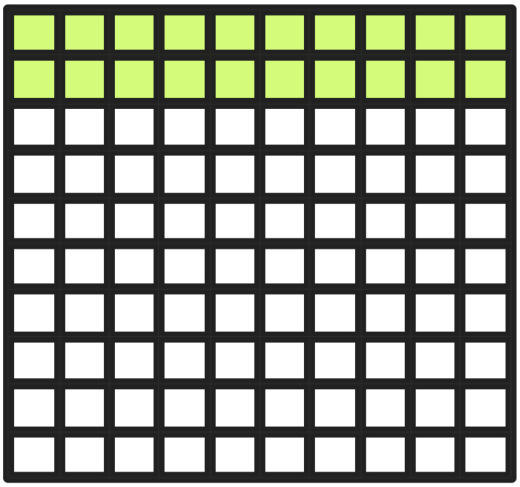

Mashup Math LLC | All Rights Reserved | Get More K-12 Math Worksheets at www.mashupmath.com