Name: _____

Measuring Using a Ruler

Directions: Measure each object using the given ruler.

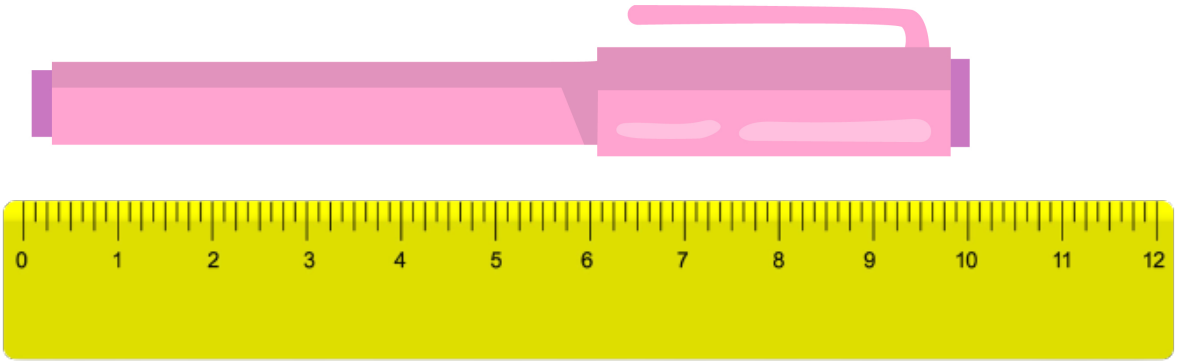

The object is _____ inches long.

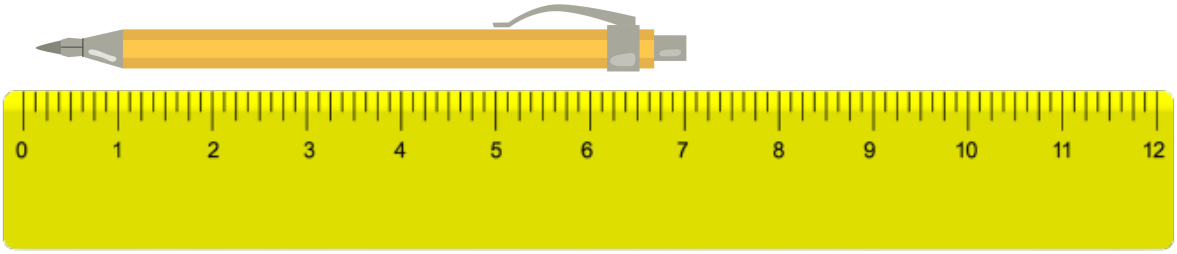

The object is _____ inches long.

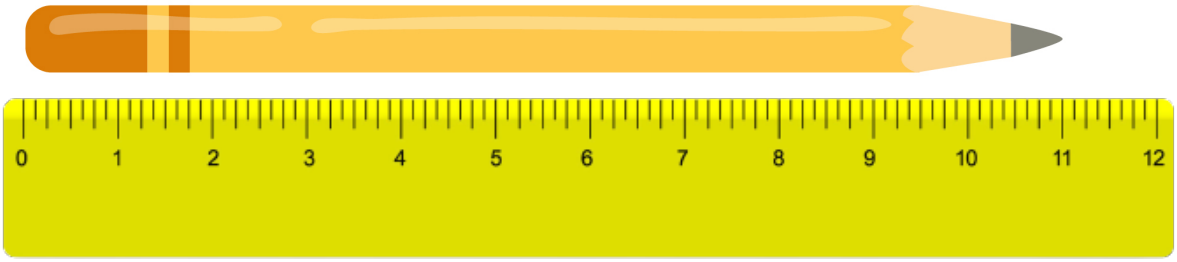

The object is _____ inches long.

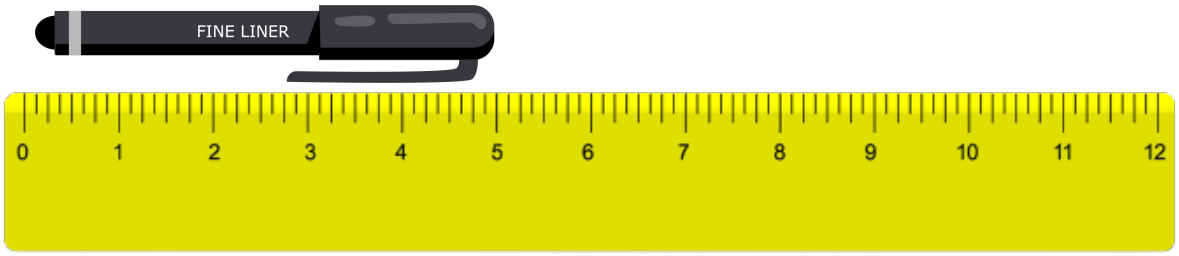

The object is _____ inches long.

Mashup Math LLC | All Rights Reserved | Get More K-12 Math Worksheets at www.mashupmath.com

ANSWER KEY

10 inches
7 inches
11 inches
5 inches

Mashup Math LLC | All Rights Reserved | Get More K-12 Math Worksheets at www.mashupmath.com