Name: _____

Measuring Lengths to Nearest Quarter Inch

Directions: Using the image of the ruler, measure the length of each object to the nearest quarter inch.

1.

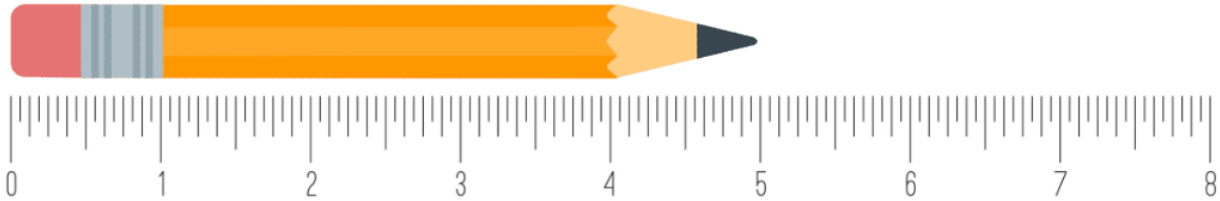

_____

2.

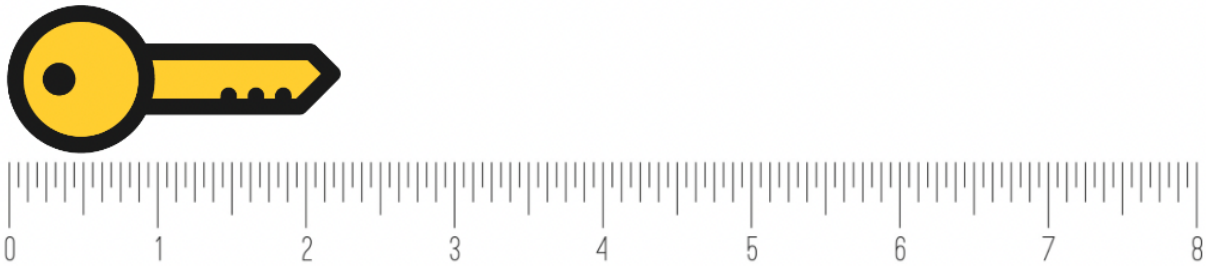

_____

3.

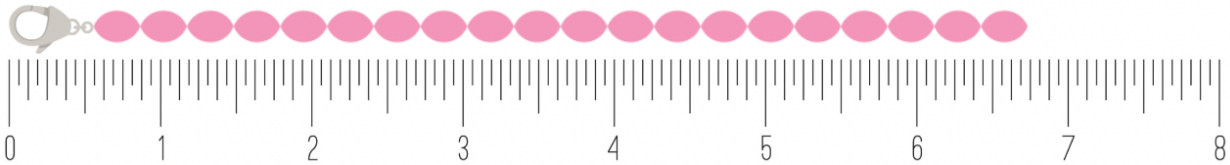

_____

4.

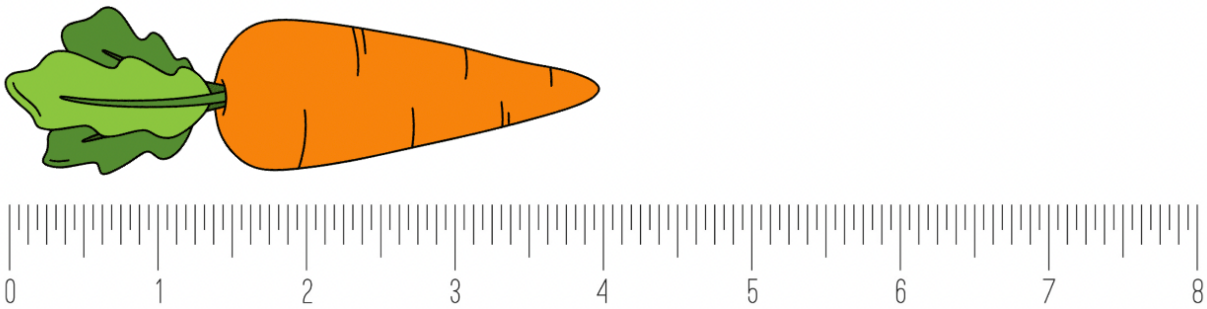

_____

5.

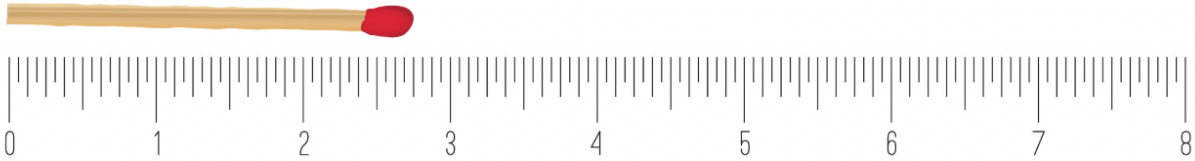

_____

Mashup Math LLC | All Rights Reserved | Get More K-12 Math Worksheets at www.mashupmath.com

ANSWER KEY

1.

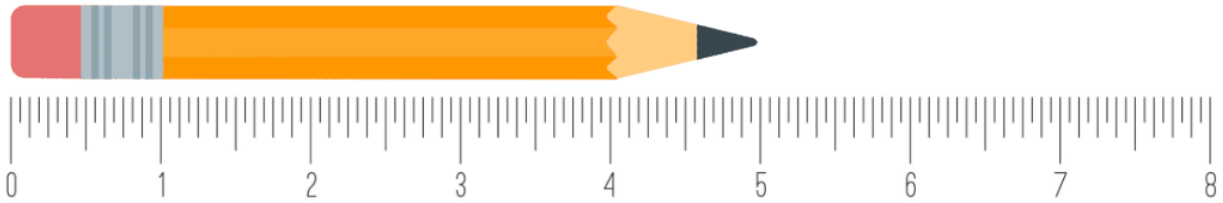

5 in

2.

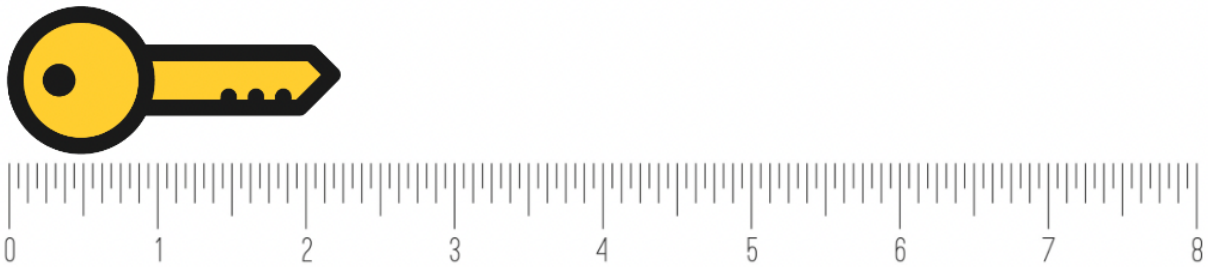

2 1/4 in

3.

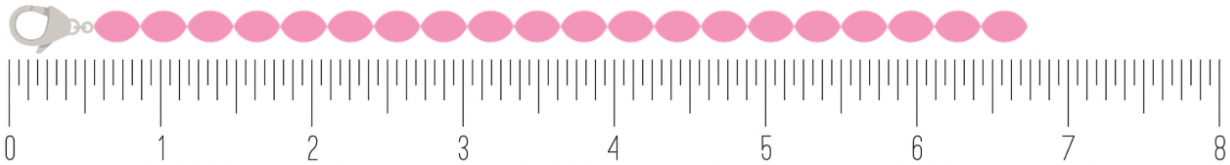

6 3/4 in

4.

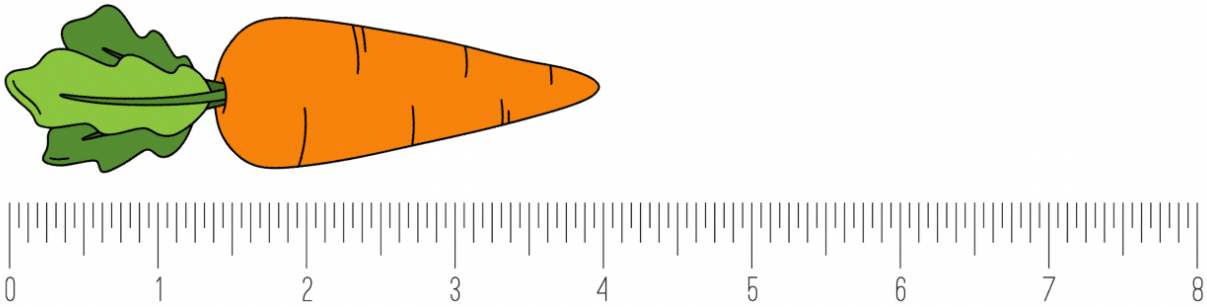

4 in

5.

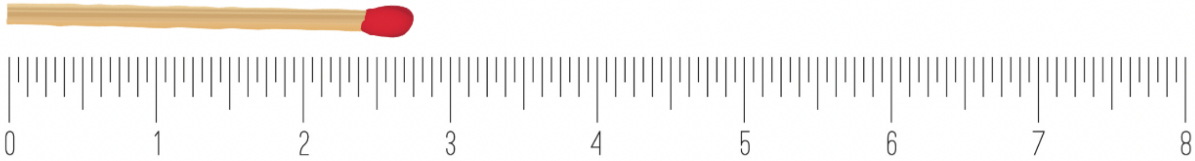

2 3/4 in

Mashup Math LLC | All Rights Reserved | Get More K-12 Math Worksheets at www.mashupmath.com