Name: _____

Measuring Lengths to Nearest Millimeter

Directions: Using the image of the ruler, measure the length of each object to the nearest millimeter.

1.

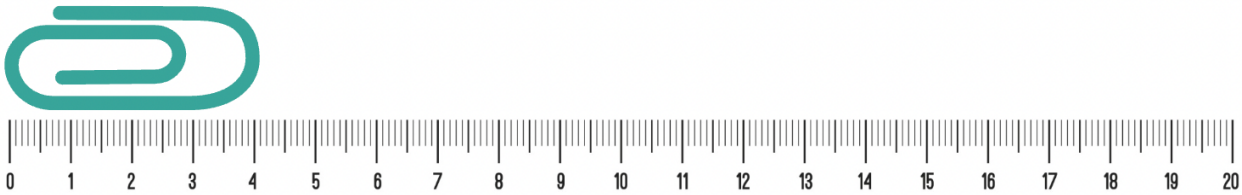

_____

2.

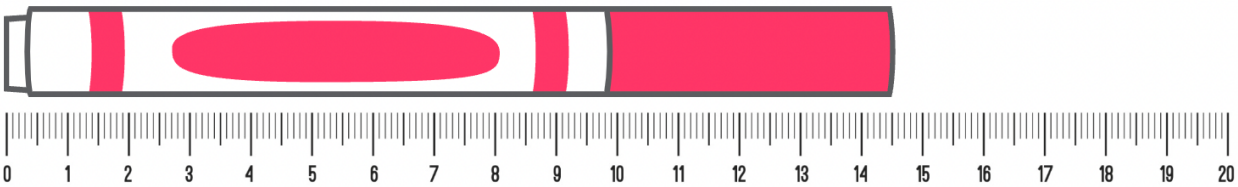

_____

3.

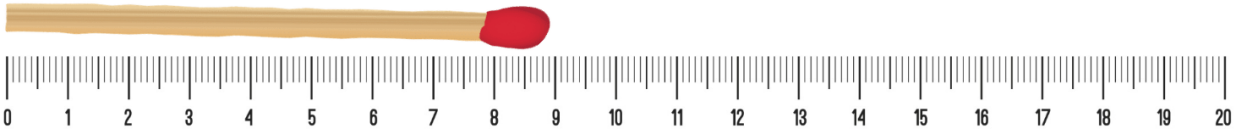

_____

4.

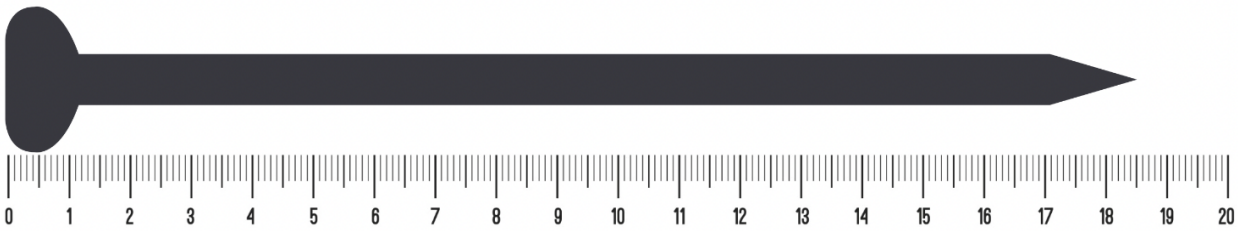

_____

5.

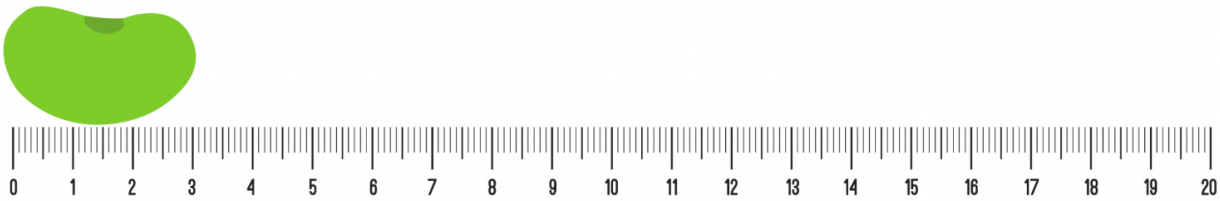

_____

Mashup Math LLC | All Rights Reserved | Get More K-12 Math Worksheets at www.mashupmath.com

ANSWER KEY

1.

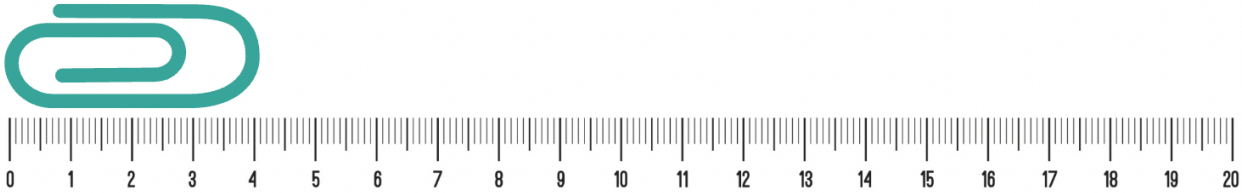

4 mm

2.

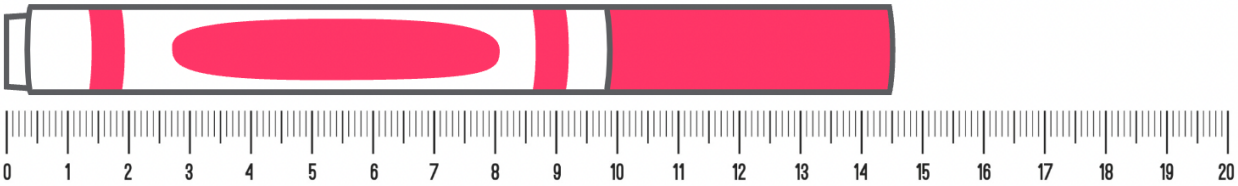

14.5 mm

3.

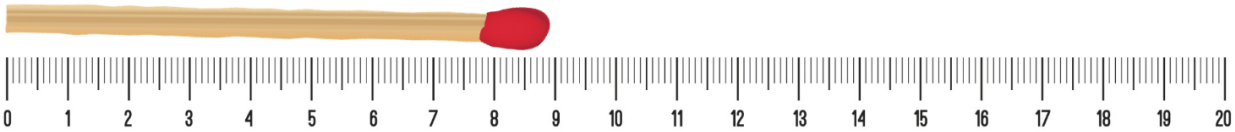

9 mm

4.

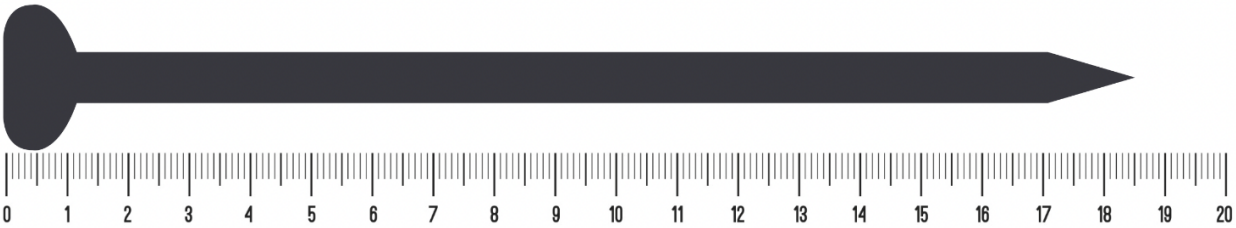

18.5 mm

5.

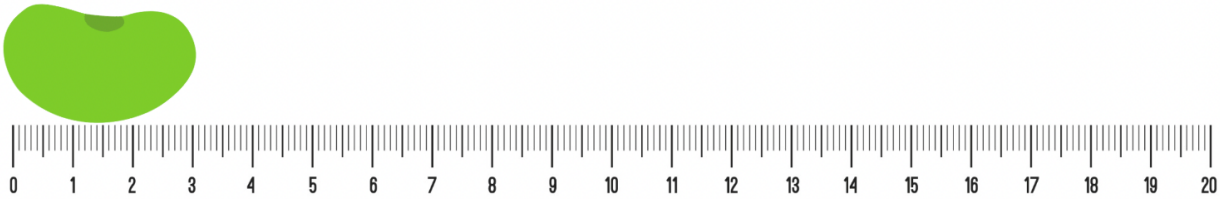

3 mm

Mashup Math LLC | All Rights Reserved | Get More K-12 Math Worksheets at www.mashupmath.com