Name: _____

Teddy Squares (and Rectangles too)!

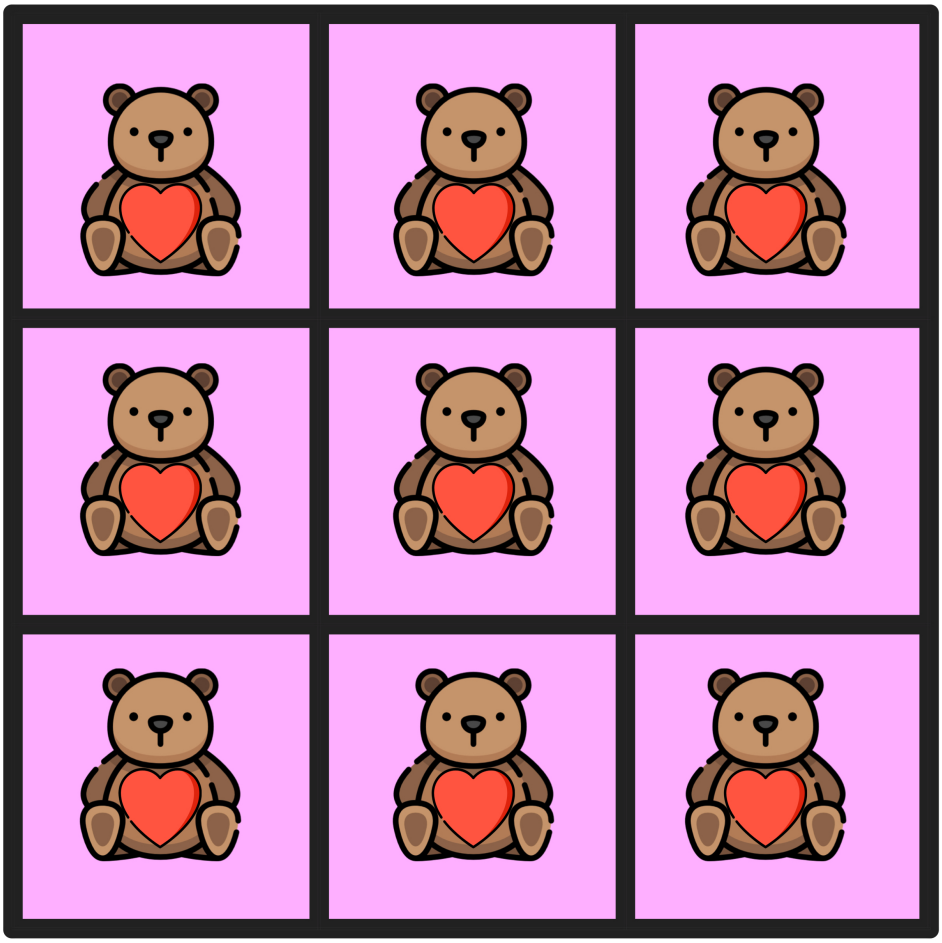

Directions: There are nine teddy bears in the grid below.

How many total squares are there? How many total rectangles?

My Answer:

There are _____ **total squares** and there are _____ **total rectangles**.

SAMPLE

Mashup Math LLC | All Rights Reserved | Get more fun K-8 holiday-themed math activities at www.mashupmath.com

ANSWER KEY

14 total squares

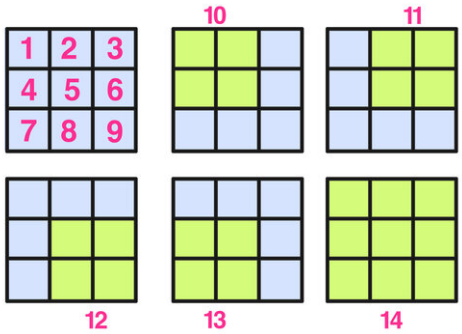

36 total rectangles

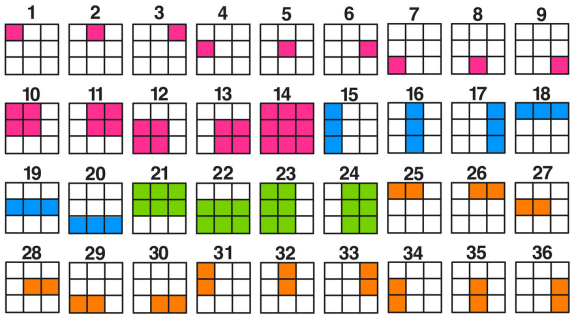

This activity is a free sample from the K-8 Math Worksheet Libraries available on our membership site.

Visit www.mashupmath.com/membership-plans to learn more and sign-up for a free trial today!

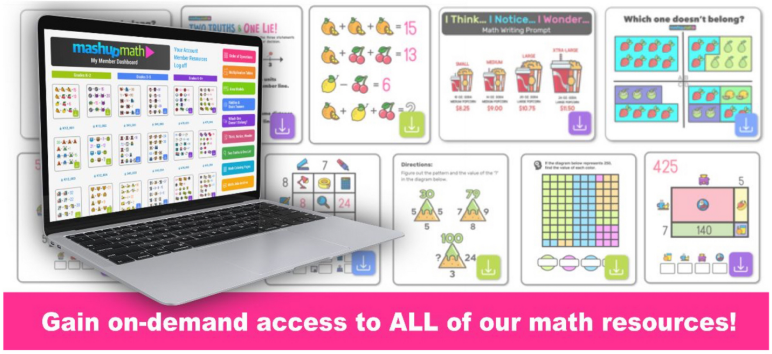

Gain on-demand access to ALL of our math resources!

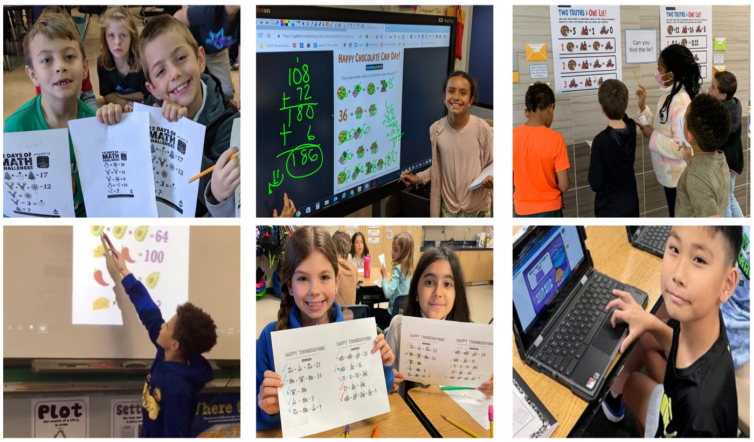

Mashup Math LLC | All Rights Reserved | Get more fun K-8 holiday-themed math activities at www.mashupmath.com