Name: _____

Happy Jelly Bean Day!

Directions: Use your math skills to find the value of each symbol in the multiplication table below:

	5		9
		49	
9			
	50		

Mashup Math LLC | All Rights Reserved | Get more fun K-8 holiday-themed math activities at www.mashupmath.com

Key:

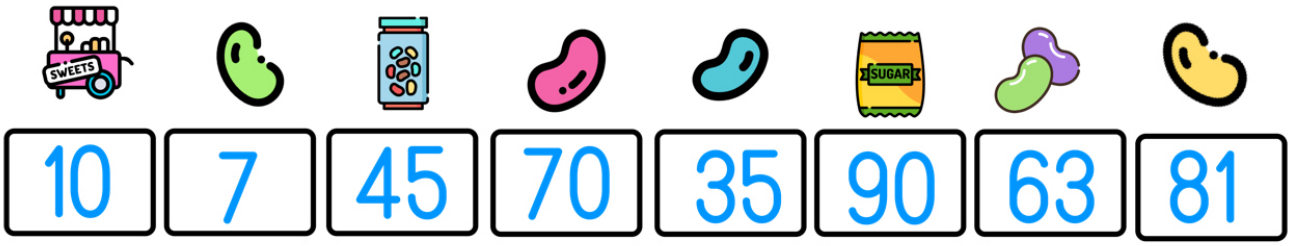

Multiplication tables work like a Bingo Board where each box represents the product of its corresponding column and row.

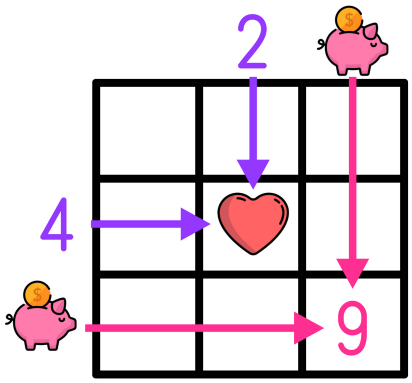

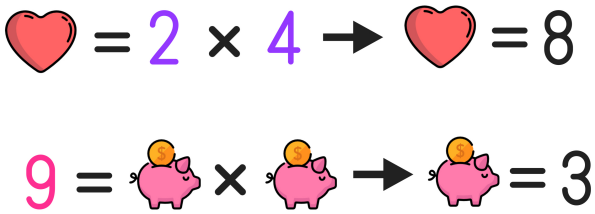

Mashup Math LLC | All Rights Reserved | Get more fun K-8 holiday-themed math activities at www.mashupmath.com