Name: _____

INTEGERS OF A NUMBER LINE

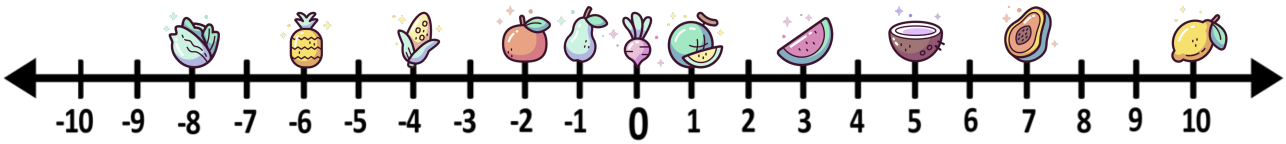

PART I:

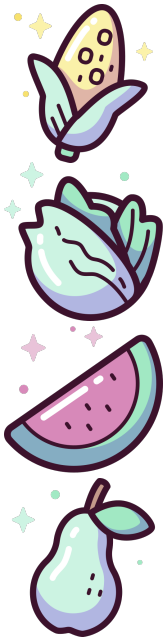

Write the integer for the location of each symbol on the number line below.

_____

_____

_____

_____

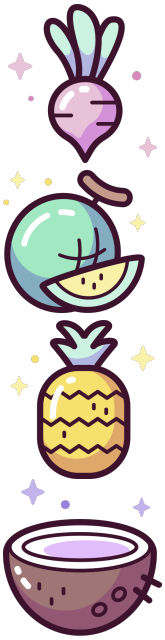

_____

_____

_____

_____

PART II: Answer each of the following.

1.) Which integer is 5 units to the left of -2? _____

2.) Which integer is 3 units to the right of 6? _____

3.) Which integer is 5 units to left of -5? _____

4.) Which integer 4 units to the right of 4? _____

5.) Which integer is 6 units to the right of -8? _____

Mashup Math LLC | All Rights Reserved | Get More K-12 Math Worksheets at www.mashupmath.com

ANSWER KEY

PART I

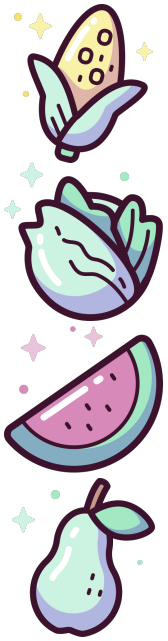

-4

-8

3

-1

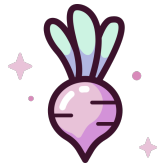

0

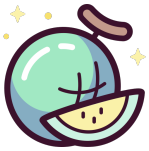

1

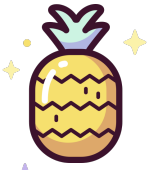

-6

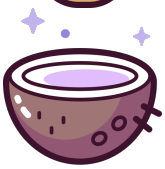

5

PART II

1.) Which integer is 5 units to the left of -2? **-7**

2.) Which integer is 3 units to the right of 6? **9**

3.) Which integer is 5 units to left of -5? **-10**

4.) Which integer 4 units to the right of 4? **0**

5.) Which integer is 6 units to the right of -8? **-2**

Mashup Math LLC | All Rights Reserved | Get More K-12 Math Worksheets at www.mashupmath.com