Name: _____

Lesson Guide

This lesson guide accompanies the following video lesson:

Visualizing Equivalent Fractions

Practice Problem

Observe the two pairs of shapes representing fractions.
For each pair, shade in the second shape to make each pair represent equivalent fractions.

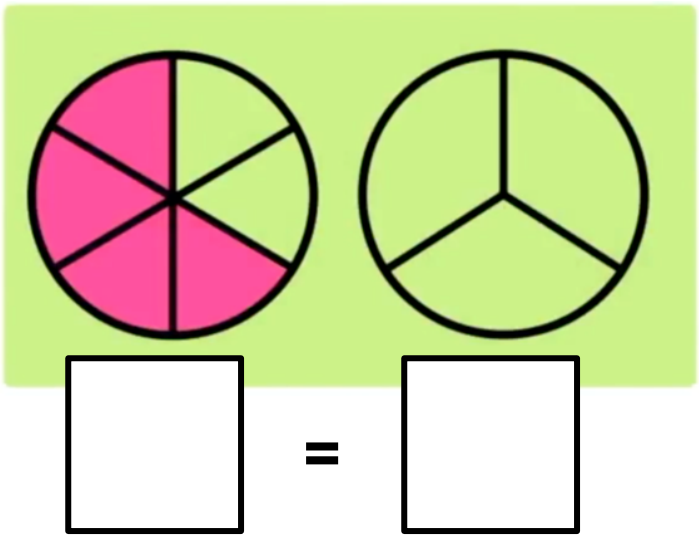

=

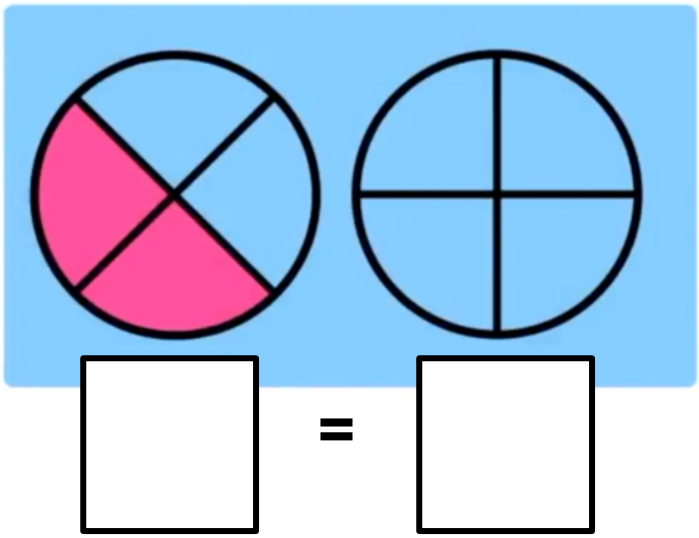

=

Your Turn!

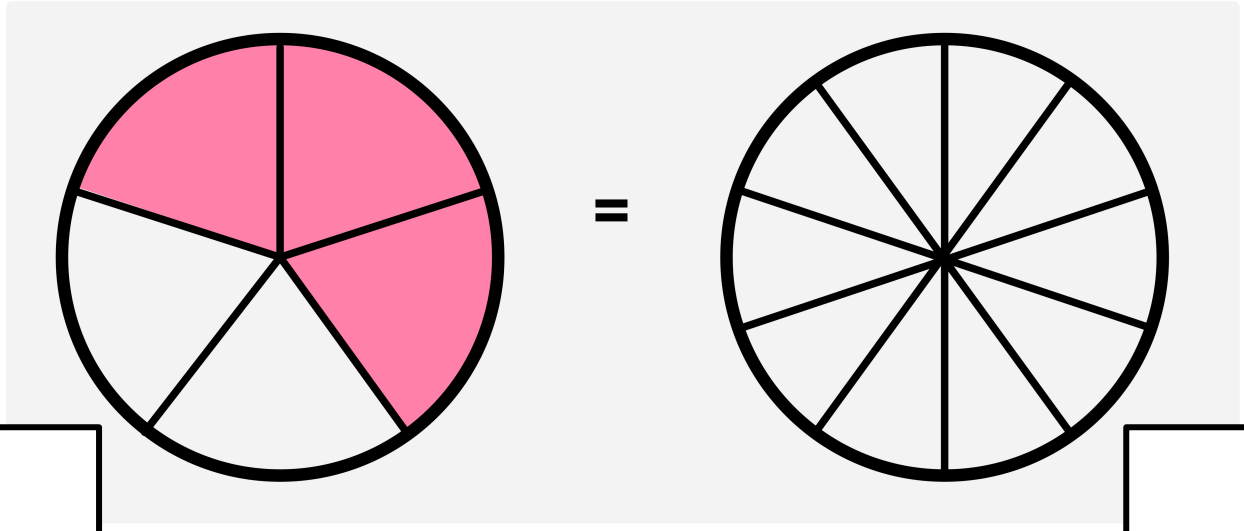

For each pair, shade in the second shape to make equivalent fractions.

=

Mashup Math LLC | All Rights Reserved | Get More K-12 Math Worksheets at www.mashupmath.com