Name: _____ Date: _____

TWO TRUTHS & ONE LIE!

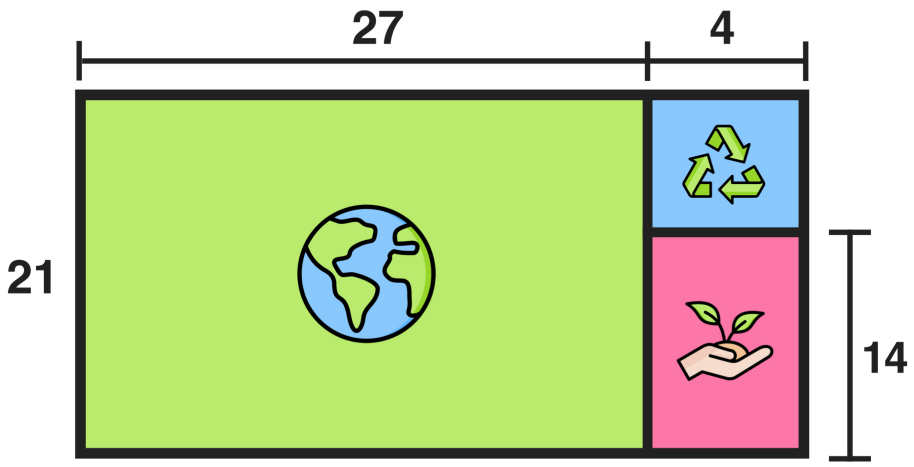

Use your math skills to determine which of the three statements below is a dirty lie! Explain how you made your decision.

1. The area of is 567 square units

2. The area of is 56 square units.

3. The area of is 16 square units.

My Answer: _____

Mashup Math LLC | All Rights Reserved | Get more fun K-8 holiday-themed math activities at www.mashupmath.com

Key: 3

Mashup Math LLC | All Rights Reserved | Get more fun K-8 holiday-themed math activities at www.mashupmath.com