Name: _____

Drawing Rectangles of Different Areas (C)

Directions: Use the grids below to draw a rectangle with the given area. Note that there can be several different ways to draw each rectangle!

Area of 49 square units

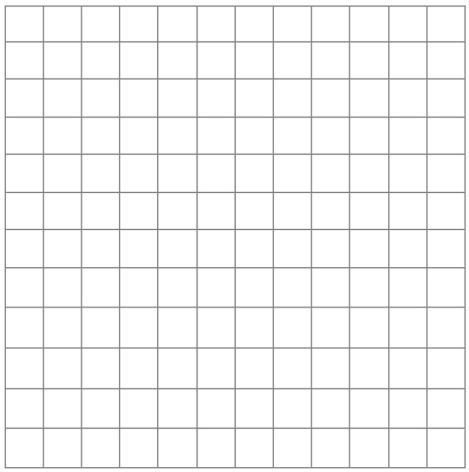

Area of 32 square units

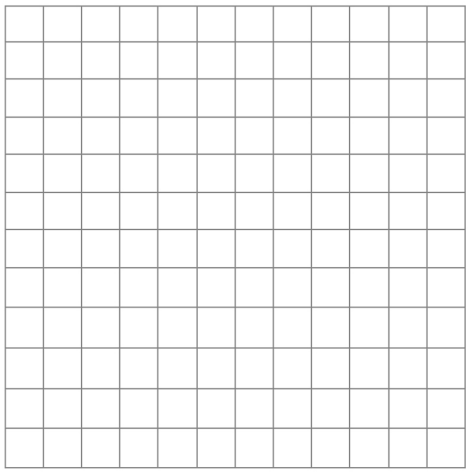

Area of 40 square units

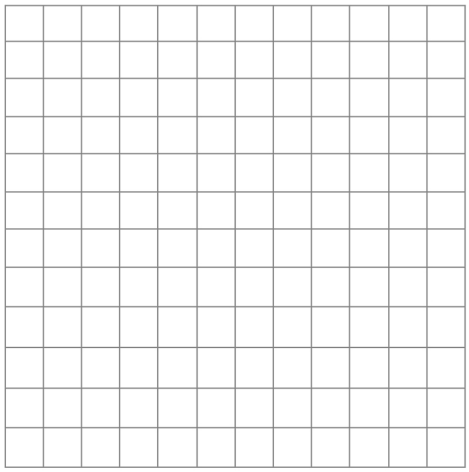

Area of 64 square units

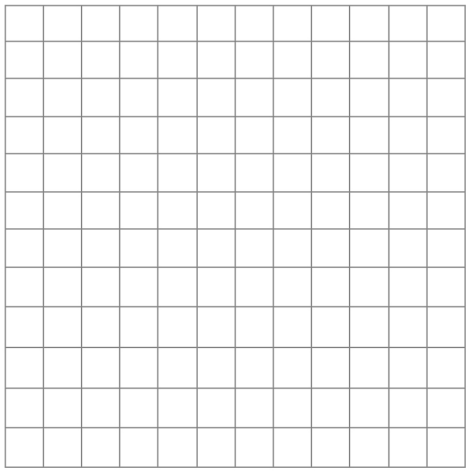

Mashup Math LLC | All Rights Reserved | Get More K-12 Math Worksheets at www.mashupmath.com