Name: _____

Drawing Rectangles of Different Areas (B)

Directions: Use the grids below to draw a rectangle with the given area. Note that there can be several different ways to draw each rectangle!

Area of 9 square units

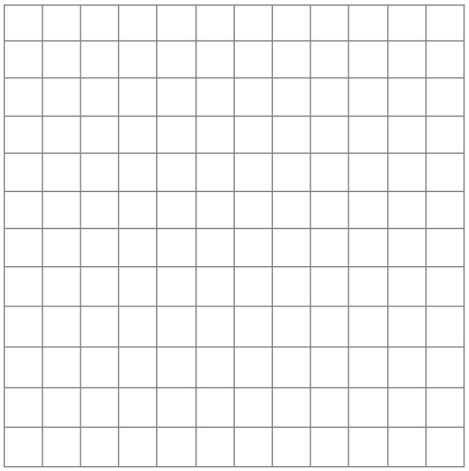

Area of 15 square units

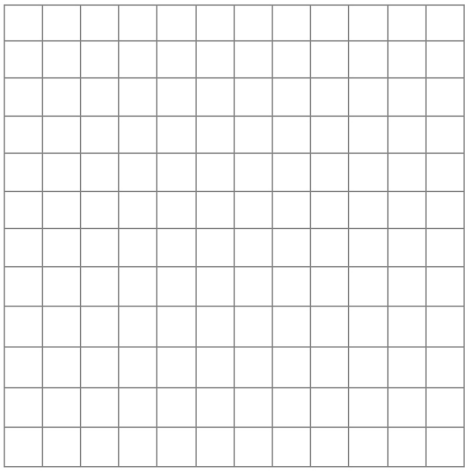

Area of 24 square units

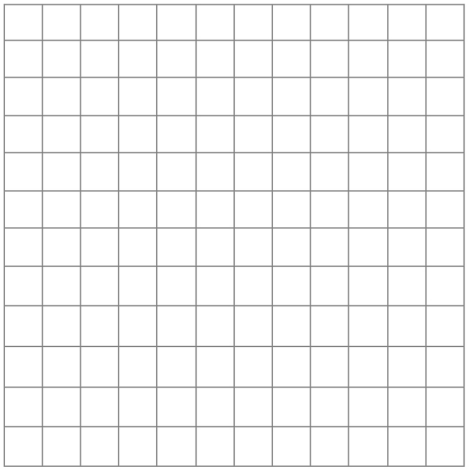

Area of 25 square units

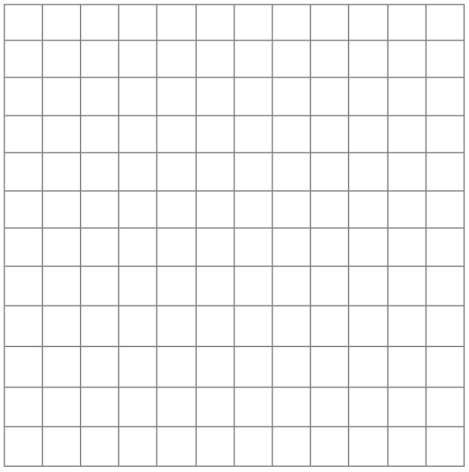

Mashup Math LLC | All Rights Reserved | Get More K-12 Math Worksheets at www.mashupmath.com