Name: _____

Drawing Lines of Symmetry.

Directions: If a shape below has lines of symmetry, draw them. If a shape does not have any lines of symmetry, draw an X through it.

1.

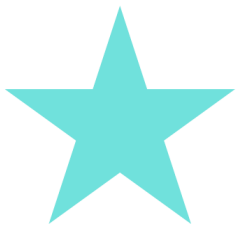

4.

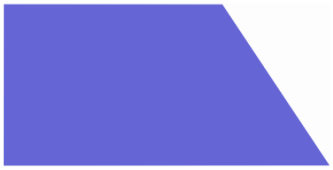

7.

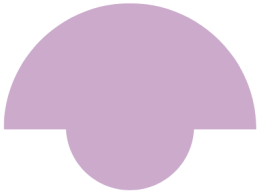

2.

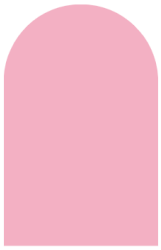

5.

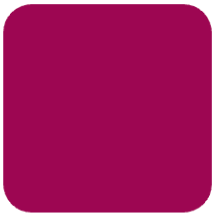

8.

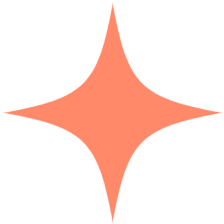

3.

6.

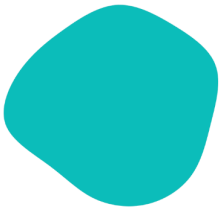

9.

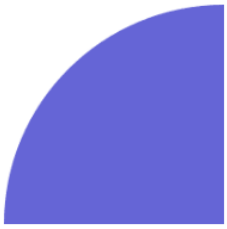

Mashup Math LLC | All Rights Reserved | Get More K-12 Math Worksheets at www.mashupmath.com

ANSWER KEY

1.

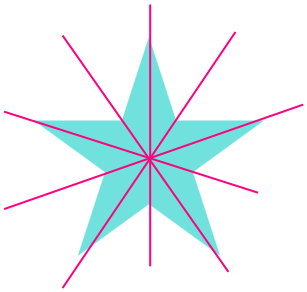

2.

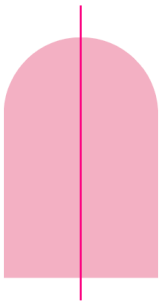

3.

4.

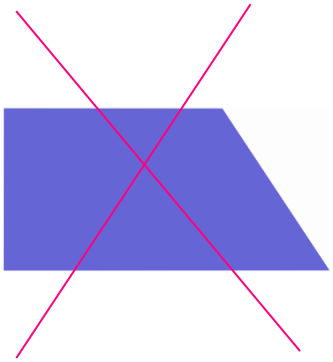

5.

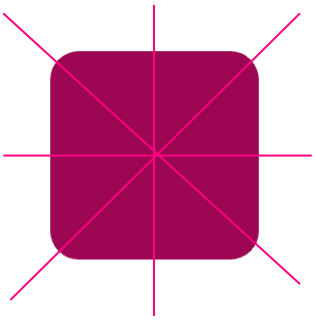

6.

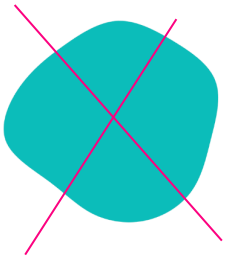

7.

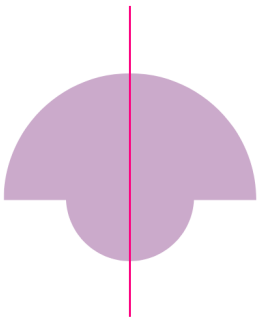

8.

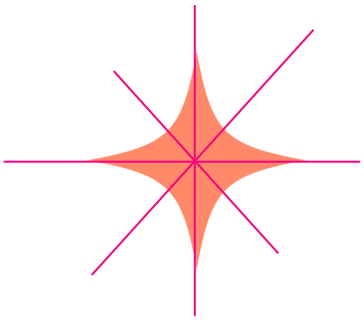

9.

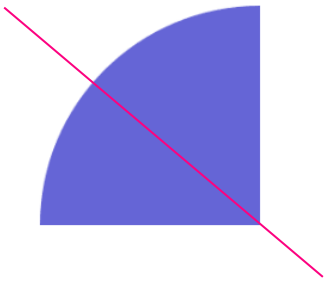

Mashup Math LLC | All Rights Reserved | Get More K-12 Math Worksheets at www.mashupmath.com