Name: _____

Draw the Time on the Clock

Directions: Draw the hands on the clock to represent the time.

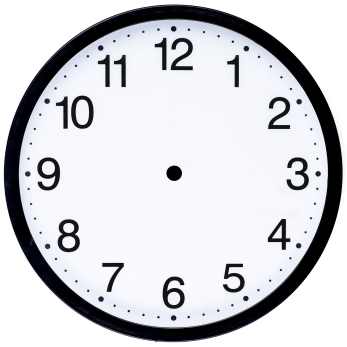

2:45

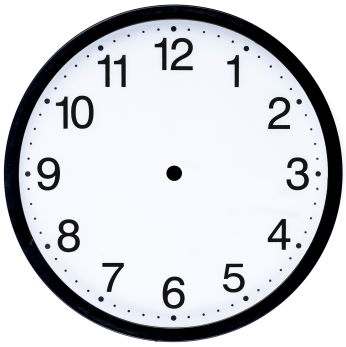

6:30

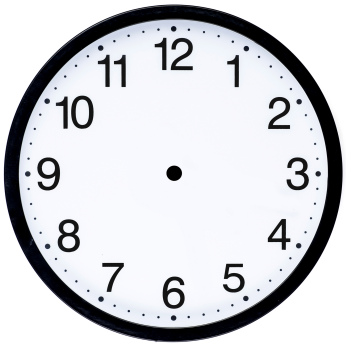

10:15

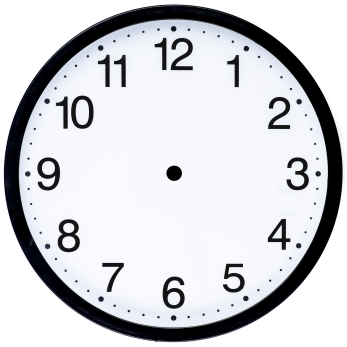

7:15

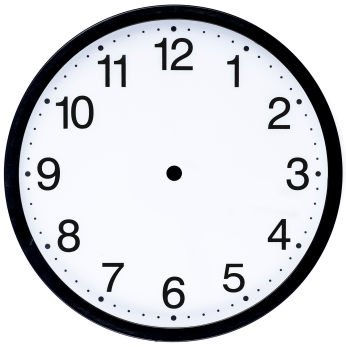

11:45

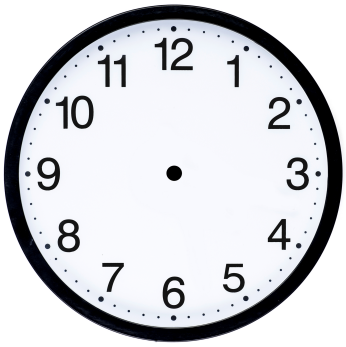

4:30

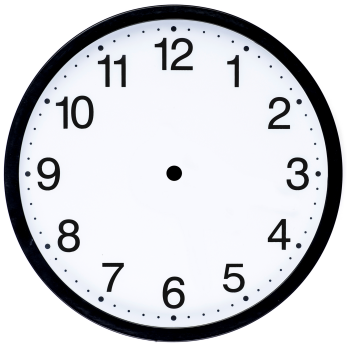

12:00

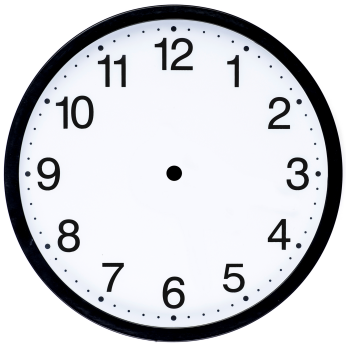

8:45

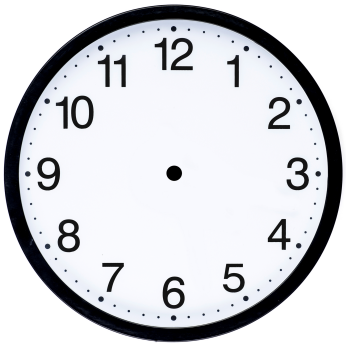

3:15

Mashup Math LLC | All Rights Reserved | Get More K-12 Math Worksheets at www.mashupmath.com

ANSWER KEY

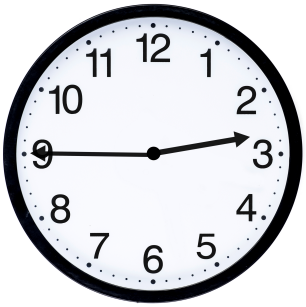

2:45

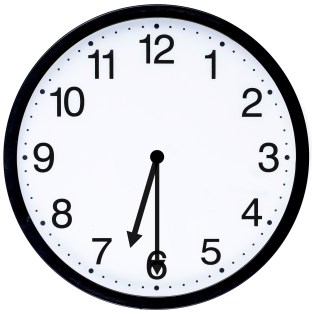

6:30

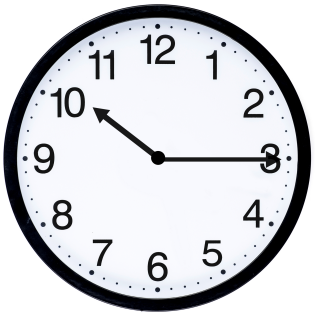

10:15

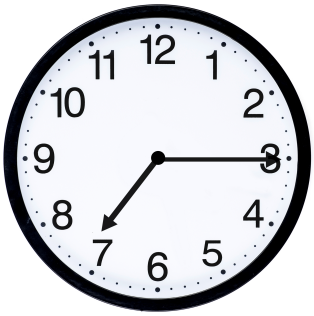

7:15

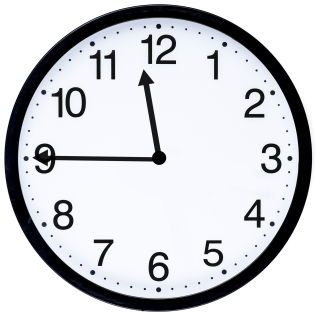

11:45

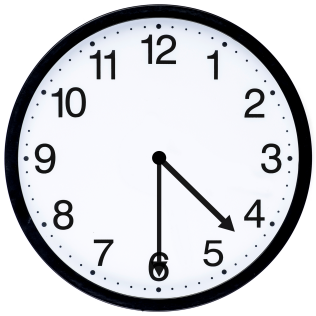

4:30

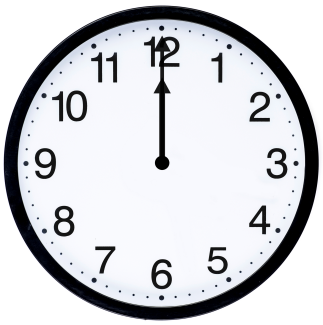

12:00

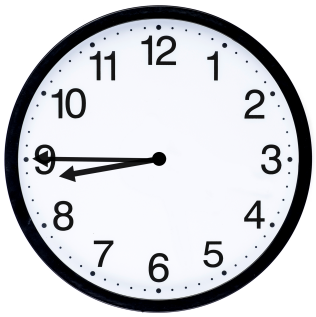

8:45

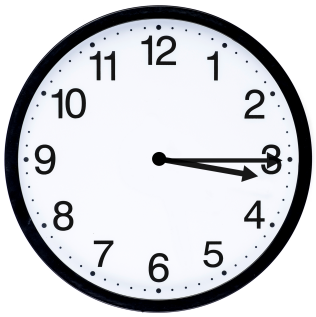

3:15

Mashup Math LLC | All Rights Reserved | Get More K-12 Math Worksheets at www.mashupmath.com