Name: _____

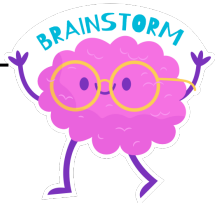

Draw the Time on the Clock

Directions: Draw the hands on the clock to represent the time.

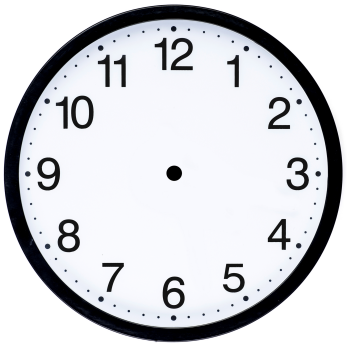

4:00

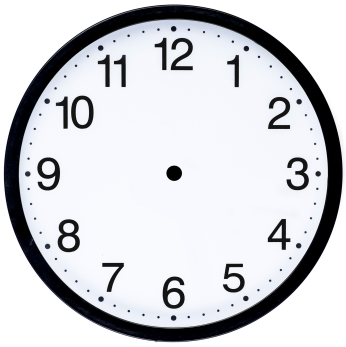

4:30

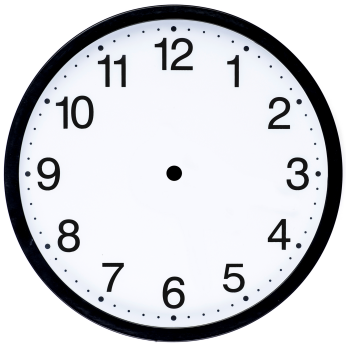

7:30

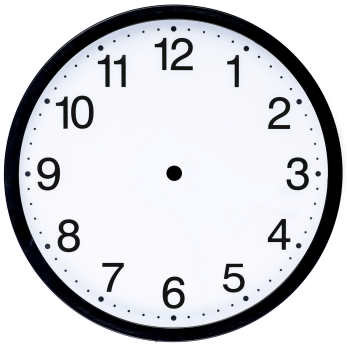

11:30

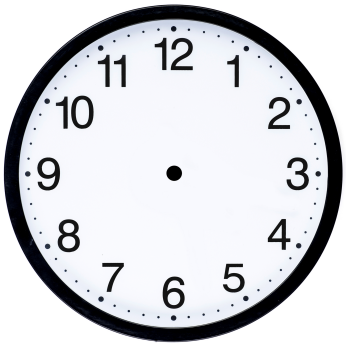

12:30

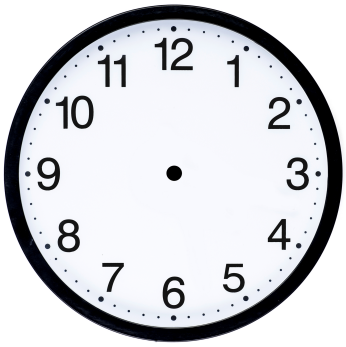

2:30

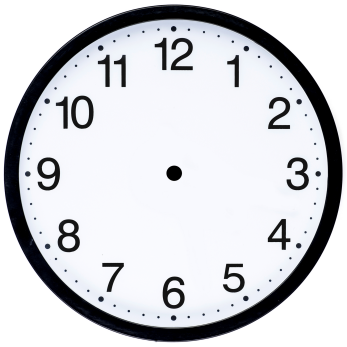

5:00

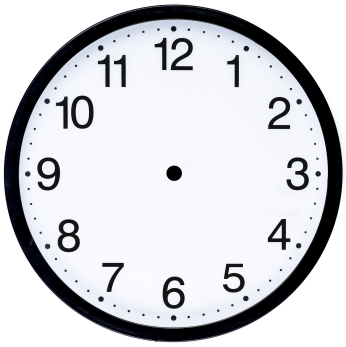

5:30

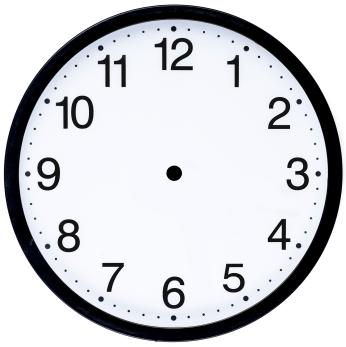

9:30

Mashup Math LLC | All Rights Reserved | Get More K-12 Math Worksheets at www.mashupmath.com

ANSWER KEY

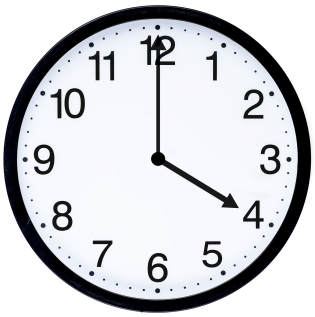

4:00

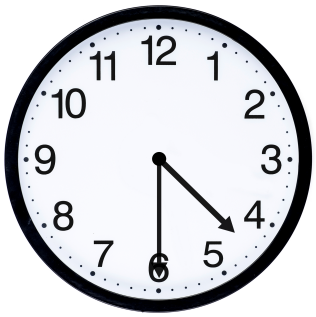

4:30

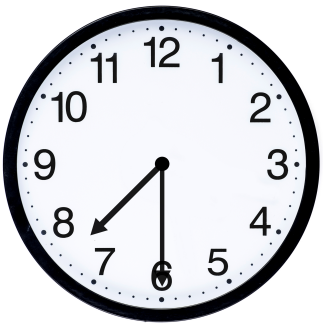

7:30

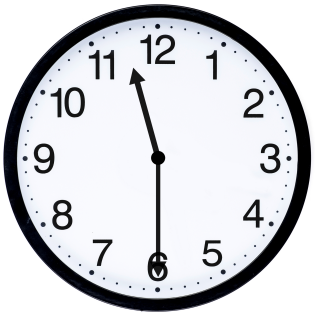

11:30

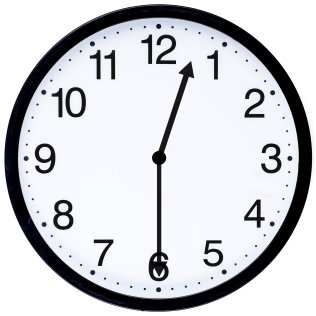

12:30

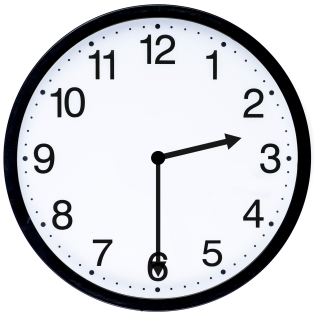

2:30

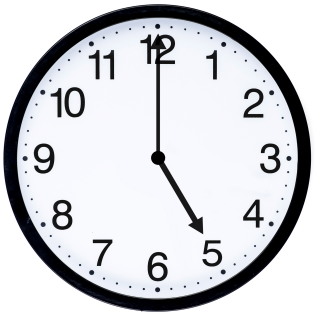

5:00

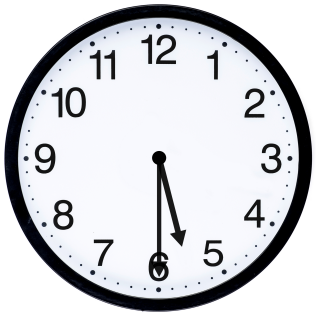

5:30

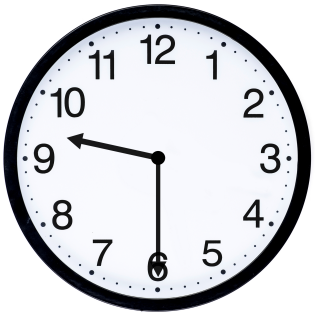

9:30

Mashup Math LLC | All Rights Reserved | Get More K-12 Math Worksheets at www.mashupmath.com