Name: _____

Counting Objects (1-20)

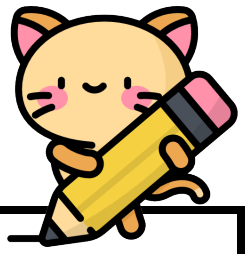

Directions: Circle the number of objects that matches the given number.

Circle 10:

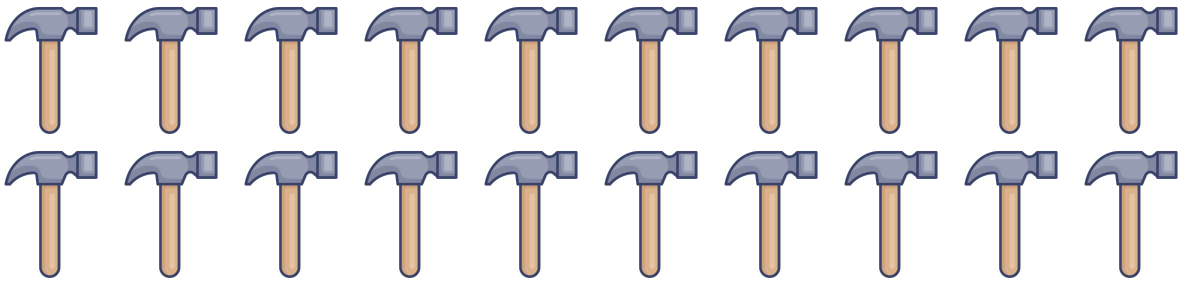

Circle 12:

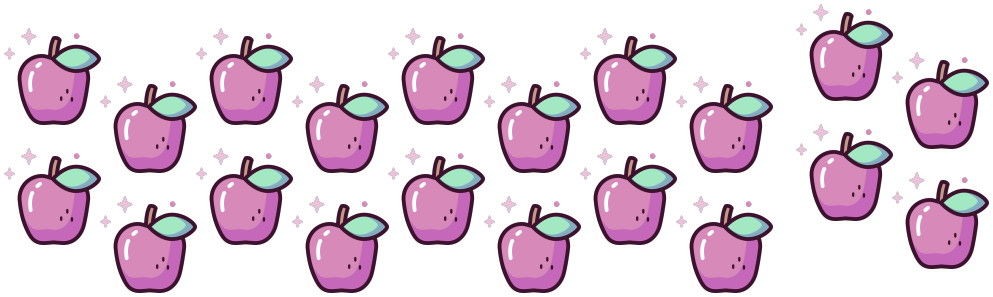

Circle 18:

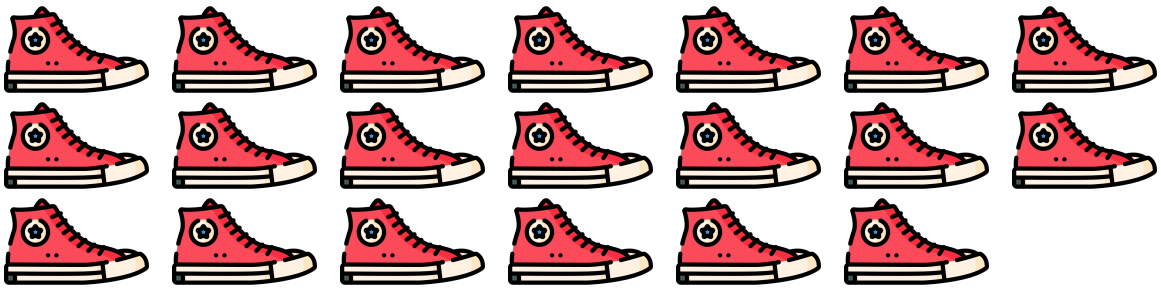

Circle 15:

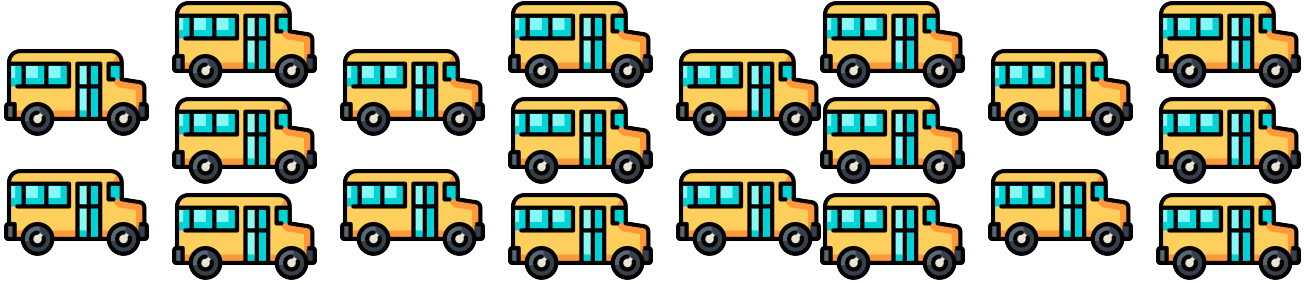

Mashup Math LLC | All Rights Reserved | Get More K-12 Math Worksheets at www.mashupmath.com

ANSWER KEY

Circle 10:

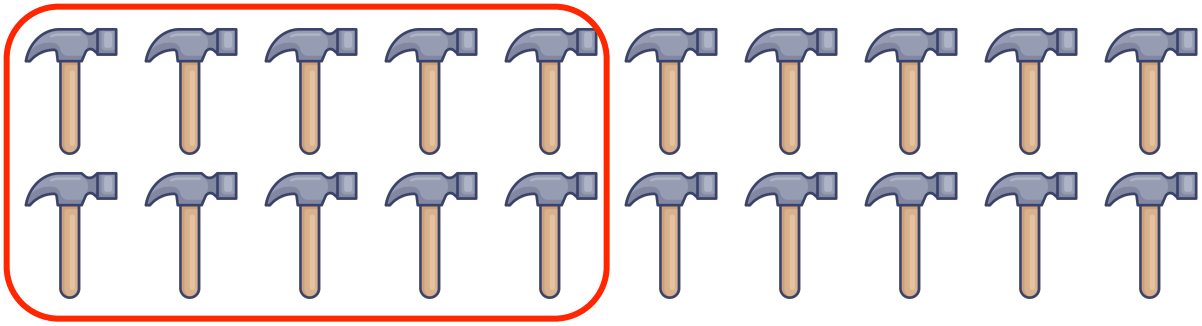

Circle 12:

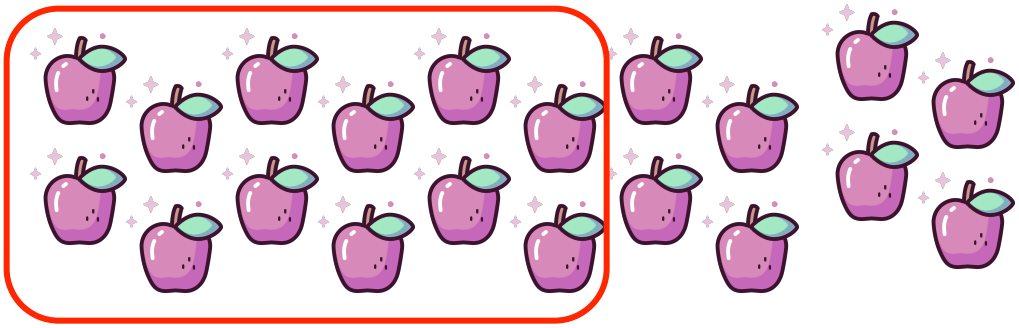

Circle 18:

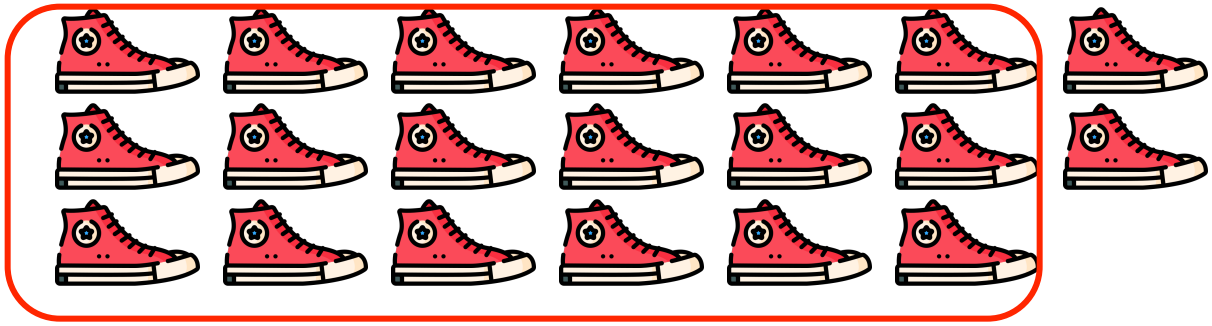

Circle 15:

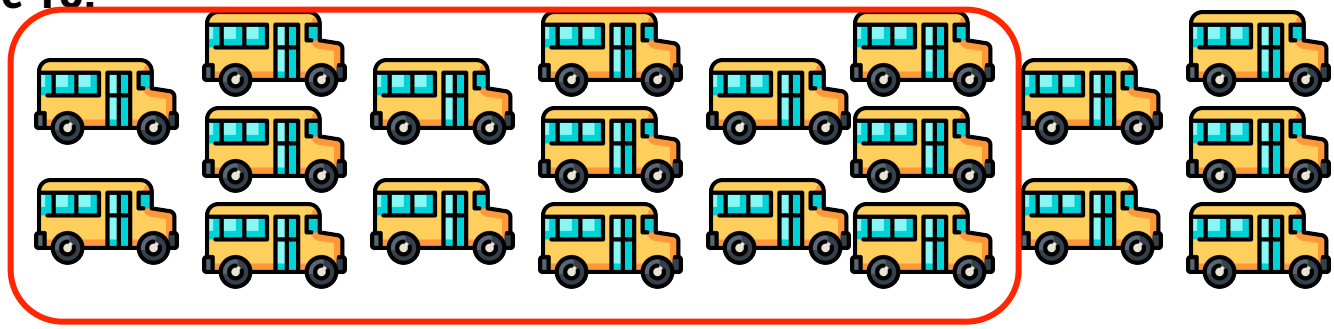

Mashup Math LLC | All Rights Reserved | Get More K-12 Math Worksheets at www.mashupmath.com