Name: _____

Counting Objects (1-10)

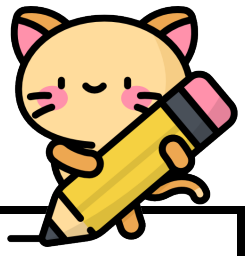

Directions: Circle the number of objects that matches the given number.

Circle 4:

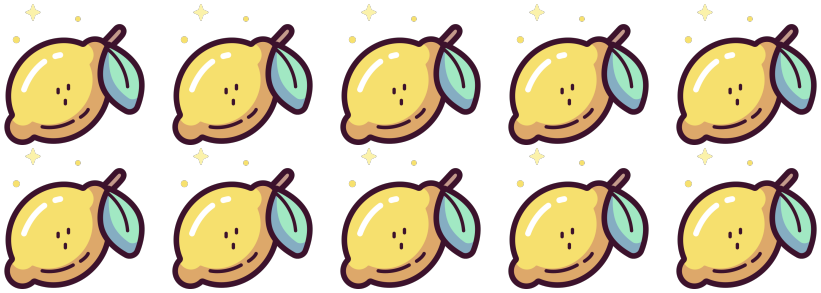

Circle 6:

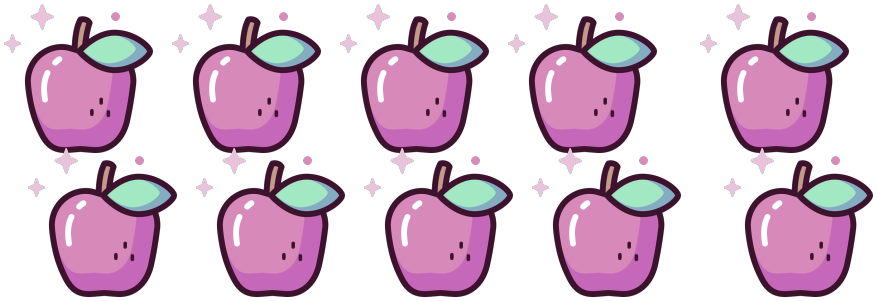

Circle 8:

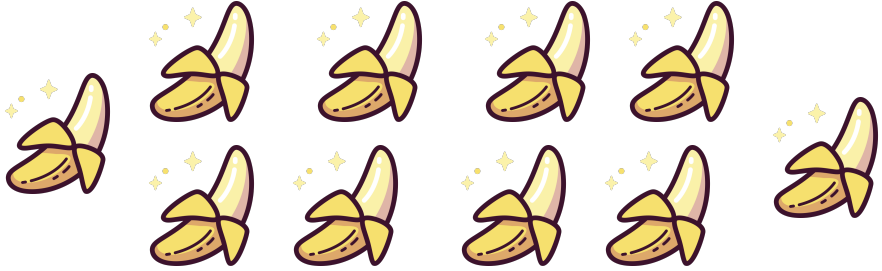

Circle 3:

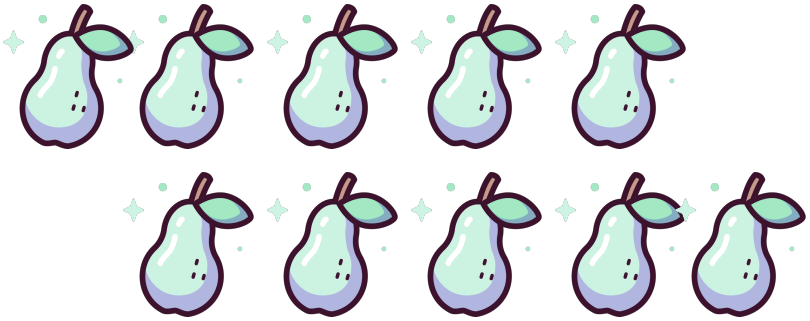

Mashup Math LLC | All Rights Reserved | Get More K-12 Math Worksheets at www.mashupmath.com

ANSWER KEY

Circle 4:

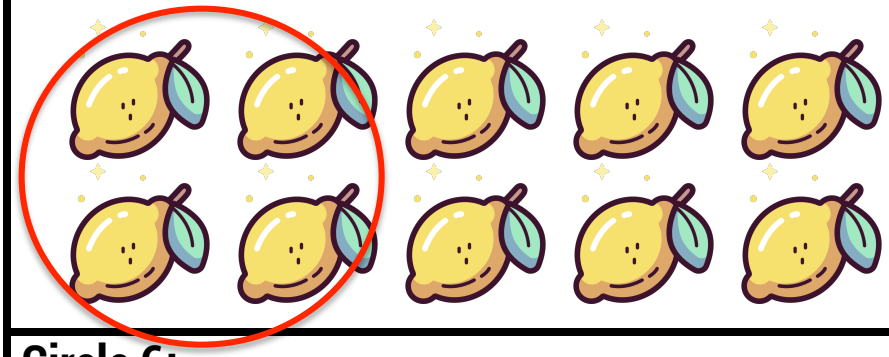

Circle 6:

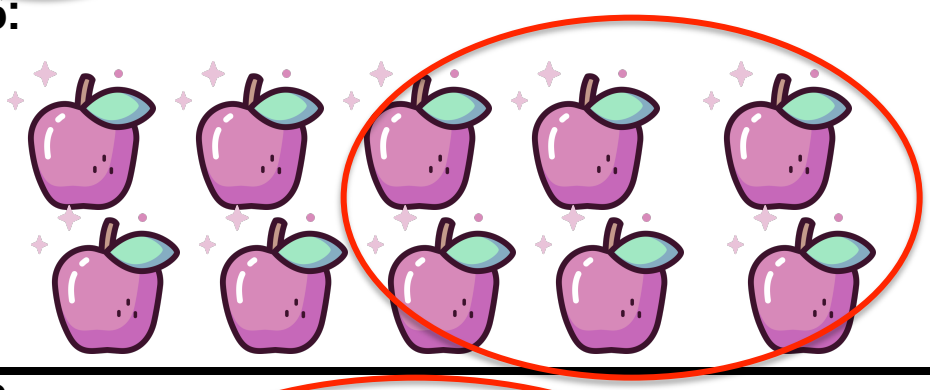

Circle 8:

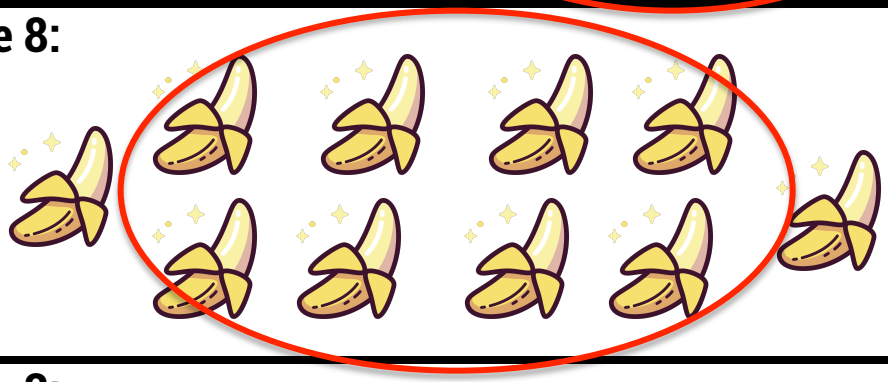

Circle 3:

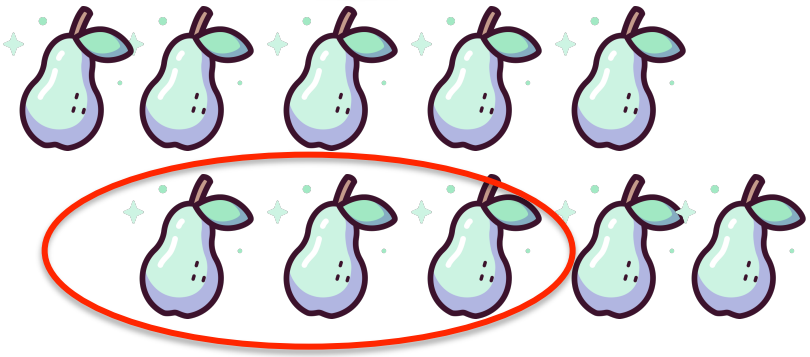

Mashup Math LLC | All Rights Reserved | Get More K-12 Math Worksheets at www.mashupmath.com