Name: _____

Completing Tally Charts-B

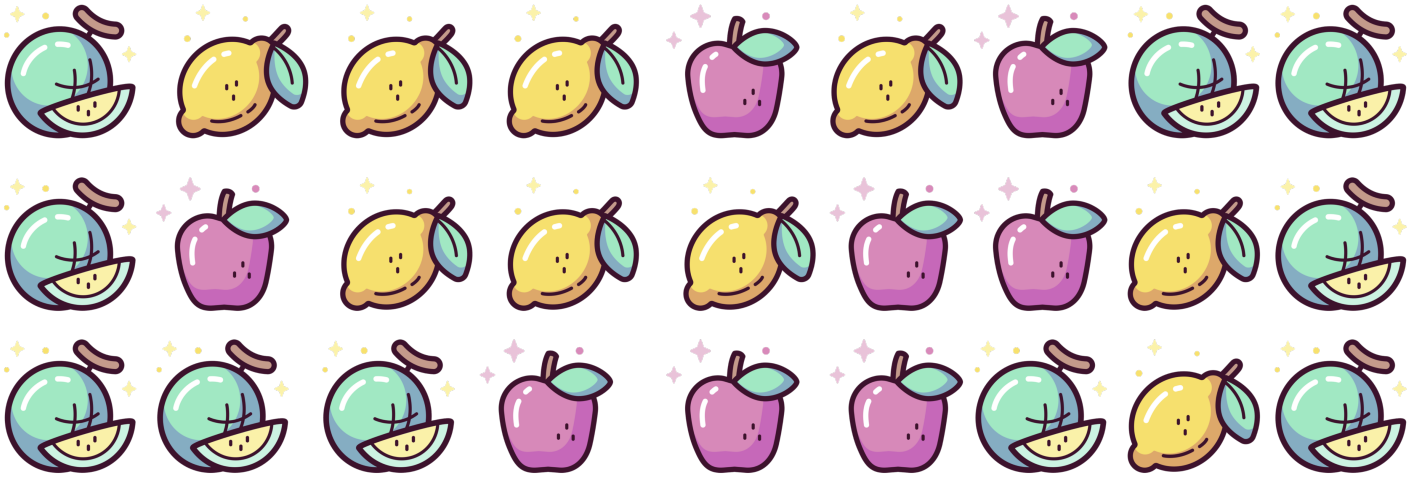

Directions: Use the image below to complete the tally chart.

(**Hint:** Cross out each piece of fruit as you count them.)

Fruit	Tally Marks	Total Amount
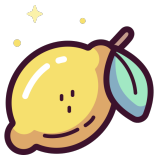		
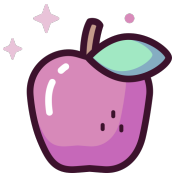		
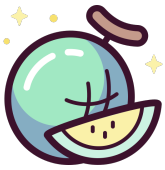		

How many total pieces of fruit are there? _____

Mashup Math LLC | All Rights Reserved | Get More K-12 Math Worksheets at www.mashupmath.com