Name: _____

mashupmath

Ready for a Challenge?

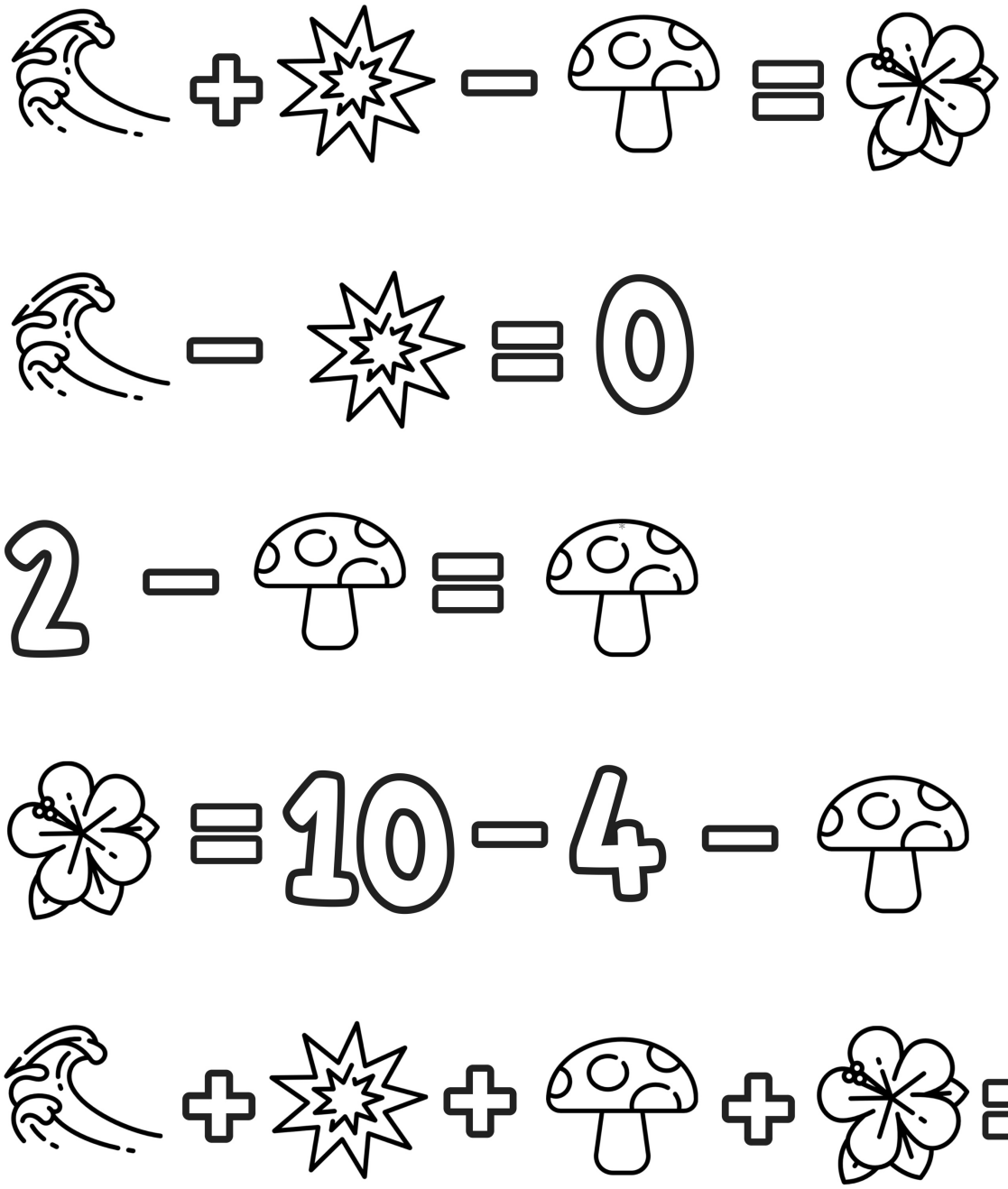

Directions: Use your math skills to find the value of each icon and the '?' in the puzzle below.

My Answer: ? = _____

Mashup Math LLC | All Rights Reserved | Get more fun K-8 holiday-themed math activities at www.mashupmath.com

Answer Key:

Wave=3
Spark=3
Mushroom=1
Flower=5
?=12

Mashup Math LLC | All Rights Reserved | Get more fun K-8 holiday-themed math activities at www.mashupmath.com