Name: _____

Coin Chart (Canada)

Directions: Complete the coin chart below.

COIN	NAME	VALUE
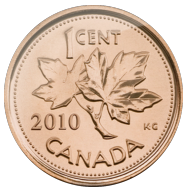		
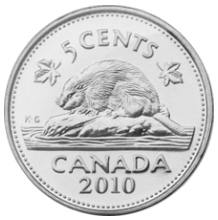		
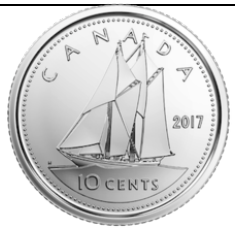		
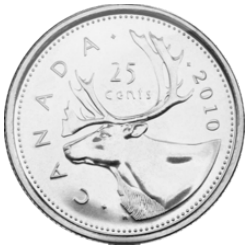		
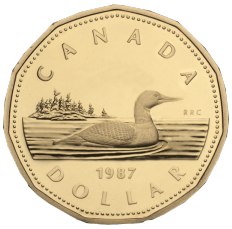		
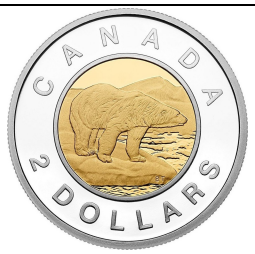		

Mashup Math LLC | All Rights Reserved | Get More K-12 Math Worksheets at www.mashupmath.com

ANSWER KEY

COIN	NAME	VALUE
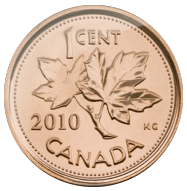	Penny	**1¢**
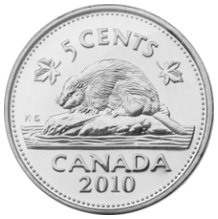	Nickel	**5¢**
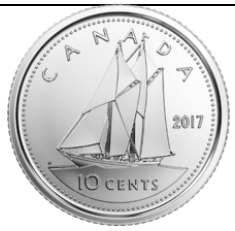	Dime	**10¢**
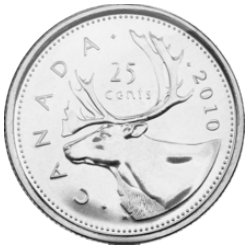	Quarter	**25¢**
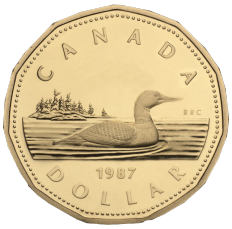	Loonie	**1.00$**
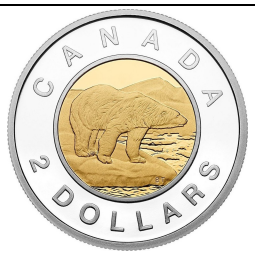	Toonie	**2.00$**

Mashup Math LLC | All Rights Reserved | Get More K-12 Math Worksheets at www.mashupmath.com