Name: _____

Happy Cake Day!

Directions: Use your math skills to find the value of each symbol in the multiplication table below:

×	1	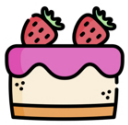	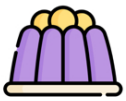
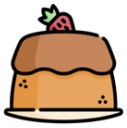	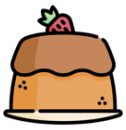	40	400
7	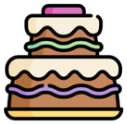	70	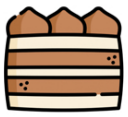
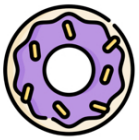	13	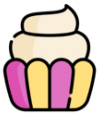	1,300

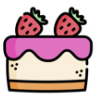 _____

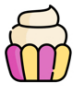 _____

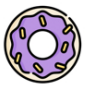 _____

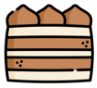 _____

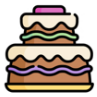 _____

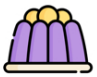 _____

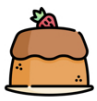 _____

Mashup Math LLC | All Rights Reserved | Get more fun K-8 holiday-themed math activities at www.mashupmath.com

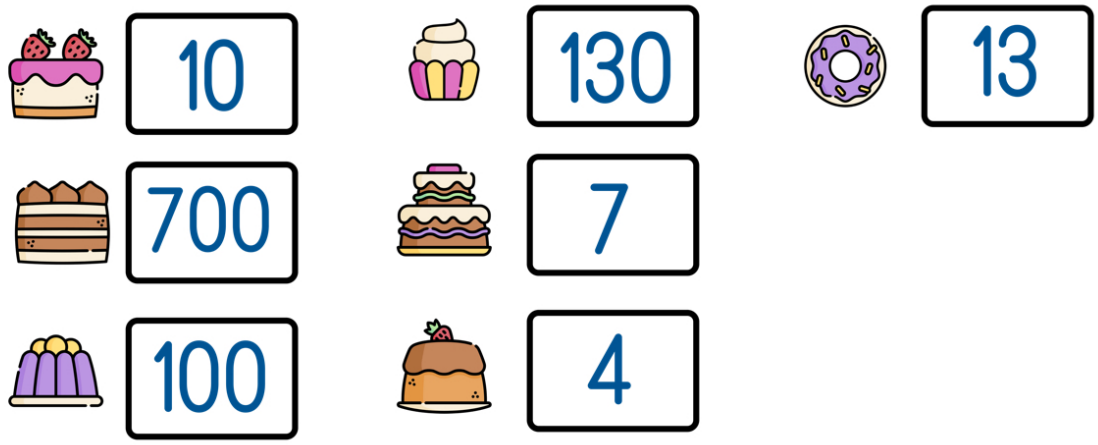

Key:

Multiplication tables work like a Bingo Board where each box represents the product of its corresponding column and row.

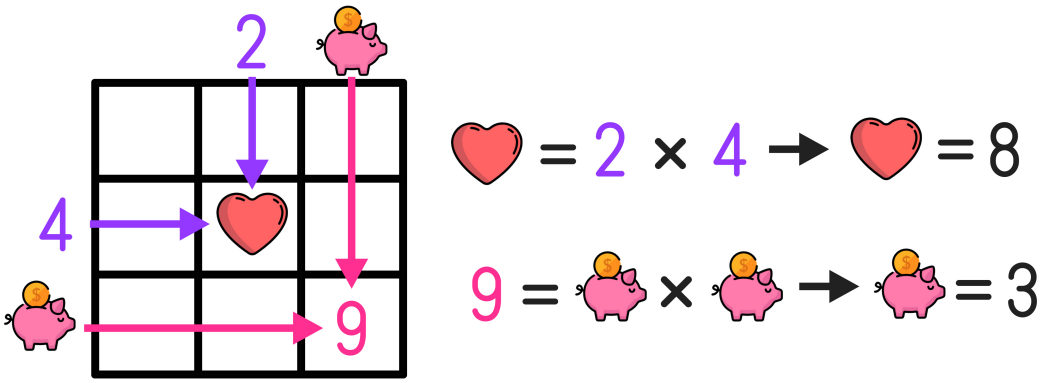

Mashup Math LLC | All Rights Reserved | Get more fun K-8 holiday-themed math activities at www.mashupmath.com