Name: _____

PUZZLE TIME!

Directions: Find the value of each symbol in the multiplication table.

	4		
			128
10	40	80	

Mashup Math LLC | All Rights Reserved | Get more fun K-8 holiday-themed math activities at www.mashupmath.com

Key:

Coconut=8, Star=2, Bucket=16, Boat=64, Palm Tree=32, Swim Suit=160

Mashup Math LLC | All Rights Reserved | Get more fun K-8 holiday-themed math activities at www.mashupmath.com