Name: _____

Find the Area of Each Rectangle (B)

Directions: Find the area of each of the following rectangles.

Each 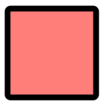 equals 1 square unit.

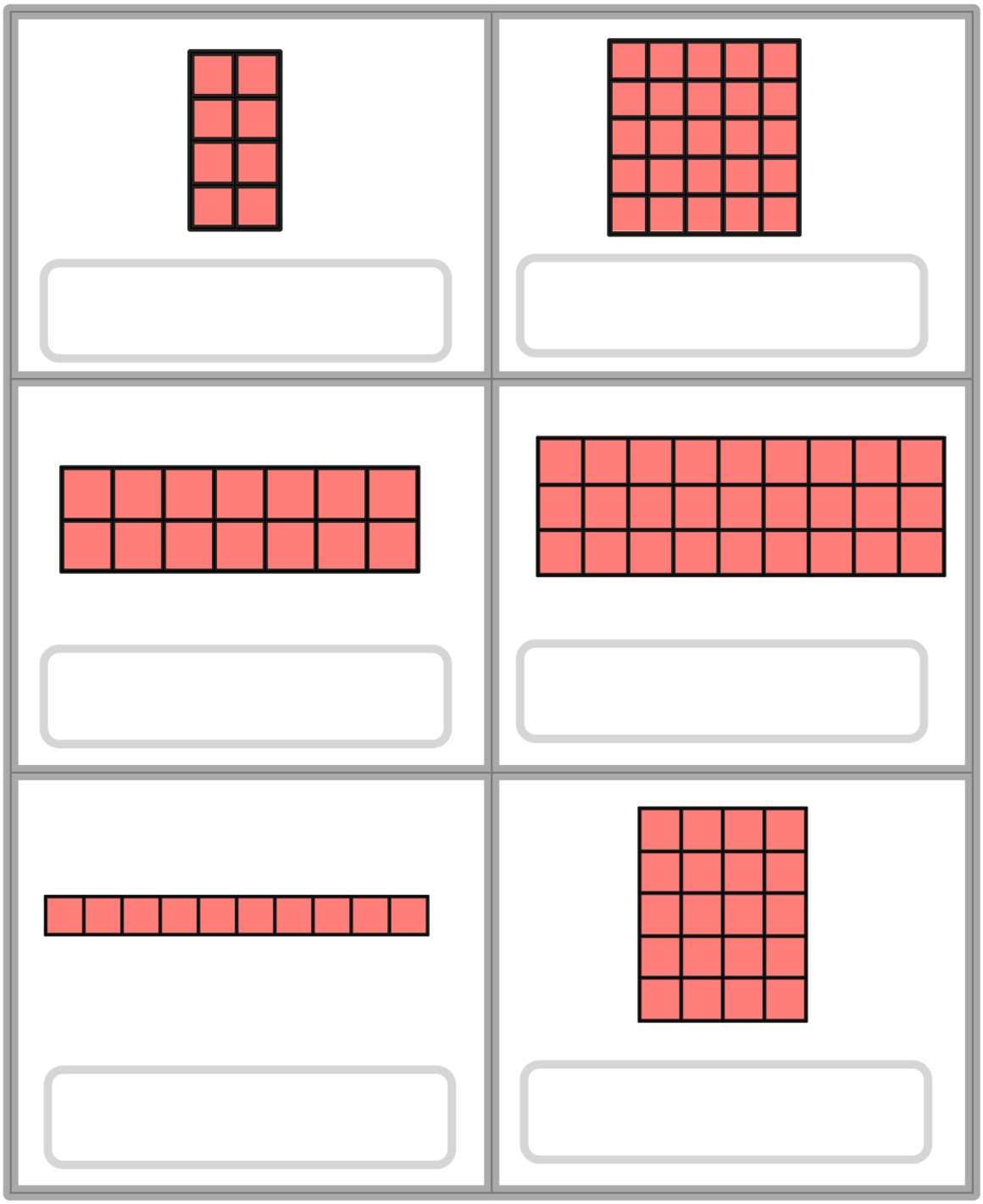

Mashup Math LLC | All Rights Reserved | Get More K-12 Math Worksheets at www.mashupmath.com

ANSWER KEY

Each 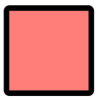 equals 1 square unit.

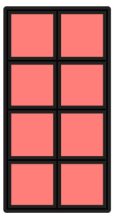

8 square units

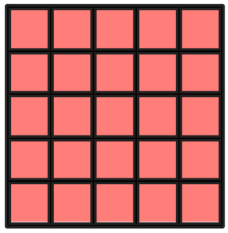

25 square units

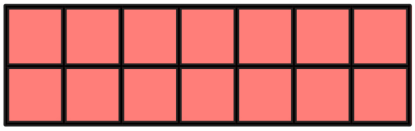

14 square units

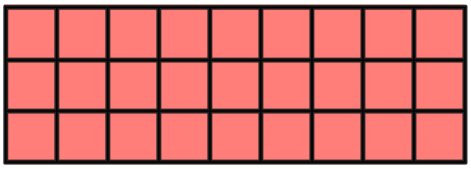

27 square units

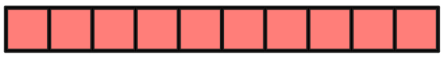

10 square units

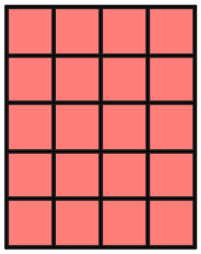

20 square units

Mashup Math LLC | All Rights Reserved | Get More K-12 Math Worksheets at www.mashupmath.com