Name: _____

Adding Using Your Fingers

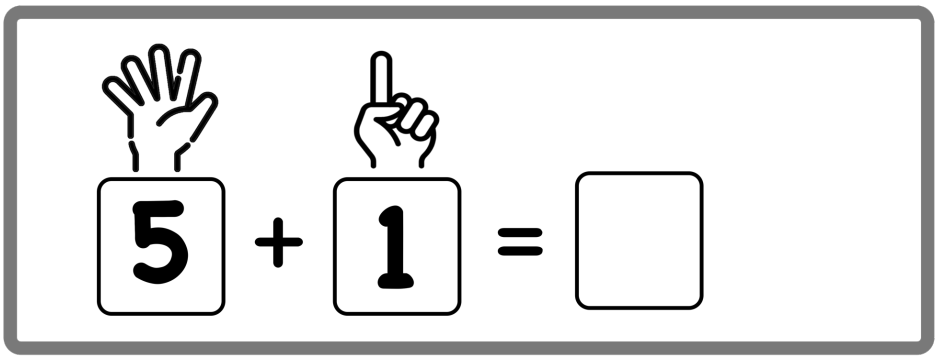

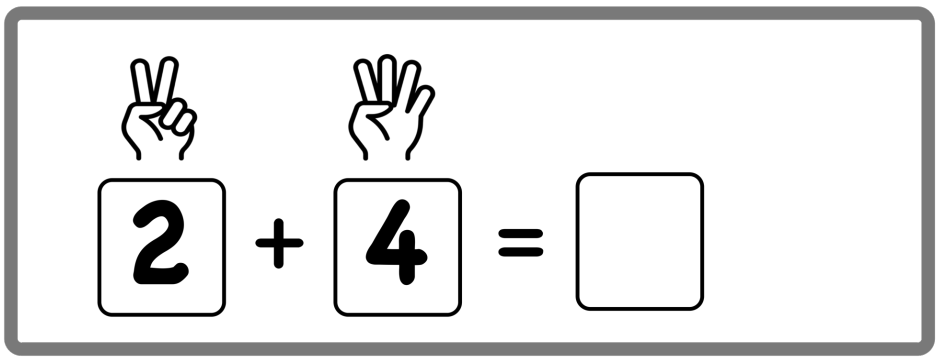

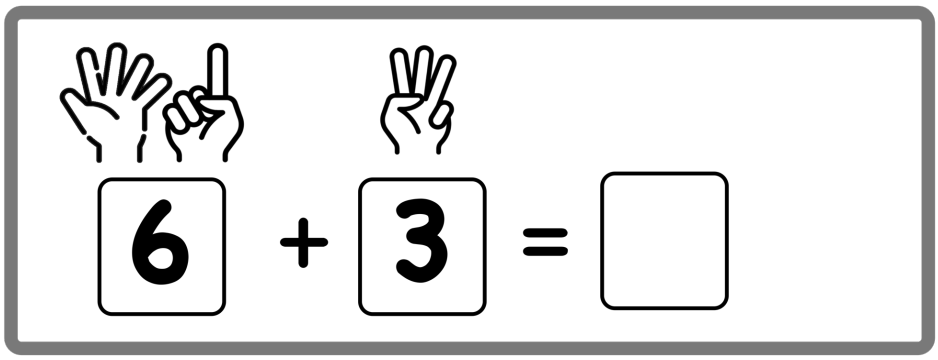

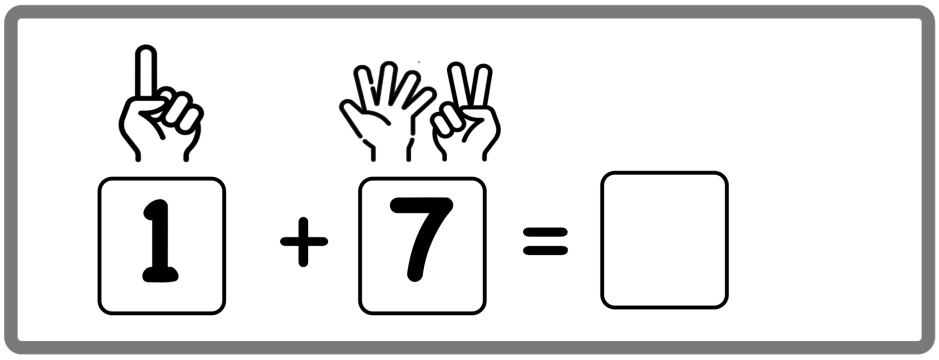

Directions: Find each sum.

Mashup Math LLC | All Rights Reserved | Visit www.mashupmath.com for more fun math resources.