Name: _____

Add One

Directions: Find each sum.

3 + 1 = ☐

5 + 1 = ☐

2 + 1 = ☐

7 + 1 = ☐

4 + 1 = ☐

8 + 1 = ☐

Mashup Math LLC | All Rights Reserved | Visit www.mashupmath.com for more fun math resources.