Name: _____

Ready for a Challenge?

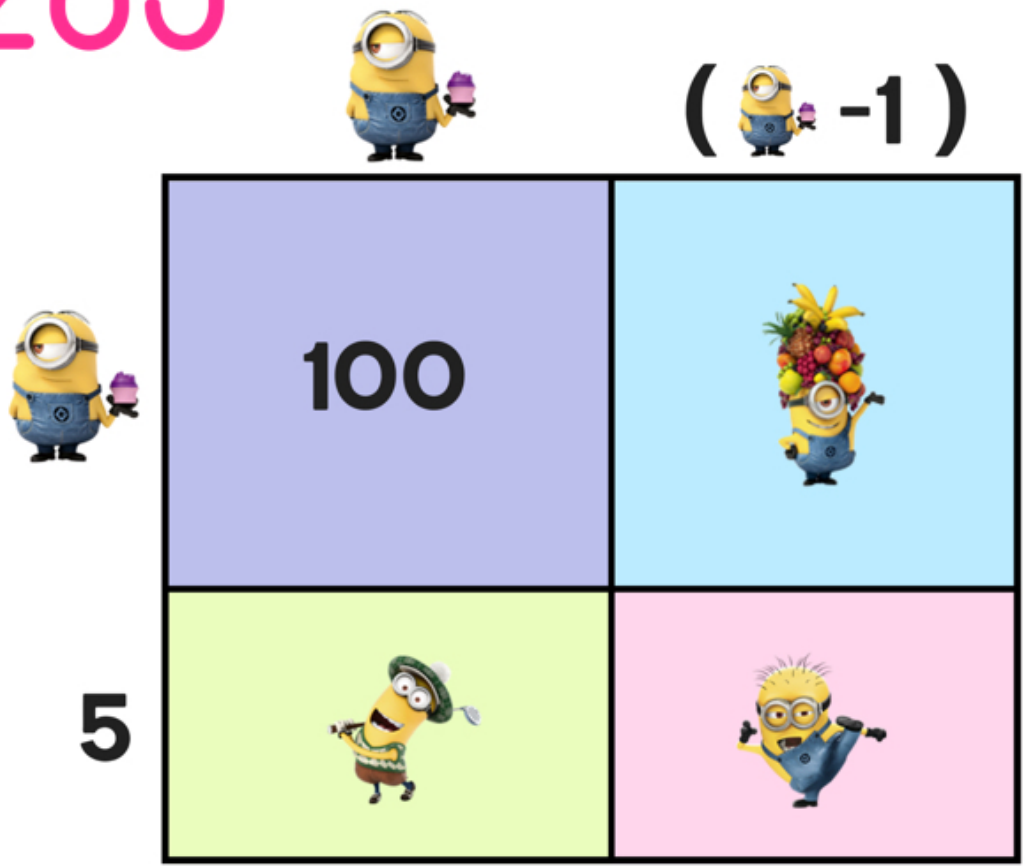

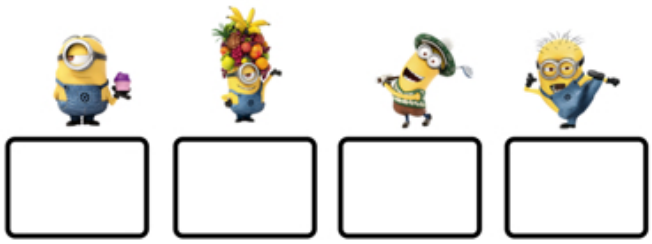

Directions: Find the value of each symbol in the area model below so that the entire box represents the value:

285

Mashup Math LLC | All Rights Reserved | Get more fun K-8 holiday-themed math activities at www.mashupmath.com

Key:

19x15
Minion w/ Cupcake=10
Minion w/ Fruit=90
Minion Golfing=50
Kicking Minion=45

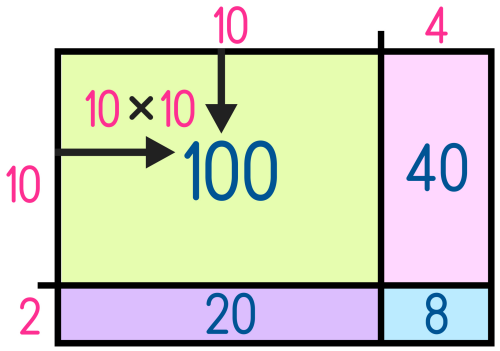

Area Models work like a Bingo Board where each box represents the product of its corresponding column and row and the sum of all four inner boxes represents the total.

$14 \times 12 = 168$

$$\begin{array}{r} 100 \\ 40 \\ 20 \\ +\ \ 8 \\ \hline 168 \end{array}$$

Mashup Math LLC | All Rights Reserved | Get more fun K-8 holiday-themed math activities at www.mashupmath.com