Name: _____ Date: _____

mashupmath

TWO TRUTHS & ONE LIE!

Use your math skills to determine which of the three statements below is a fib! Explain how you made your decision.

1) 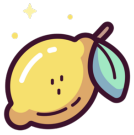 < 2

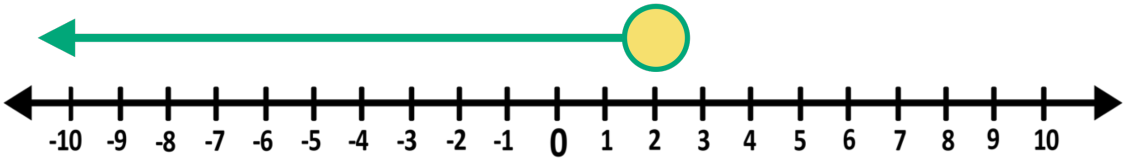

2) 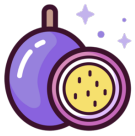 ≥ 7

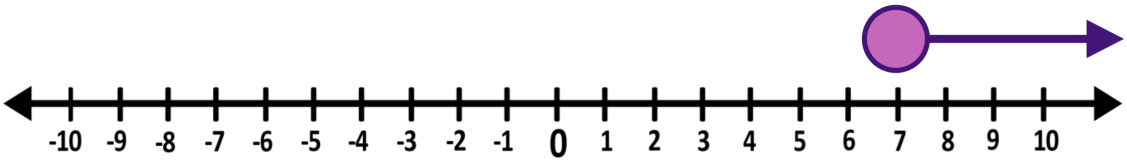

3) $7 >$ 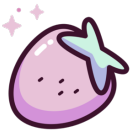

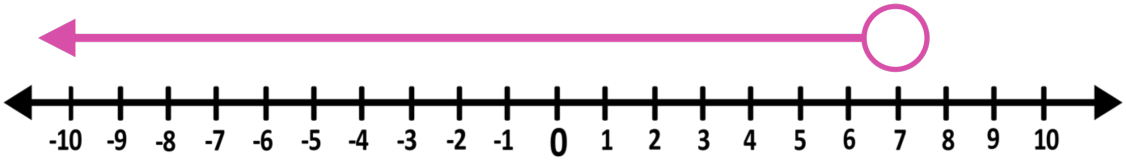

My Answer: _____

Mashup Math LLC | All Rights Reserved | Get more fun K-8 holiday-themed math activities at www.mashupmath.com

Key: 1

Mashup Math LLC | All Rights Reserved | Get more fun K-8 holiday-themed math activities at www.mashupmath.com